Kids Creative

Kids Creative **創る化プロジェクト**

はじめてのたしざん基礎セット1

なまえ：

ひにち：

http://www.kidsc.jp/tsukuruka/
http://www.kidscreative.jp/

[セット集の楽しみ方]

セット集は、個別のコンテンツをあるテーマや年齢ごとに、ひとまとめにしたコンテンツ集です。
セット集には、年齢ごとに対象となるコンテンツをひとまとめにしたコンテンツ集「年齢別セット集」と、テーマごとに対象となるコンテンツをひとまとめにしたコンテンツ集「テーマ別セット集」の2つの種類があります。

年齢別セット集は、対象のお子様とご一緒に、毎日少しずつ、あるいは一週間に数日というように、少しずつの量を継続して進められるコンテンツ集です。
テーマ別セット集は、お子様の、強くしたいあるいは更に伸ばしたいテーマ領域を選択頂き、より集中的に取り組むことができるコンテンツ集です。

セット集は、分量が多いですので、“少しずつ継続的に”を心がけてください。
親子で一緒に楽しむために、正解を意識しすぎることなく、子供の考えに耳を傾けることを大切にしてください。

キッズクリエイティブ　創る化プロジェクト　HPはこちら　➔　http://www.kidsc.jp/tsukuruka/

[Memo - 1]

日付	時間	ページ	Memo
年　月　日	時　分 ～　時　分	P　～ P	
年　月　日	時　分 ～　時　分	P　～ P	
年　月　日	時　分 ～　時　分	P　～ P	
年　月　日	時　分 ～　時　分	P　～ P	
年　月　日	時　分 ～　時　分	P　～ P	
年　月　日	時　分 ～　時　分	P　～ P	
年　月　日	時　分 ～　時　分	P　～ P	
年　月　日	時　分 ～　時　分	P　～ P	
年　月　日	時　分 ～　時　分	P　～ P	
年　月　日	時　分 ～　時　分	P　～ P	

[Memo - 2]

日付	時間	ページ	Memo
年　月　日	時　分 ～　時　分	P　～ P	
年　月　日	時　分 ～　時　分	P　～ P	
年　月　日	時　分 ～　時　分	P　～ P	
年　月　日	時　分 ～　時　分	P　～ P	
年　月　日	時　分 ～　時　分	P　～ P	
年　月　日	時　分 ～　時　分	P　～ P	
年　月　日	時　分 ～　時　分	P　～ P	
年　月　日	時　分 ～　時　分	P　～ P	
年　月　日	時　分 ～　時　分	P　～ P	
年　月　日	時　分 ～　時　分	P　～ P	

［ 目次 ］

おなじかずはどれ1 ・・・・・ 5
おおいのどっち ・・・・・ 12
あといくつ1 ・・・・・ 18
あわせていくつ1 ・・・・・ 25
たしたらいくつ1 ・・・・・ 32
あといくつ2 ・・・・・ 38
たしたらいくつ2 ・・・・・ 47
はこのなかみはいくつ1 ・・・・・ 53
ふえたりへったり1 ・・・・・ 59

[おなじかずはどれ１]

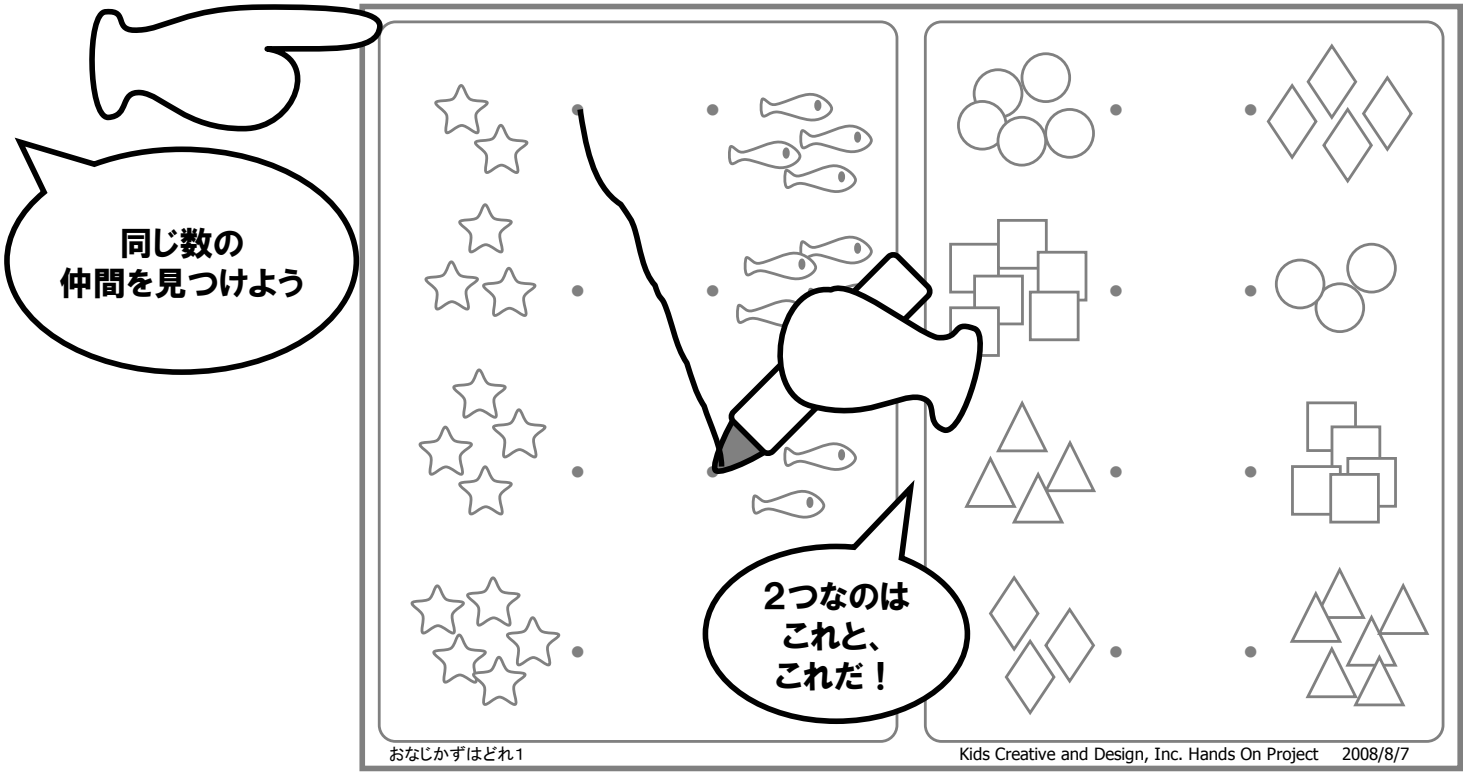

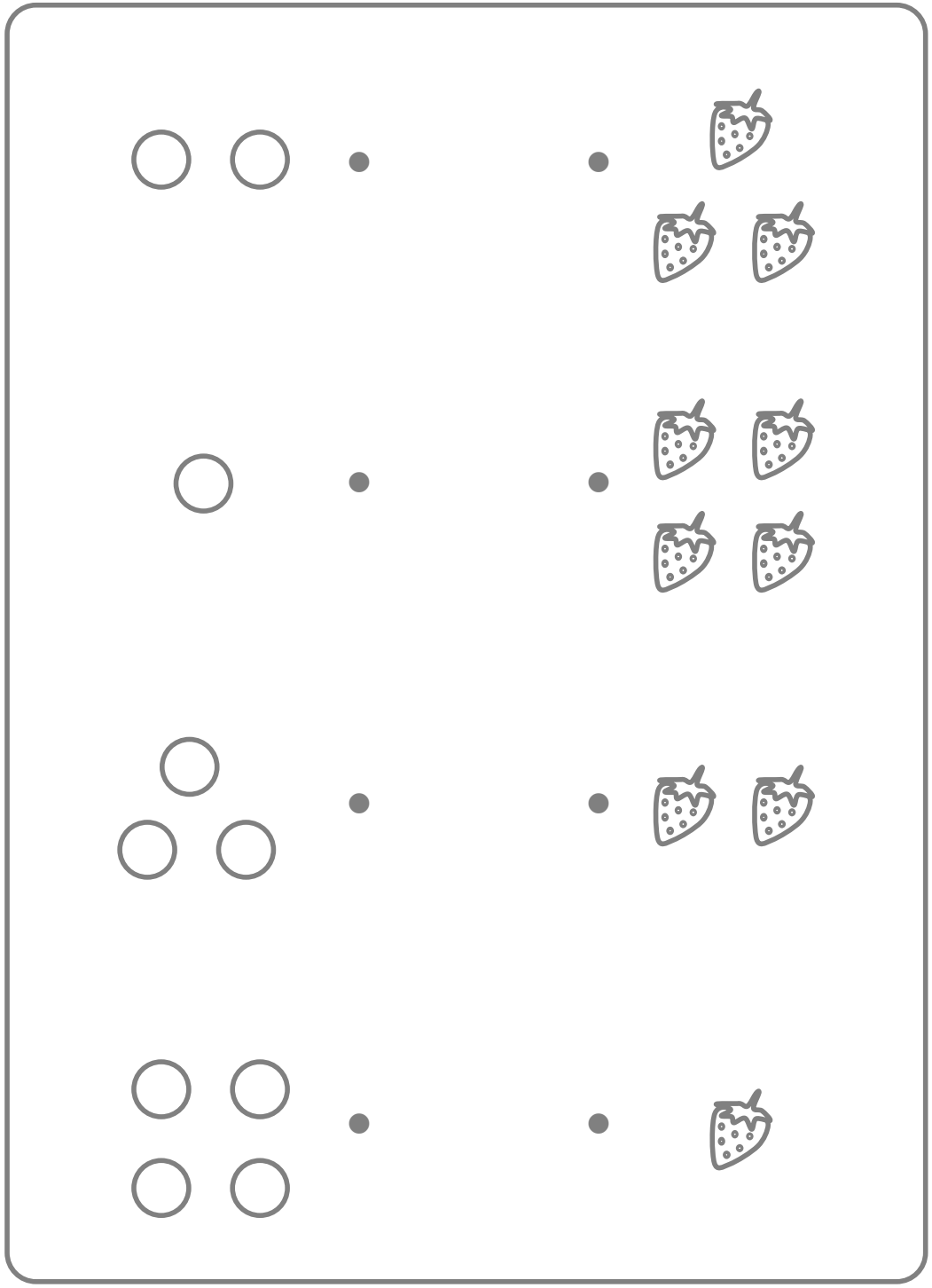

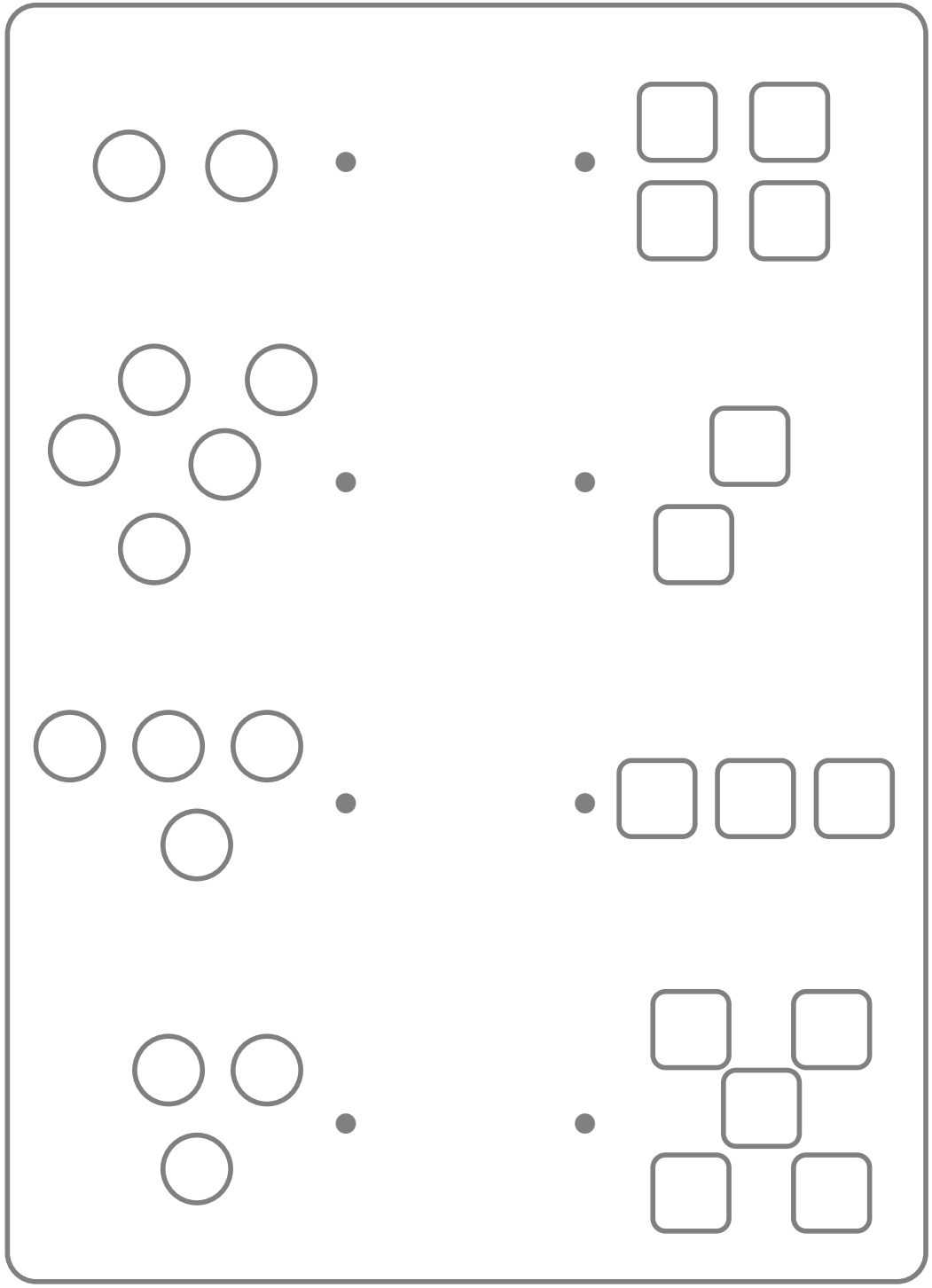

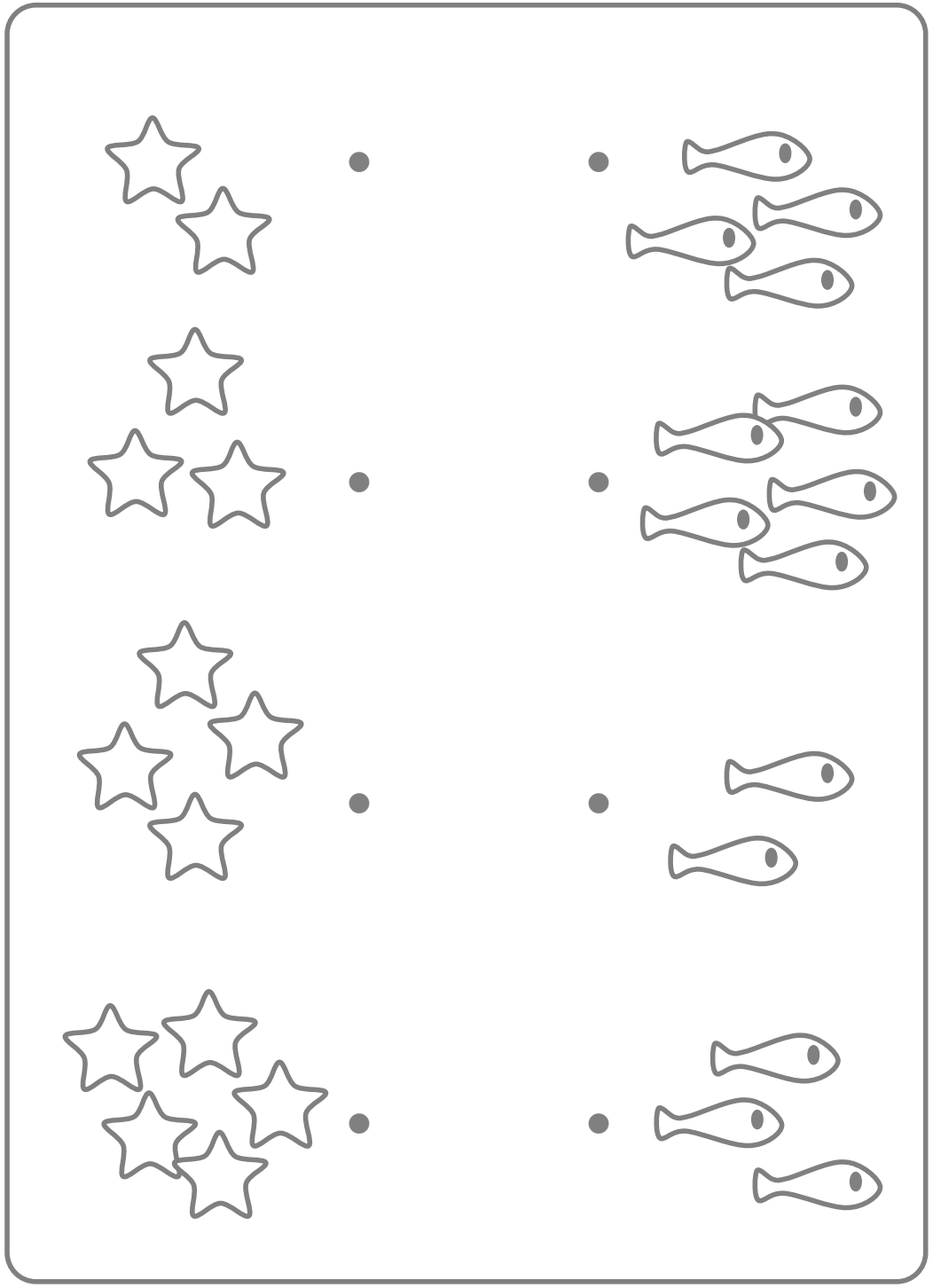

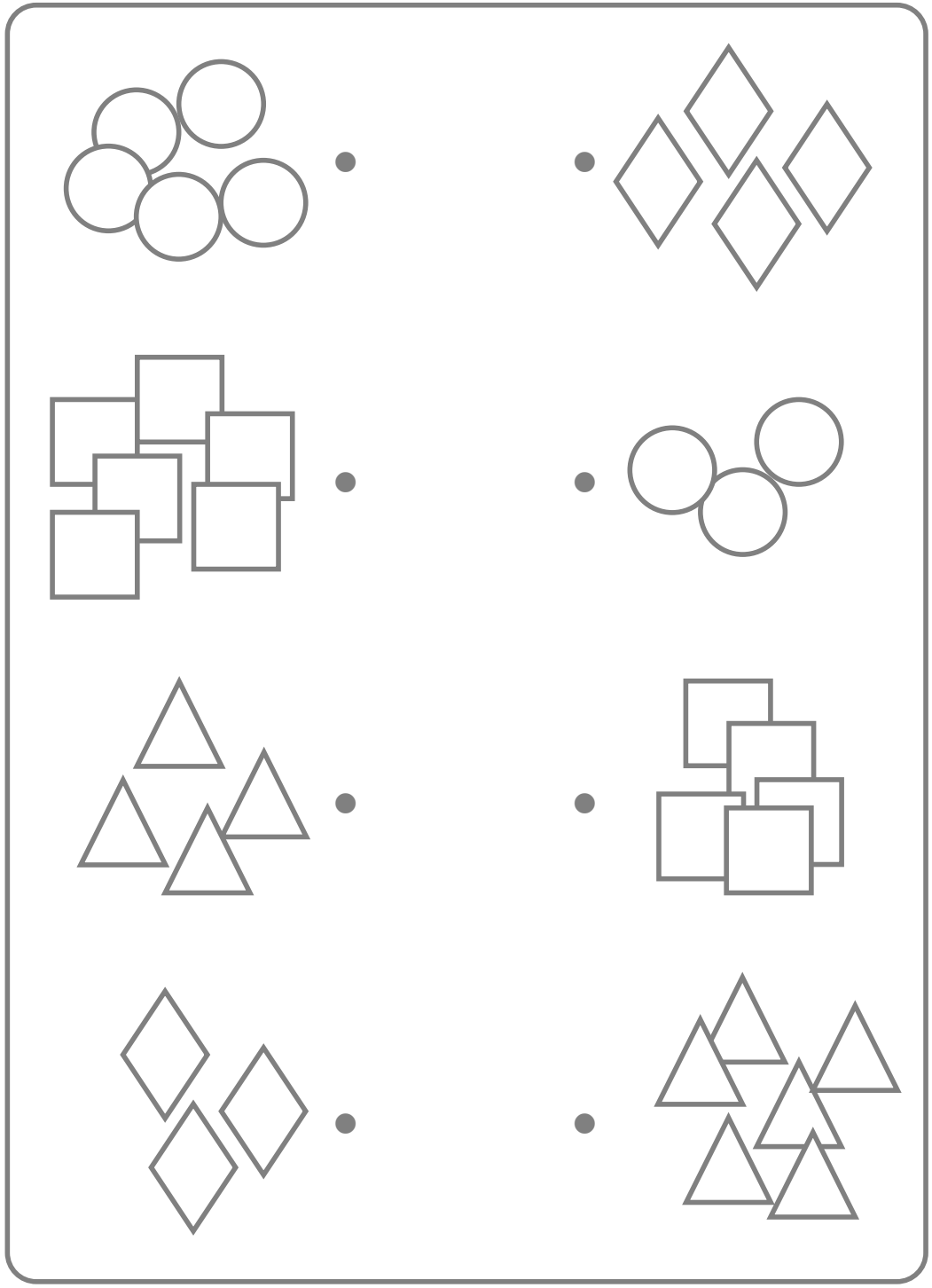

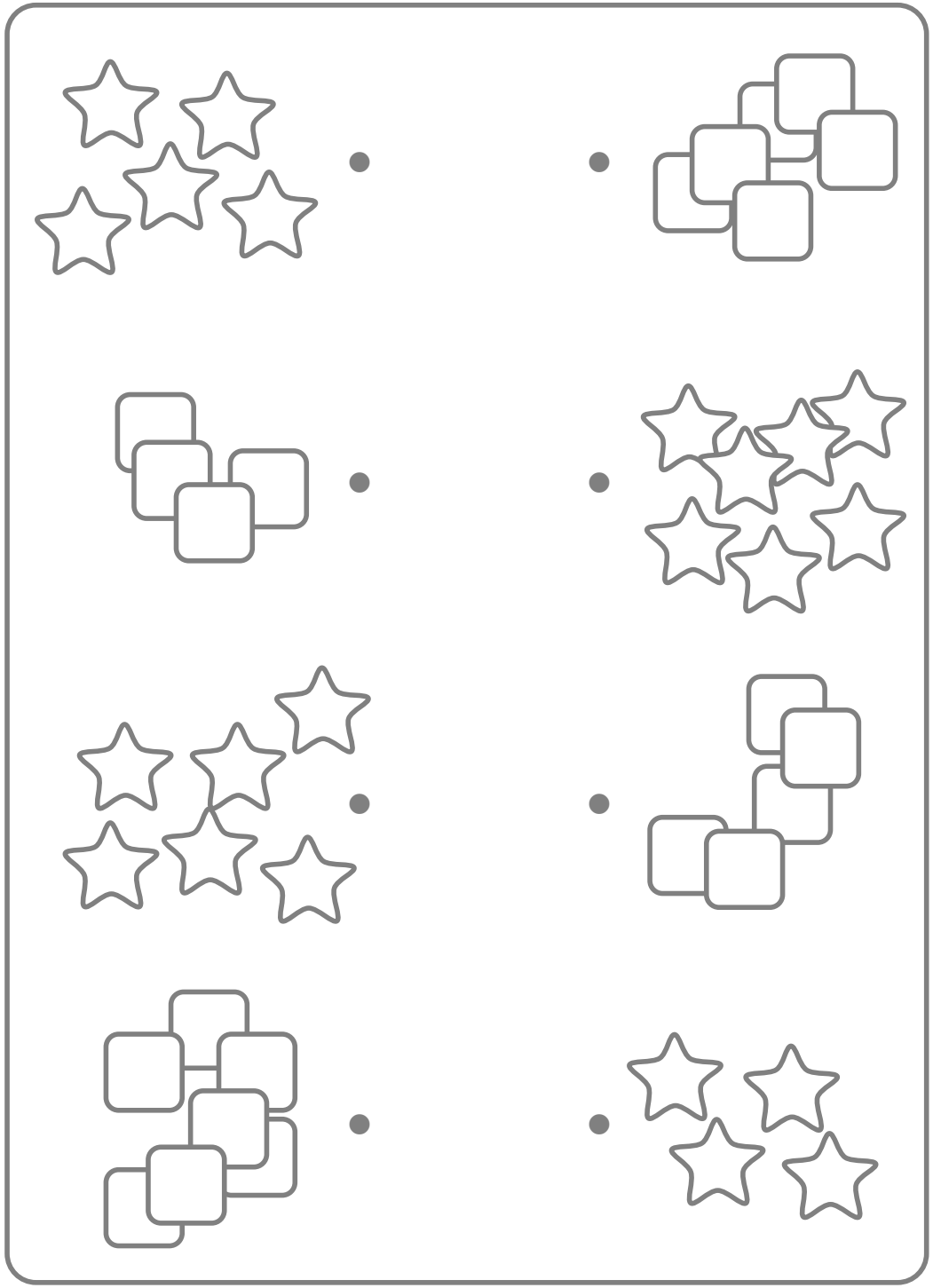

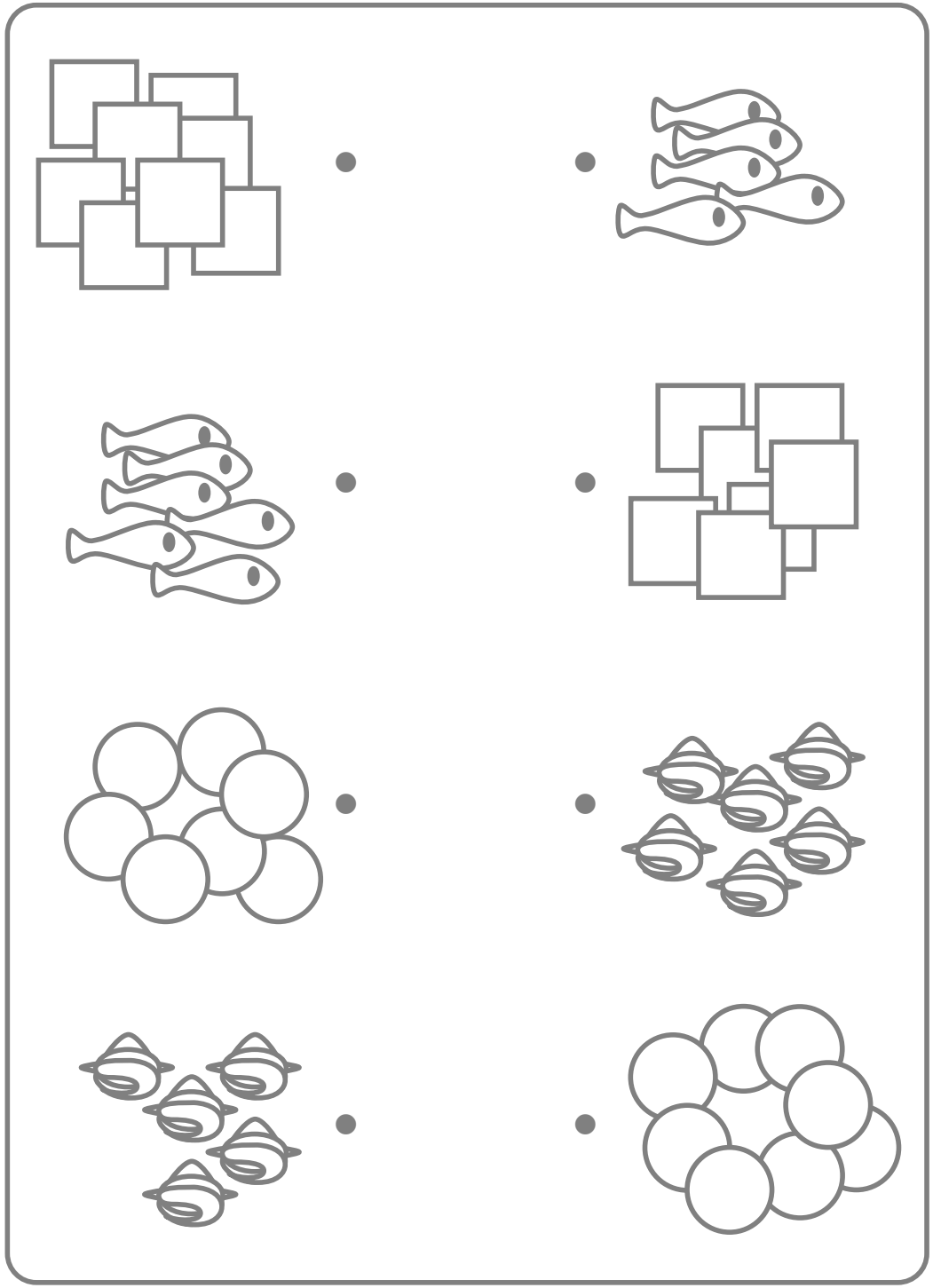

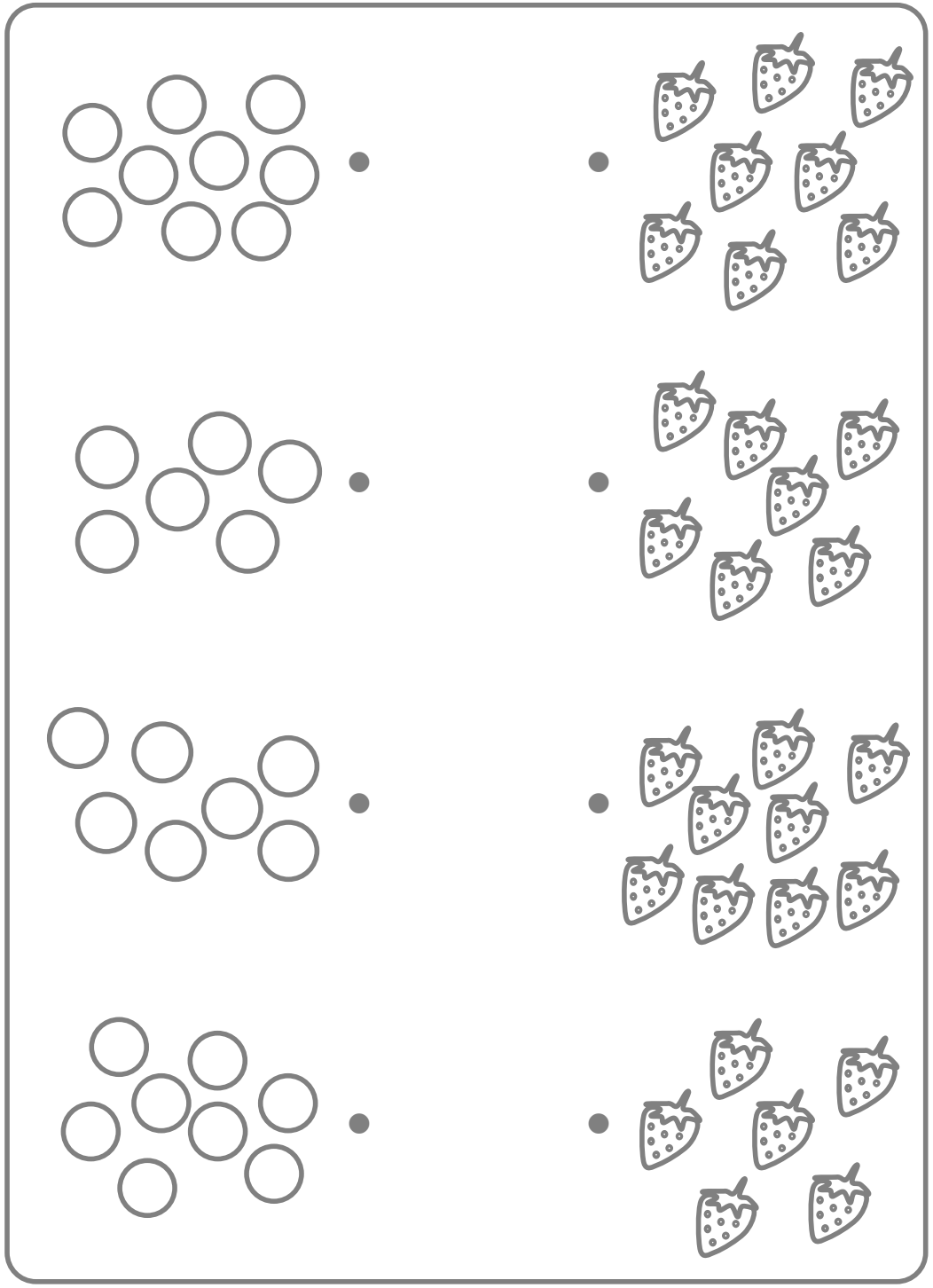

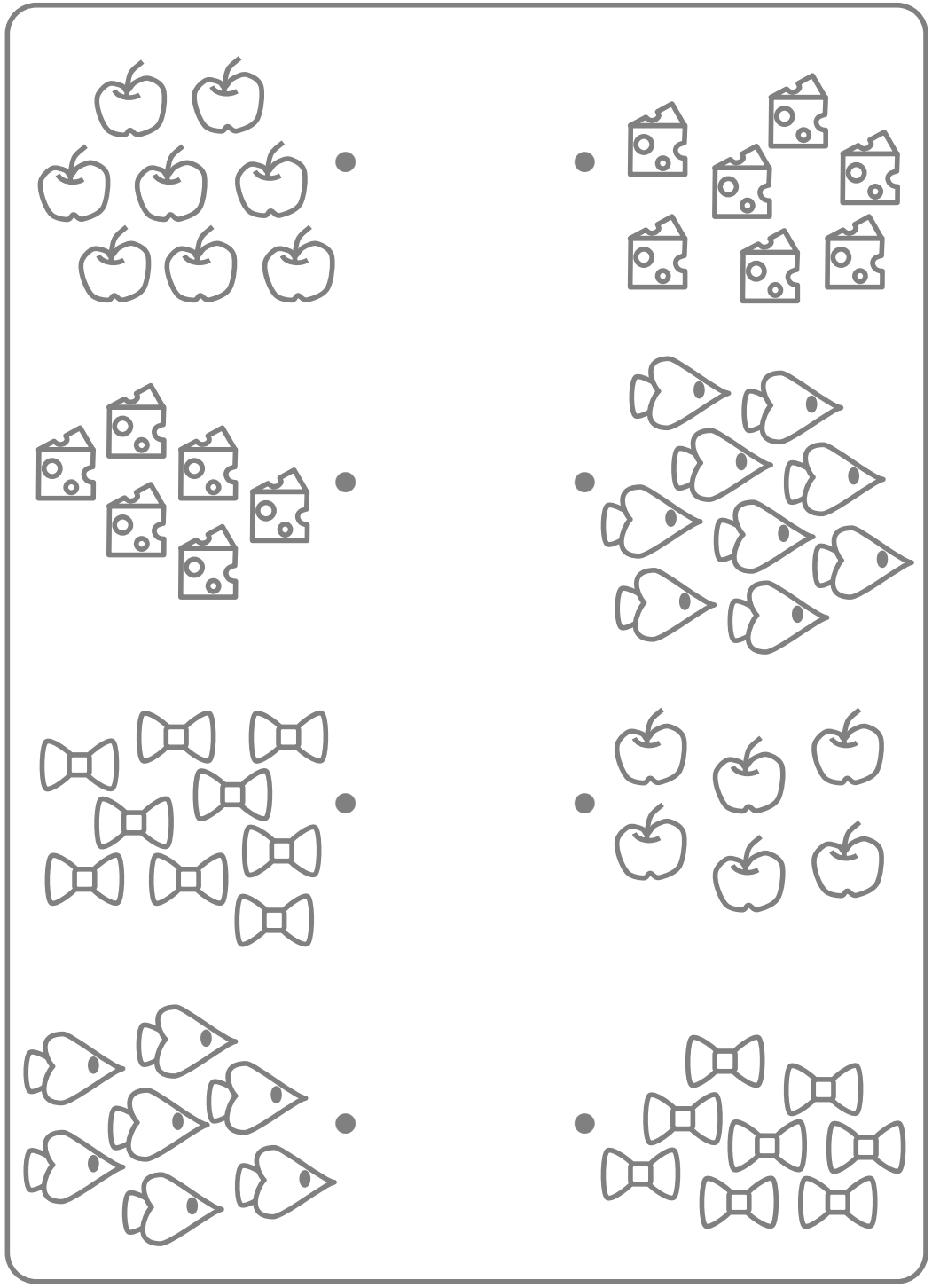

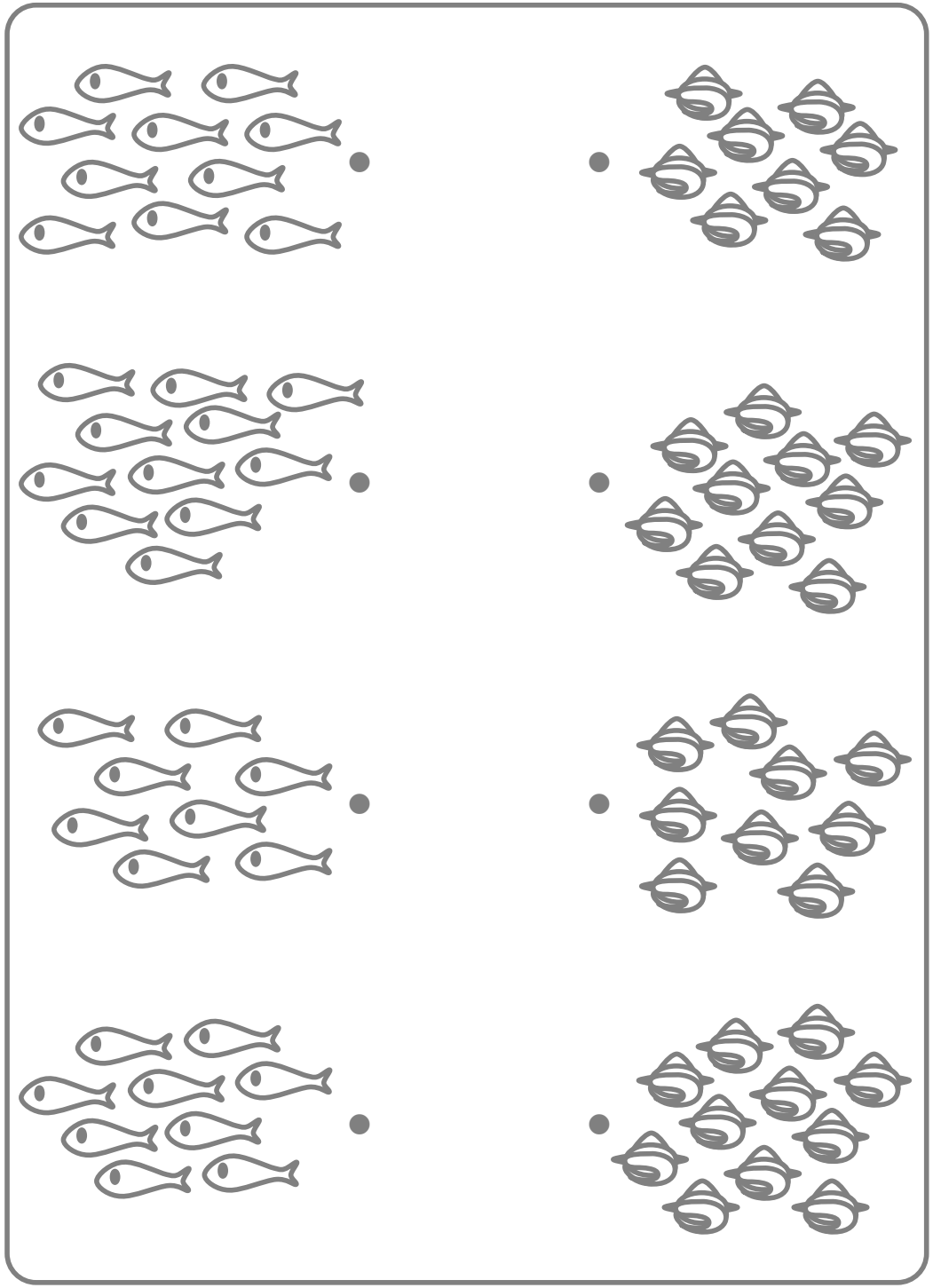

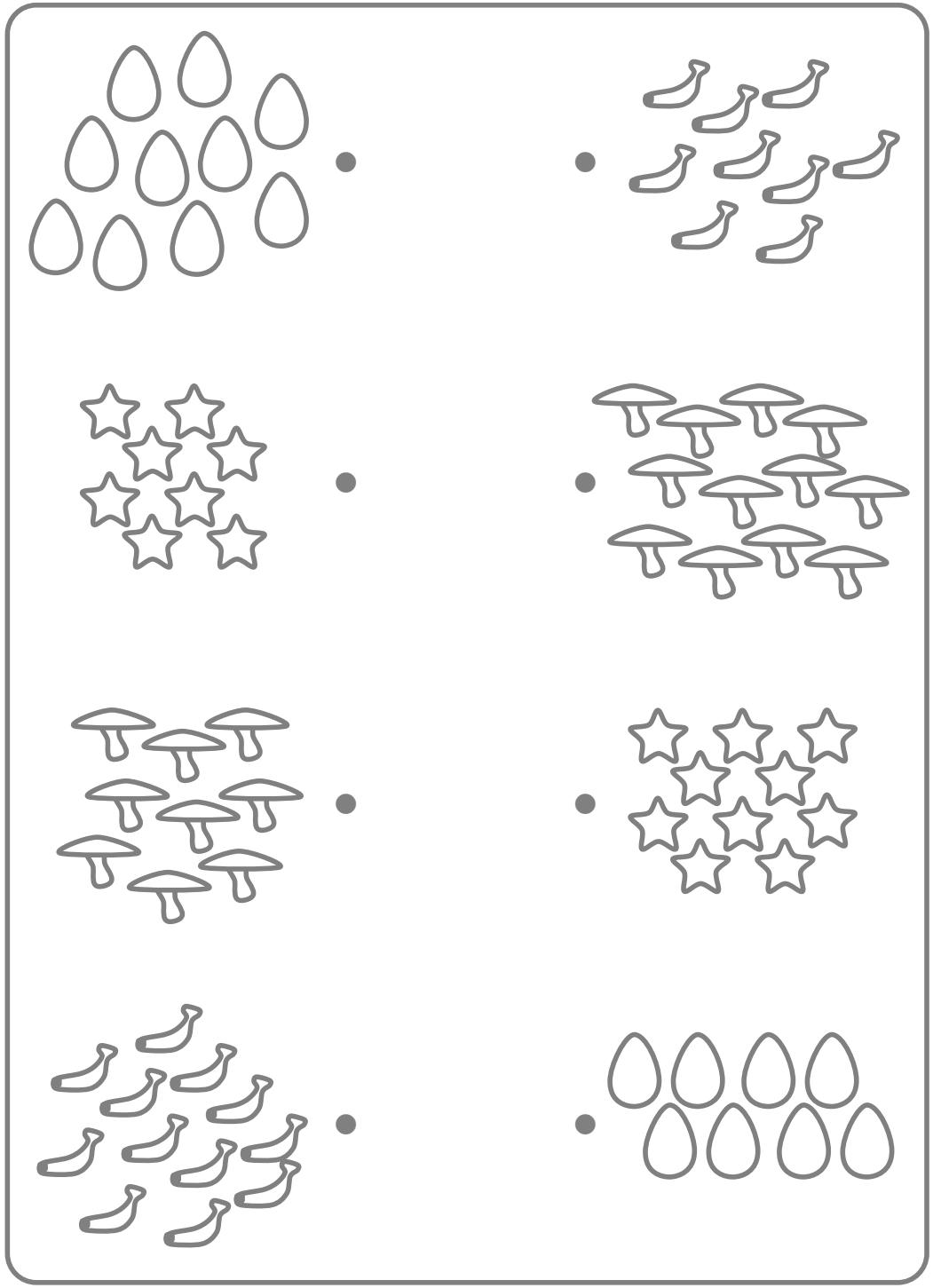

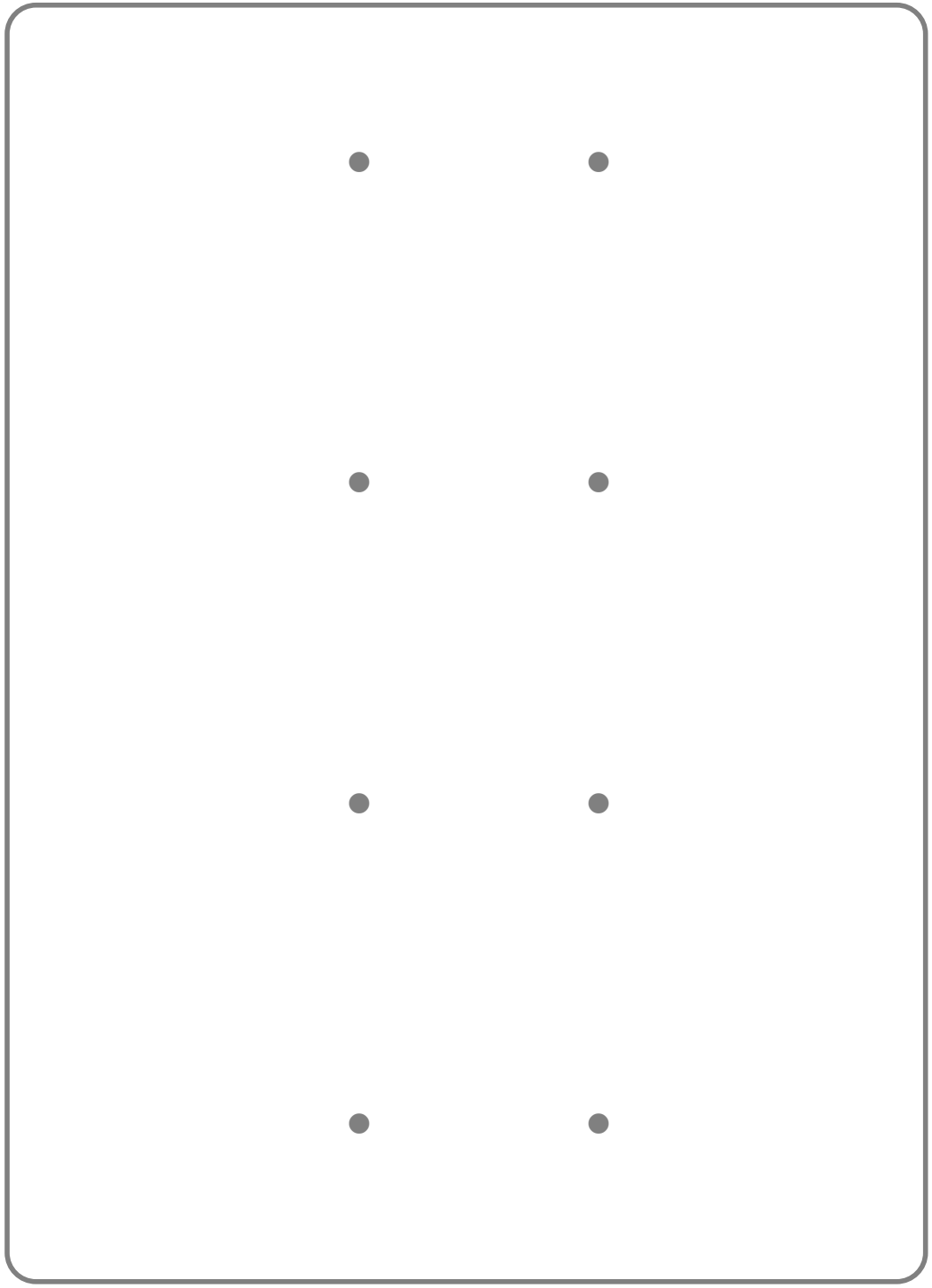

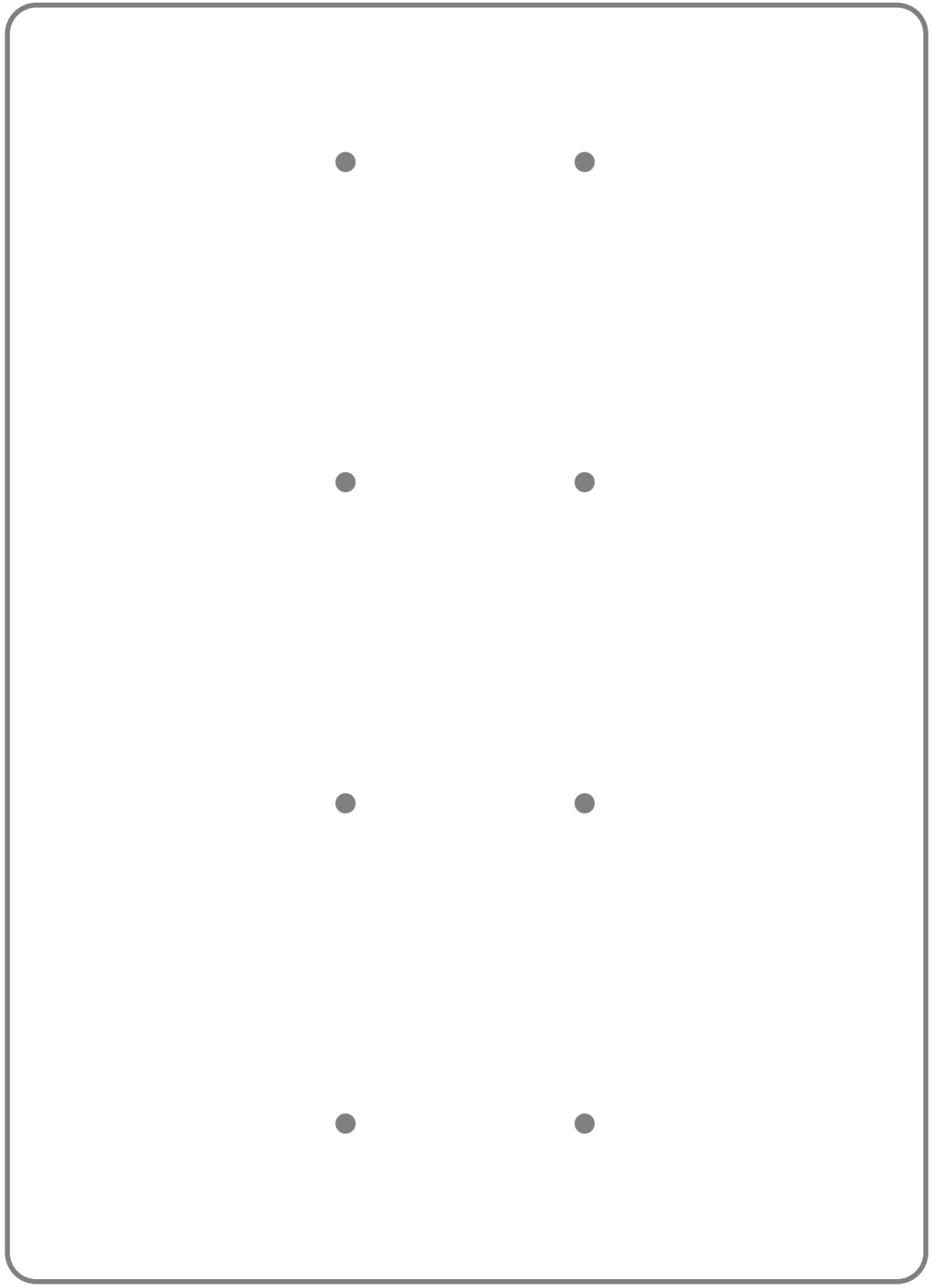

使い方イメージ

[おおいのどっち]

使い方イメージ

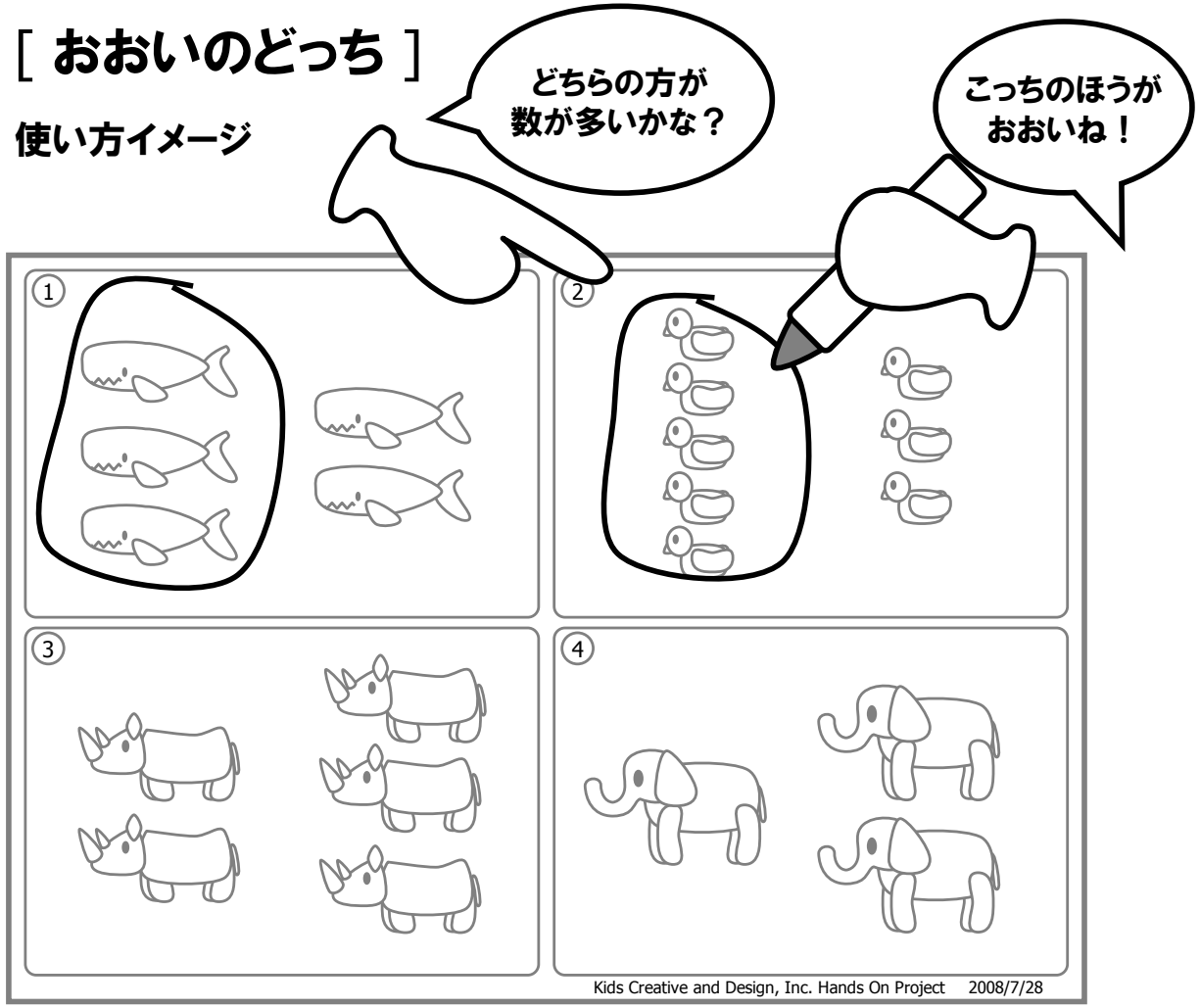

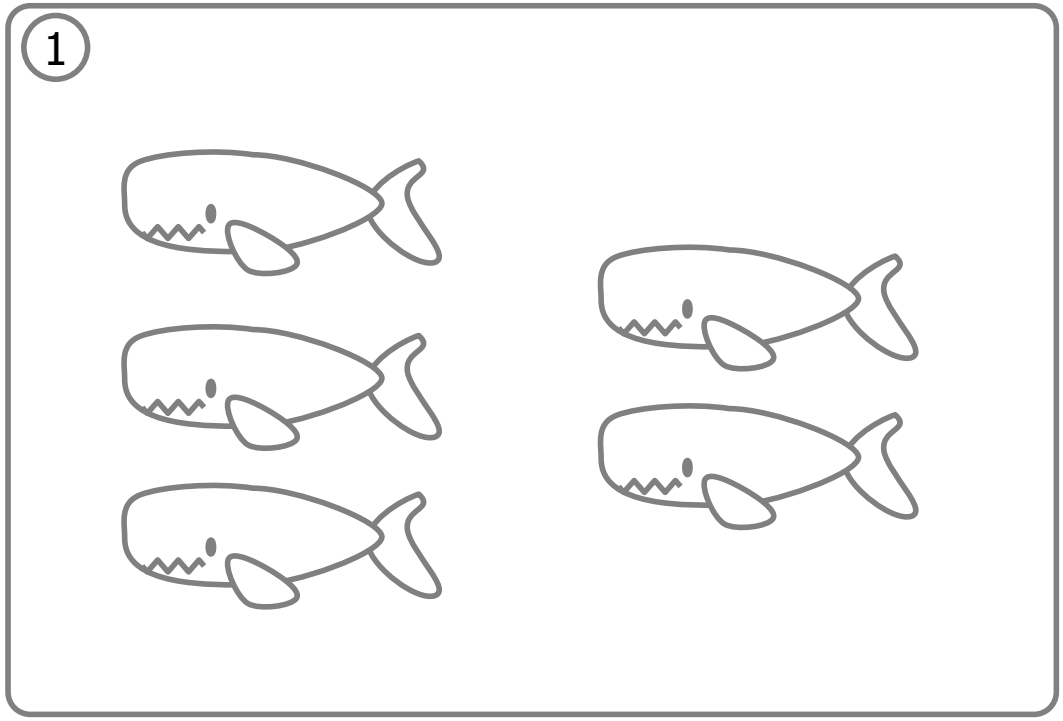
1

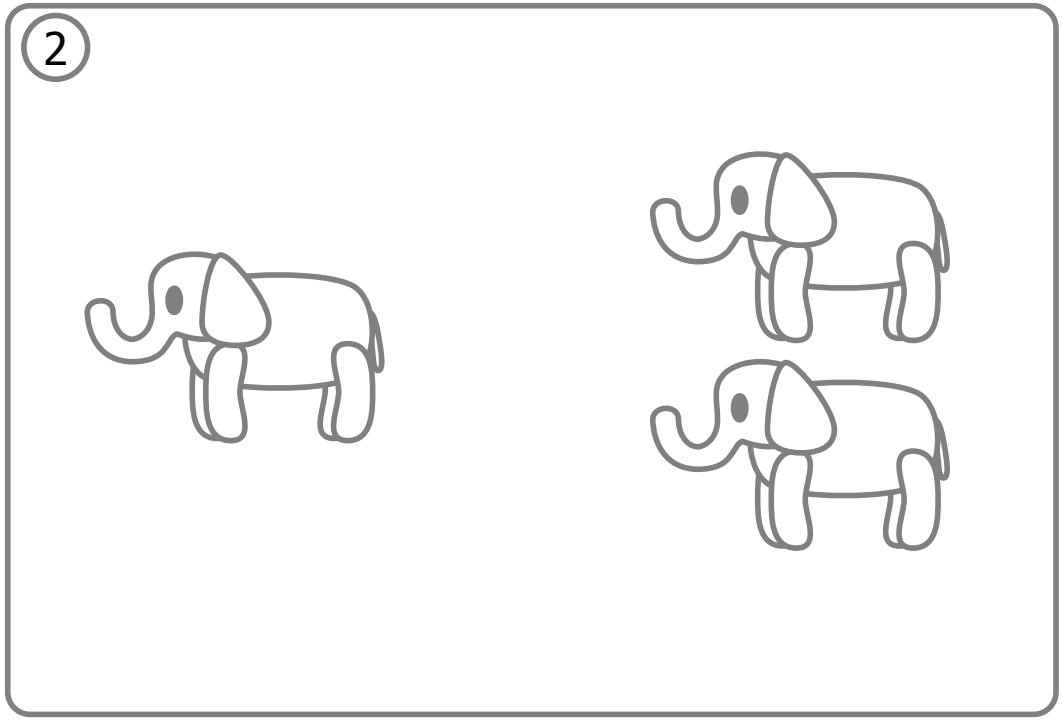
2

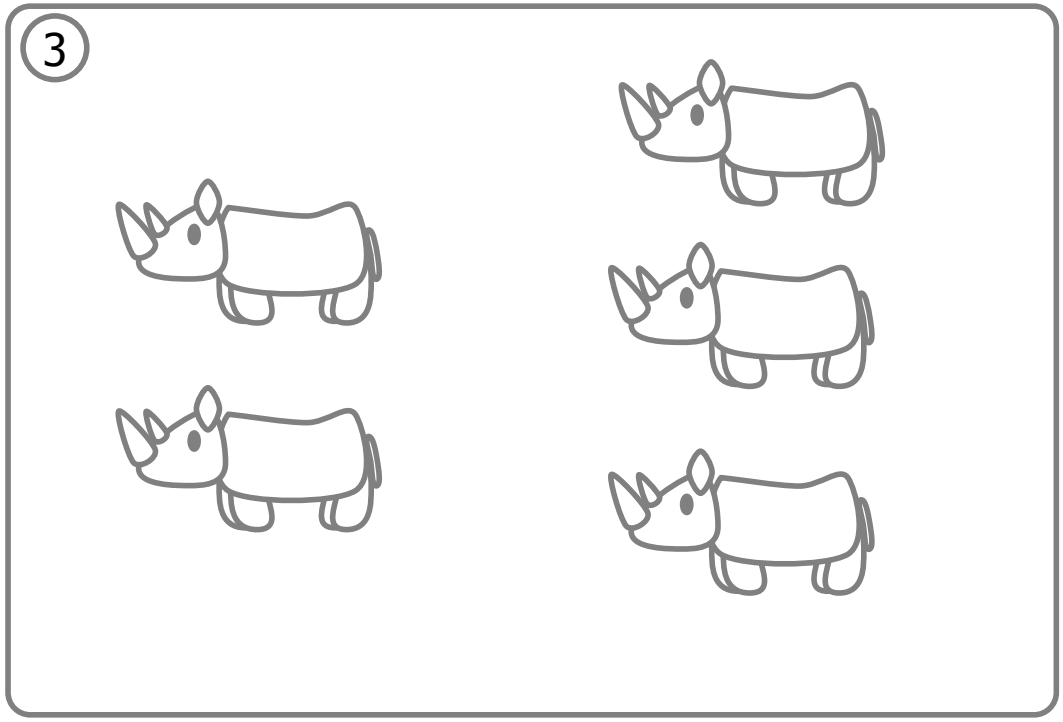
3

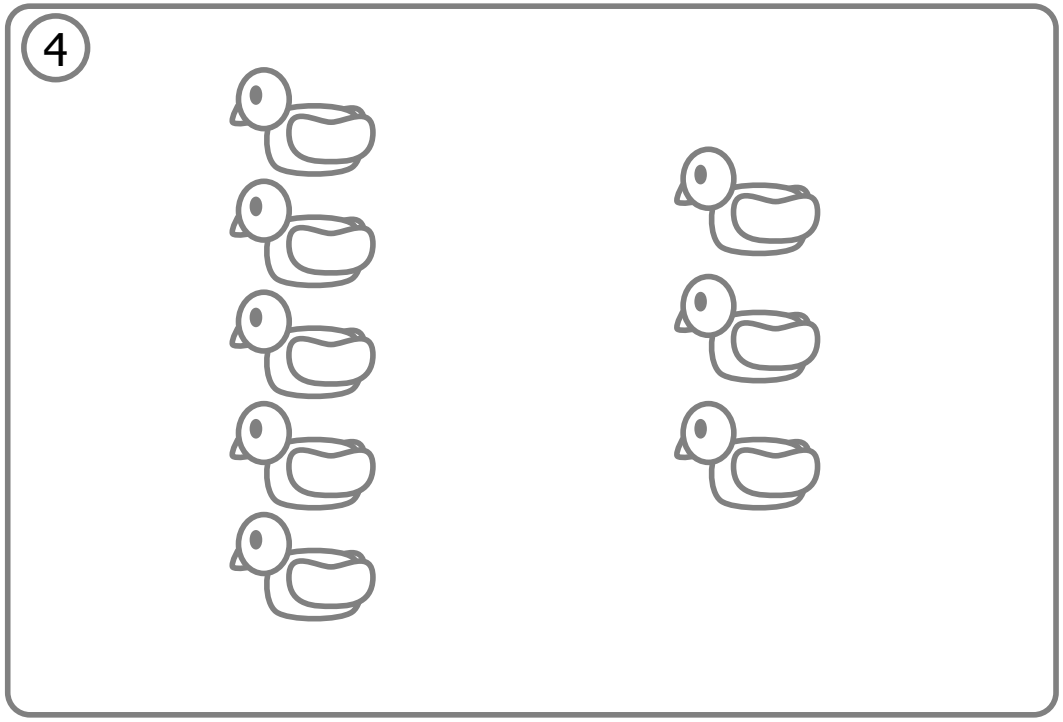
4

1

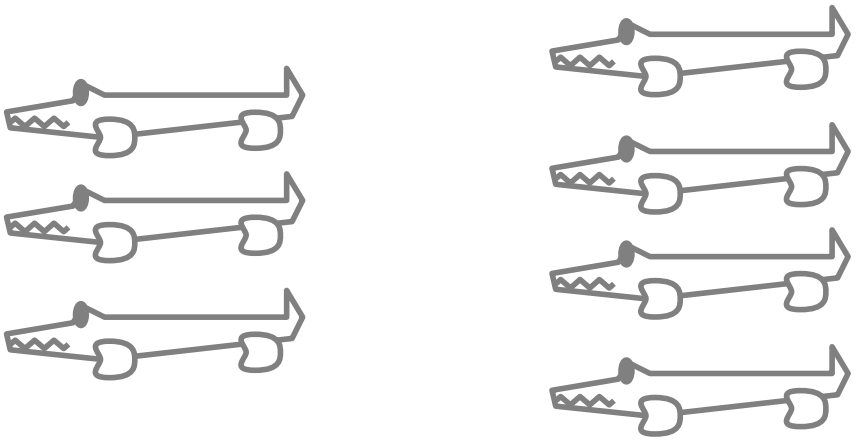

2

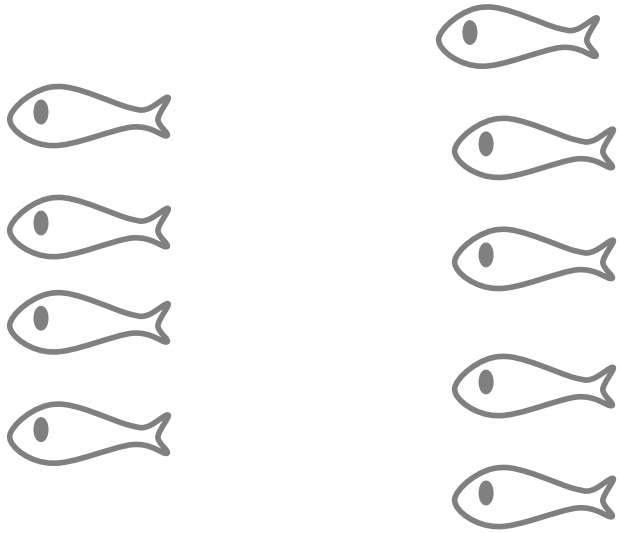

3

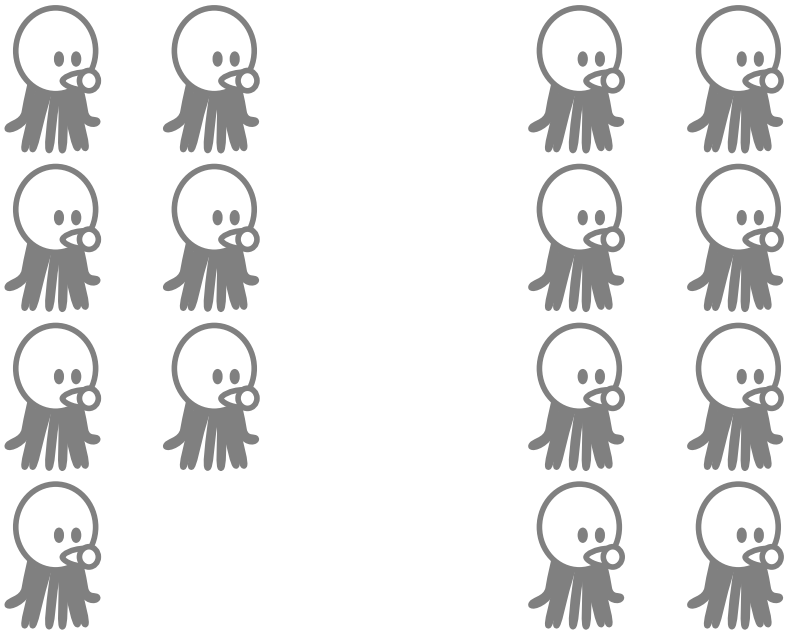

4

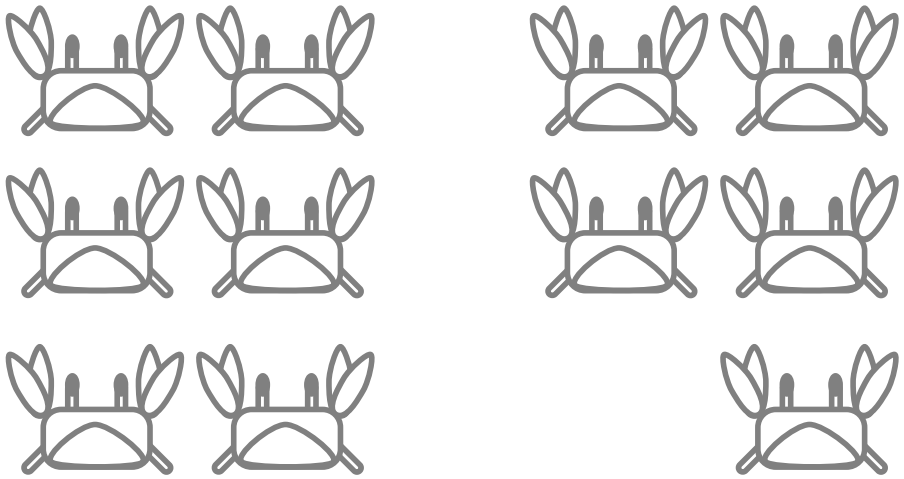

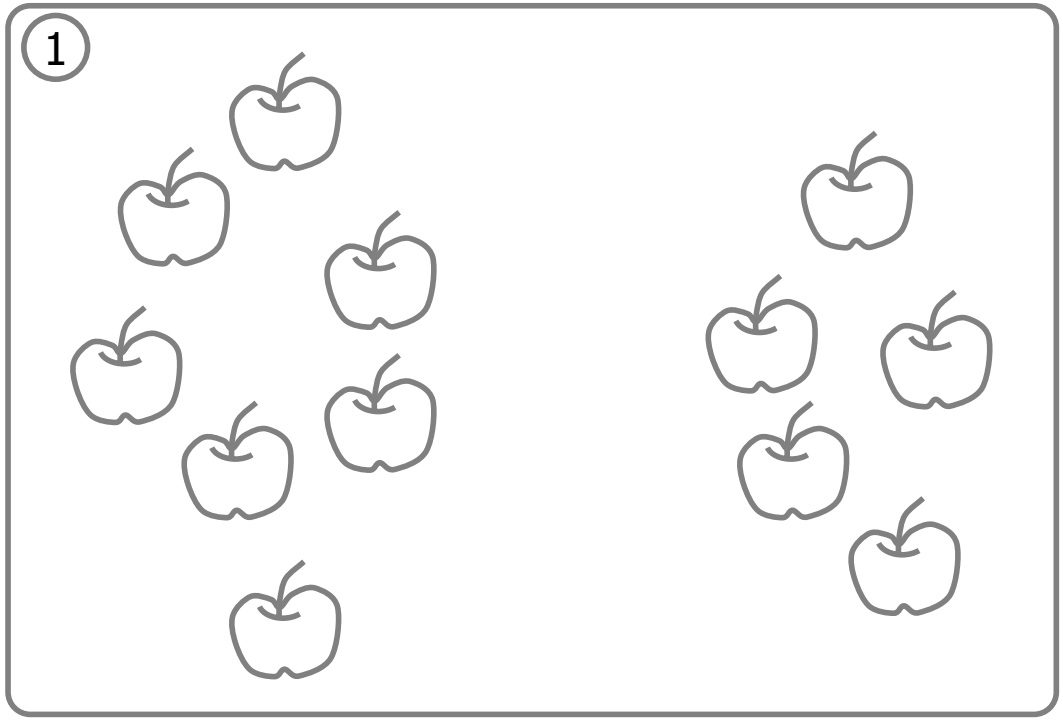
1

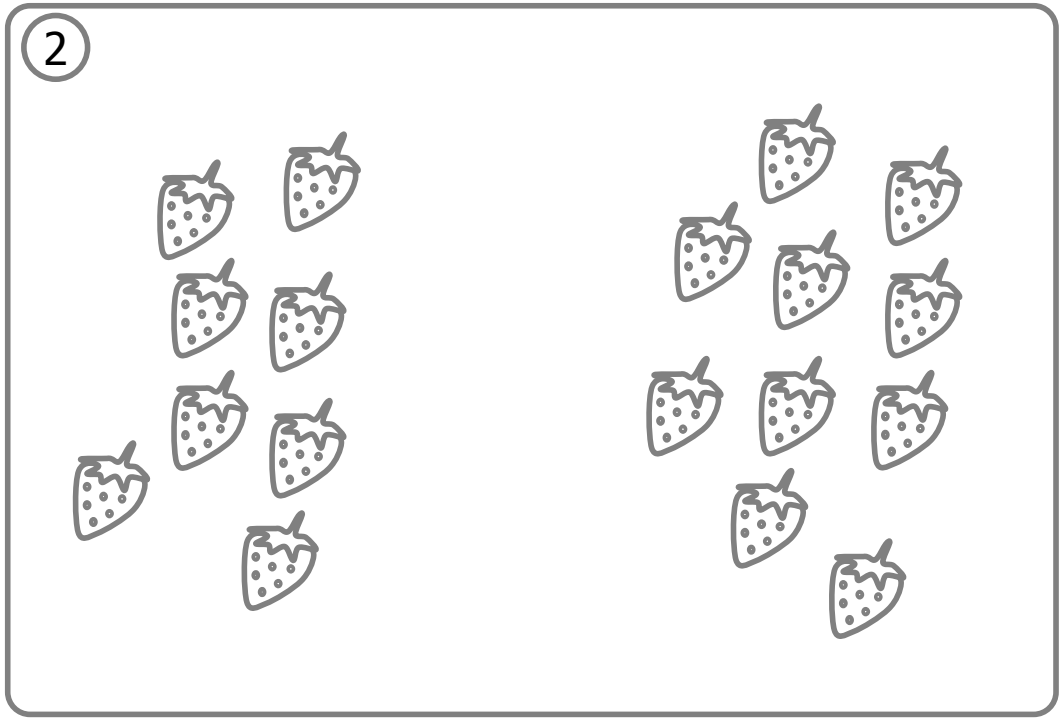
2

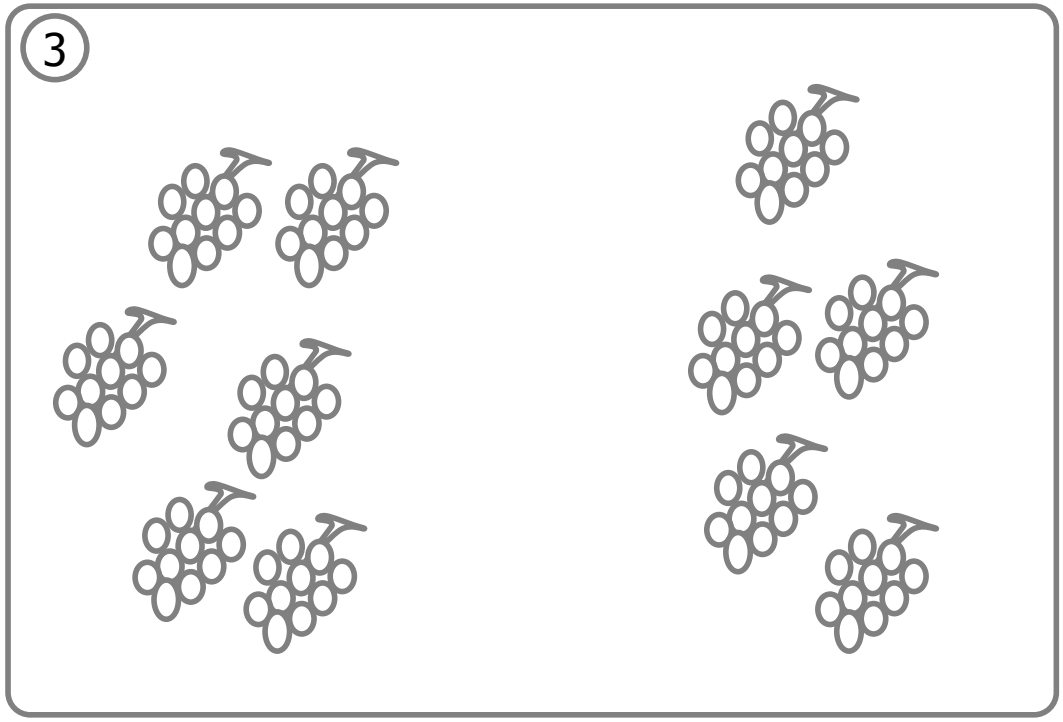
3

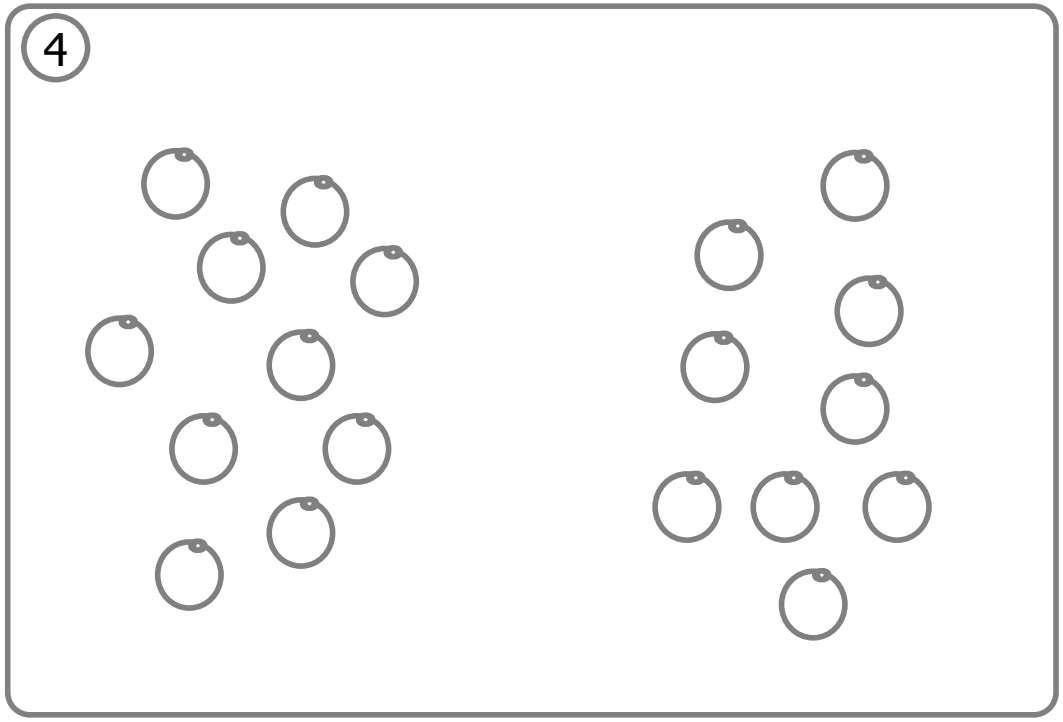
4

1

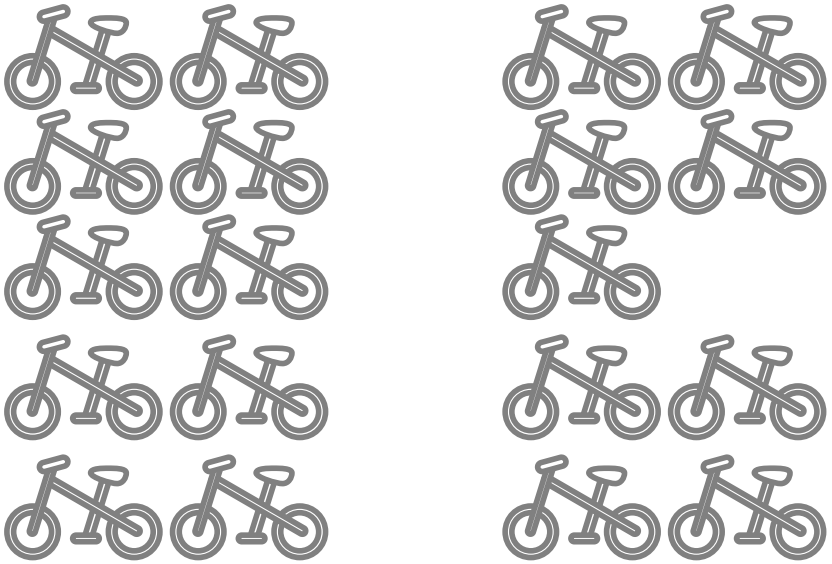

2

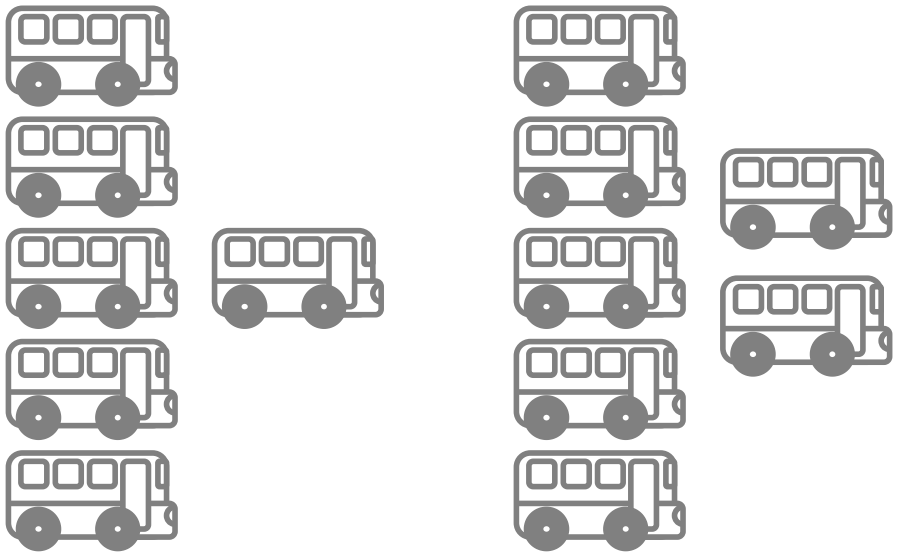

3

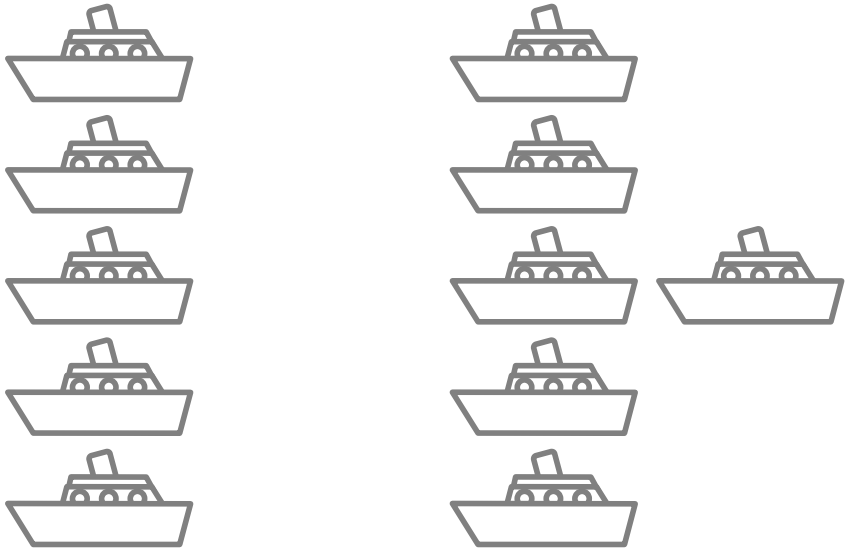

4

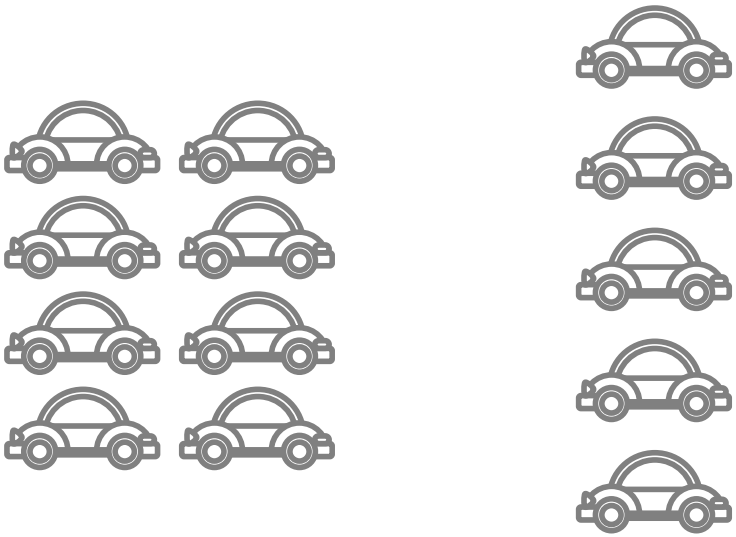

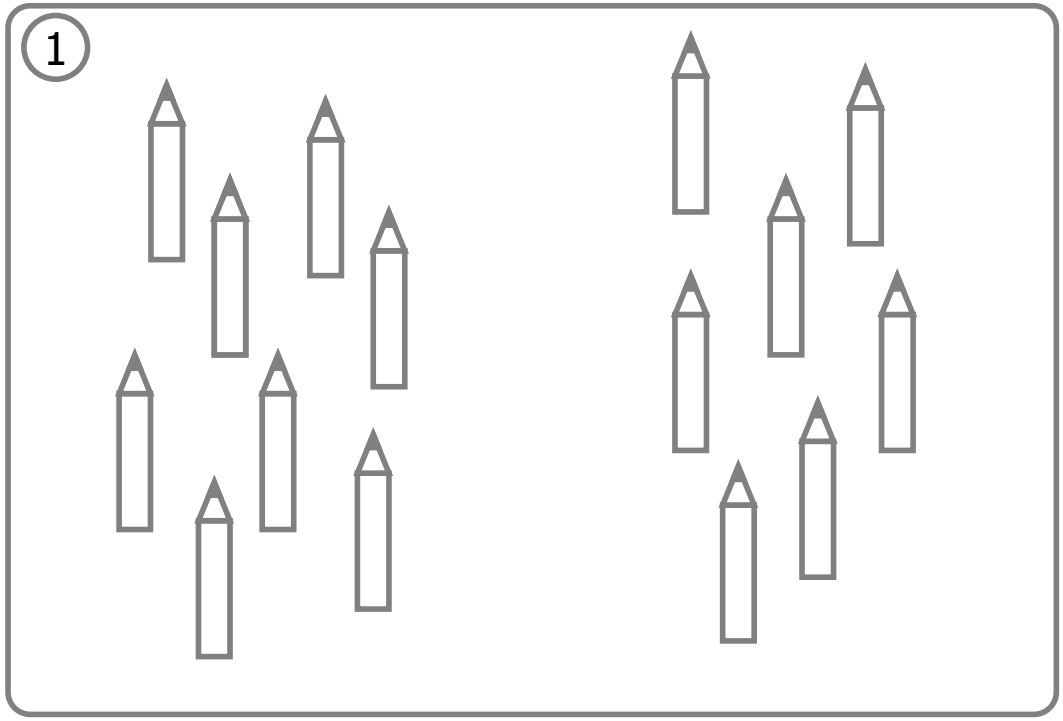
1

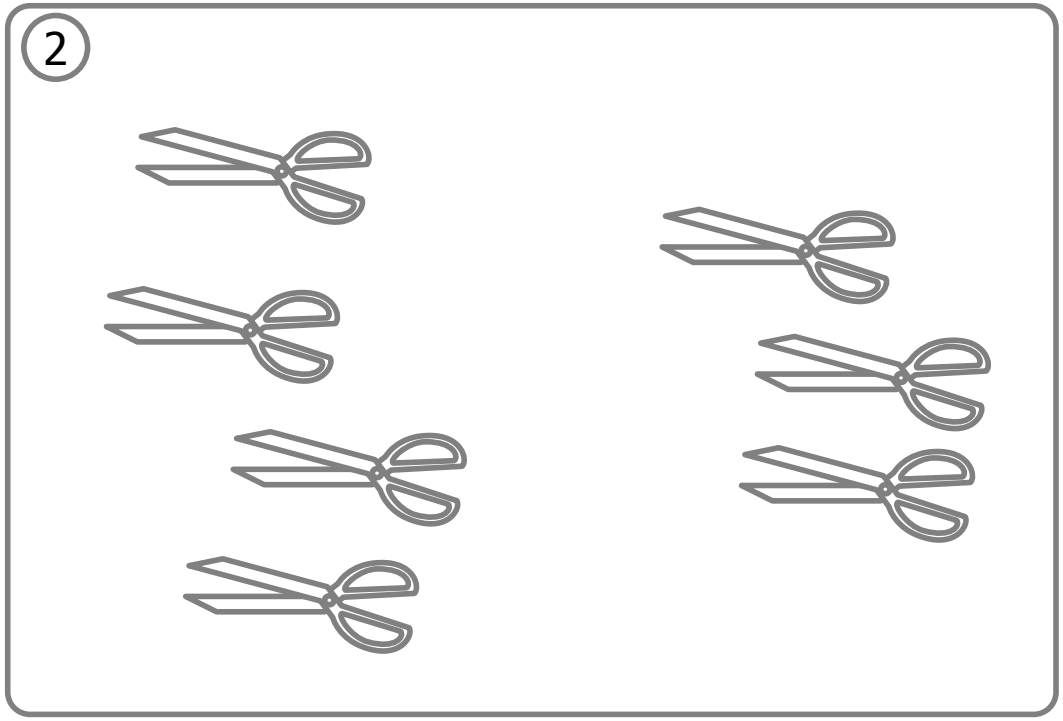
2

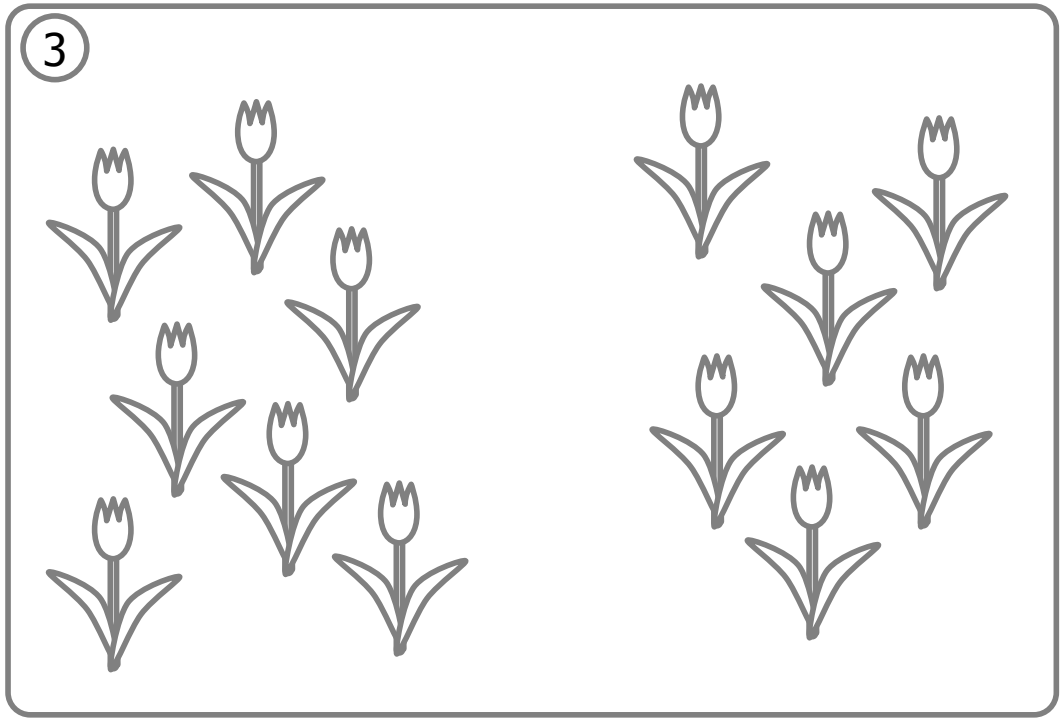
3

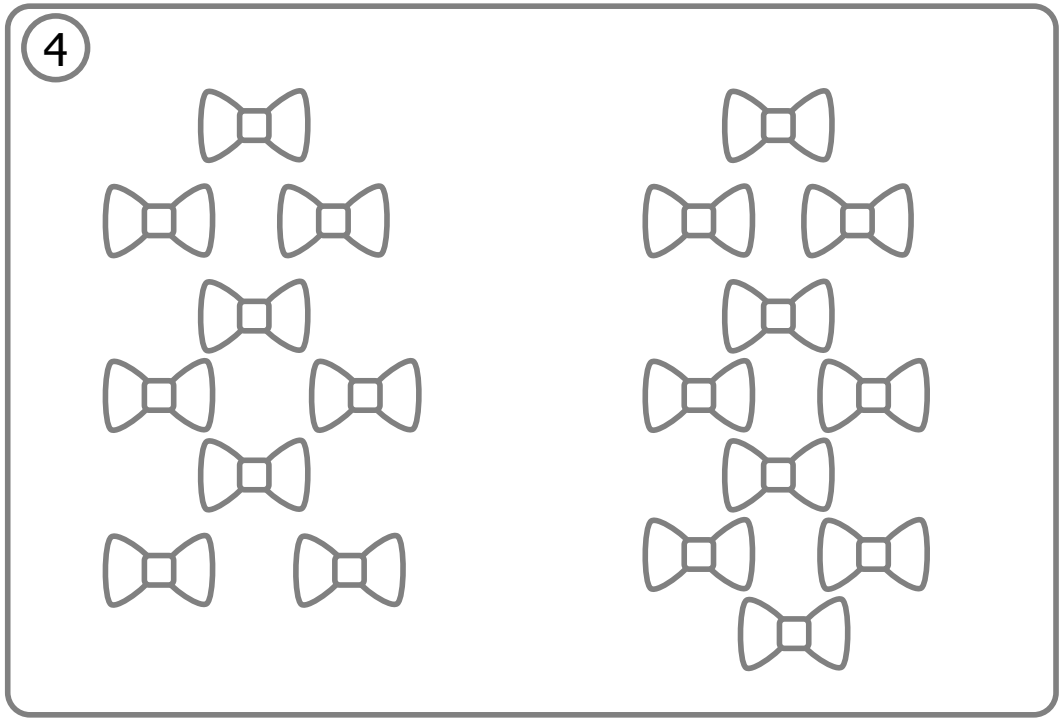
4

[あといくつ1]

使い方イメージ

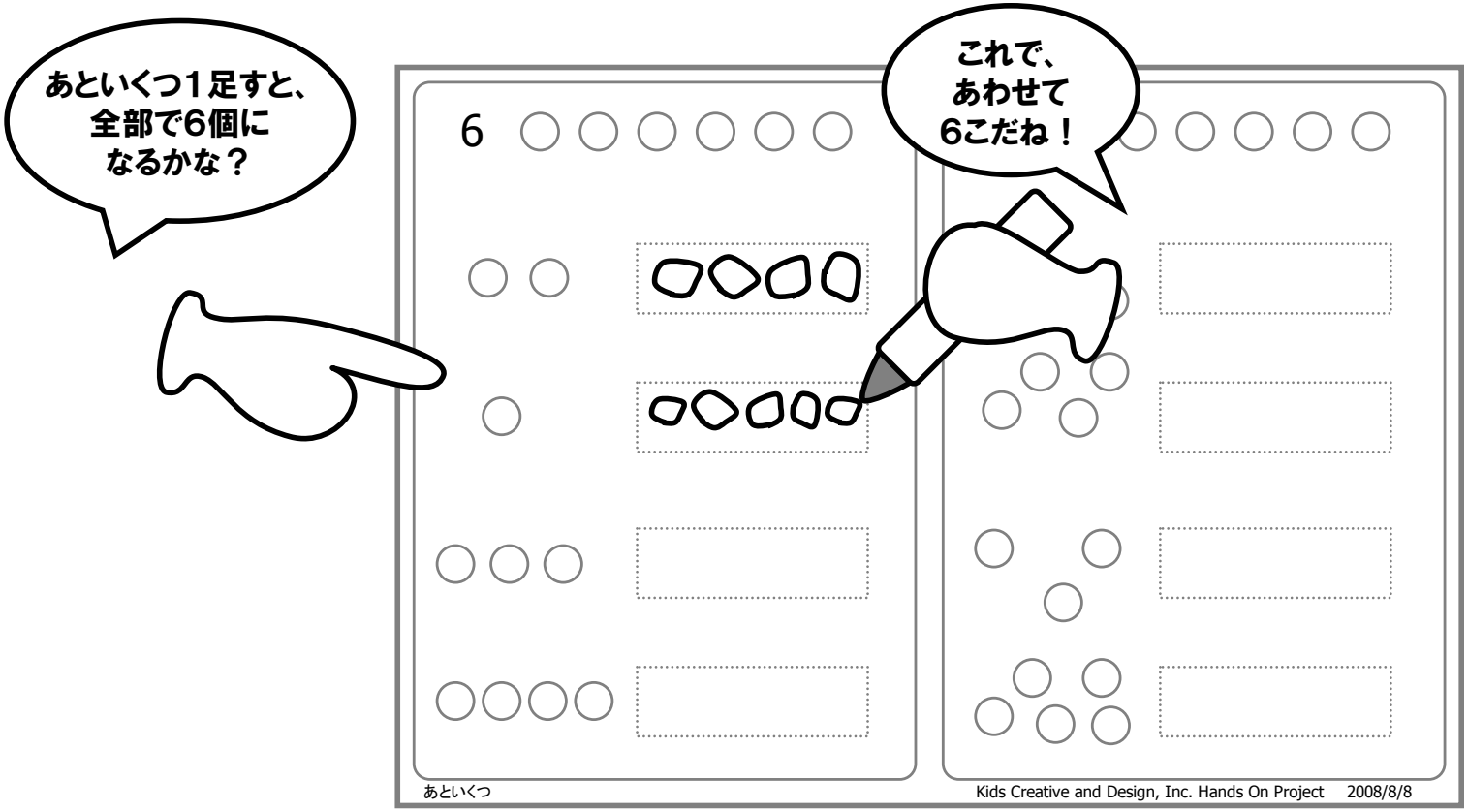

5

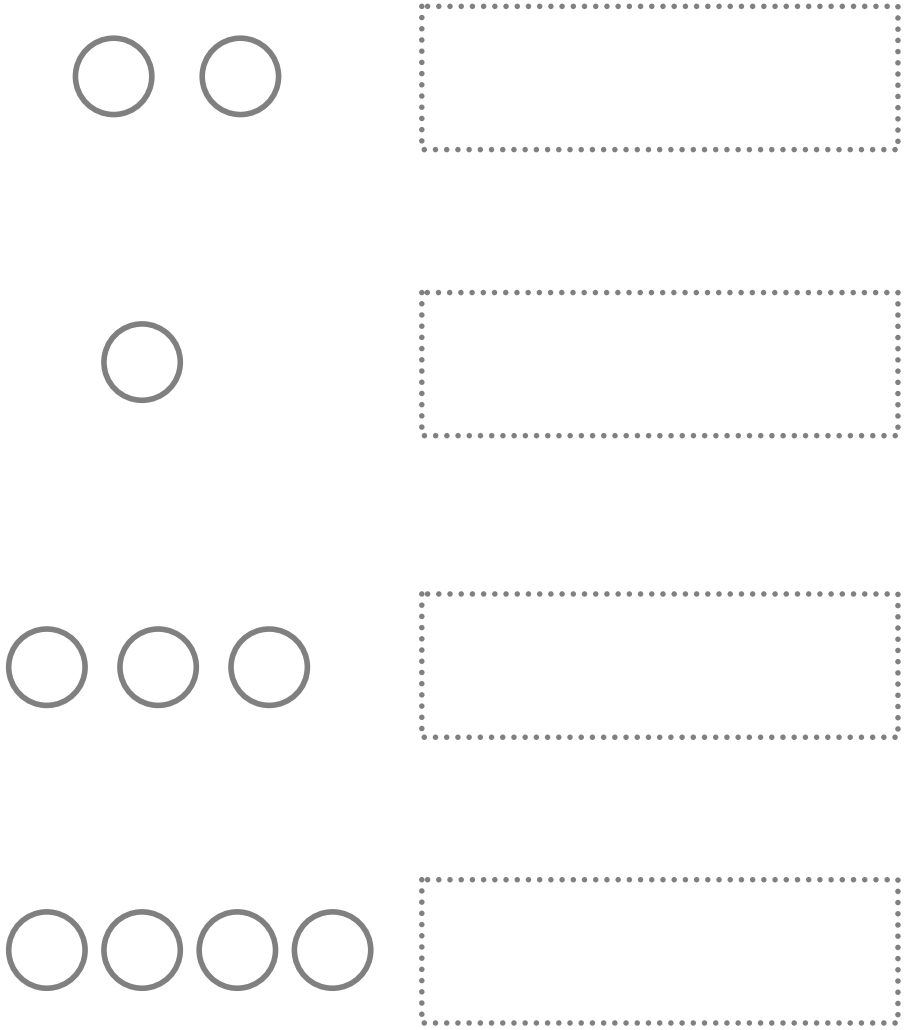

5

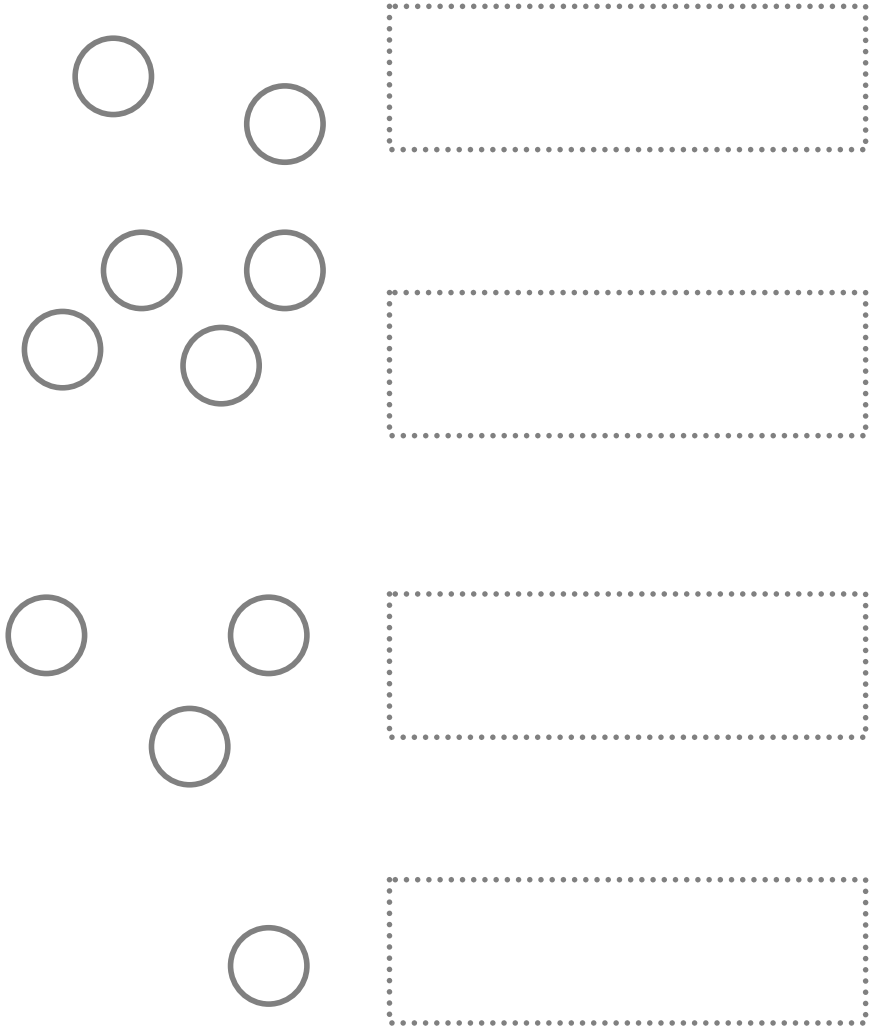

6

6

7

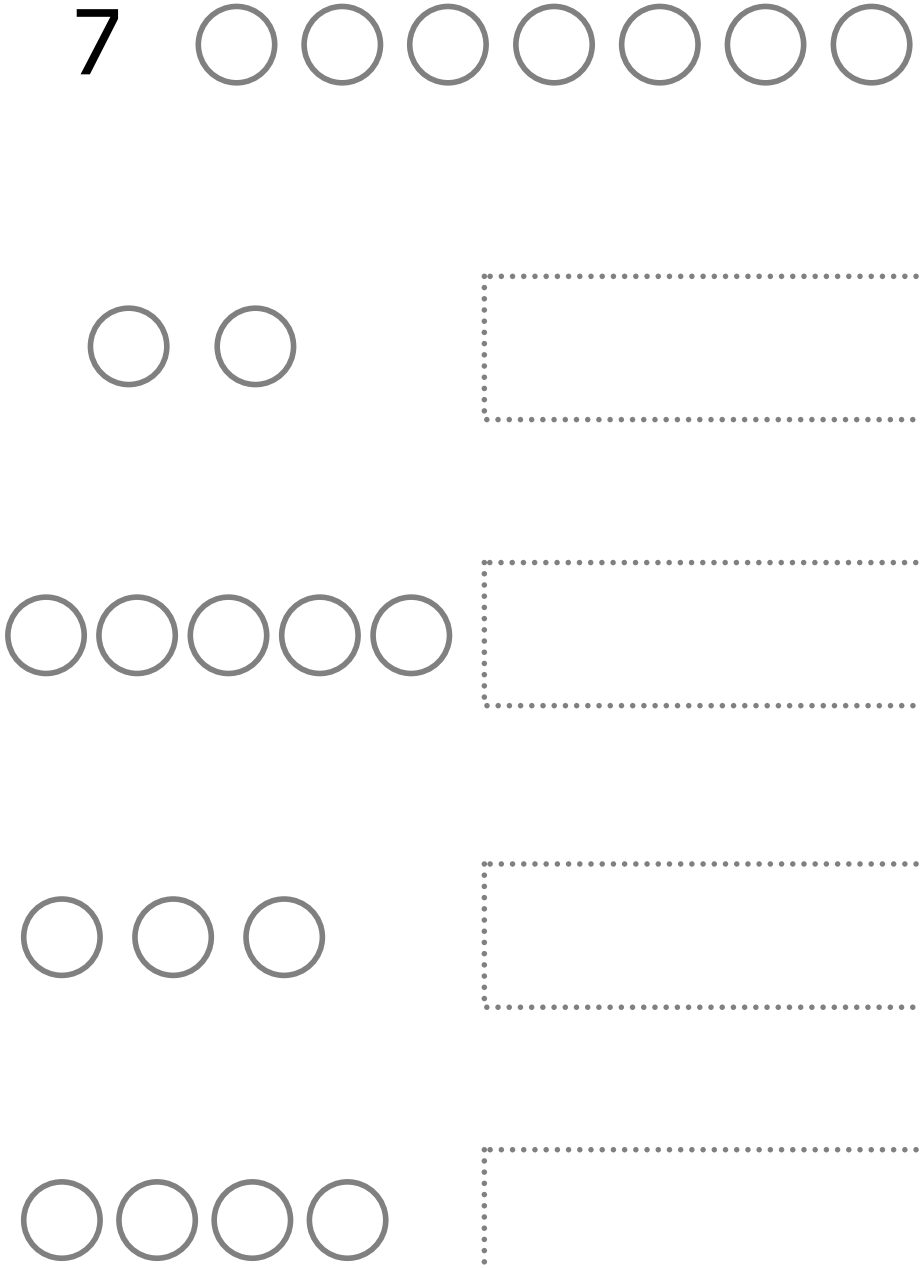

7

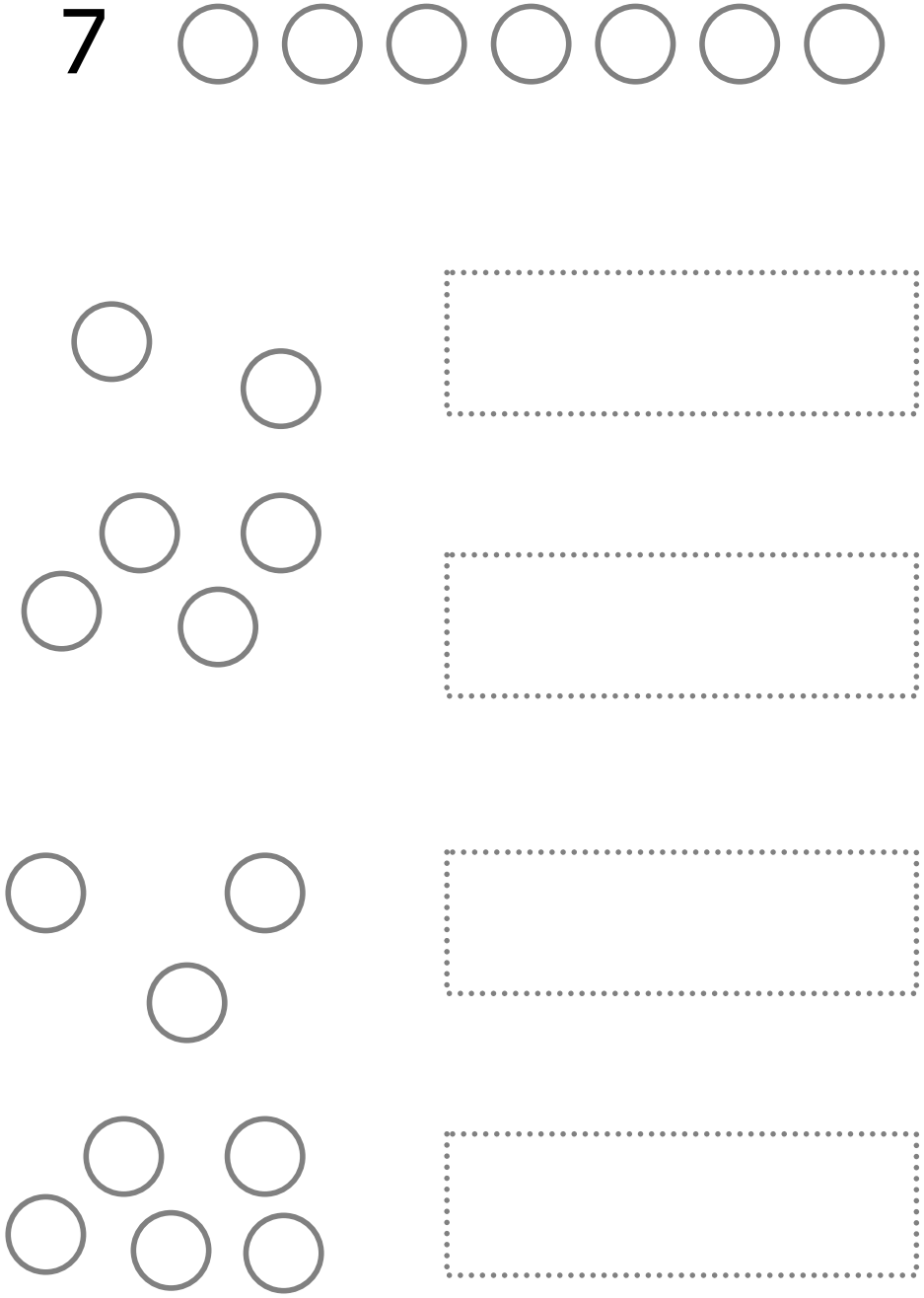

8

8

9

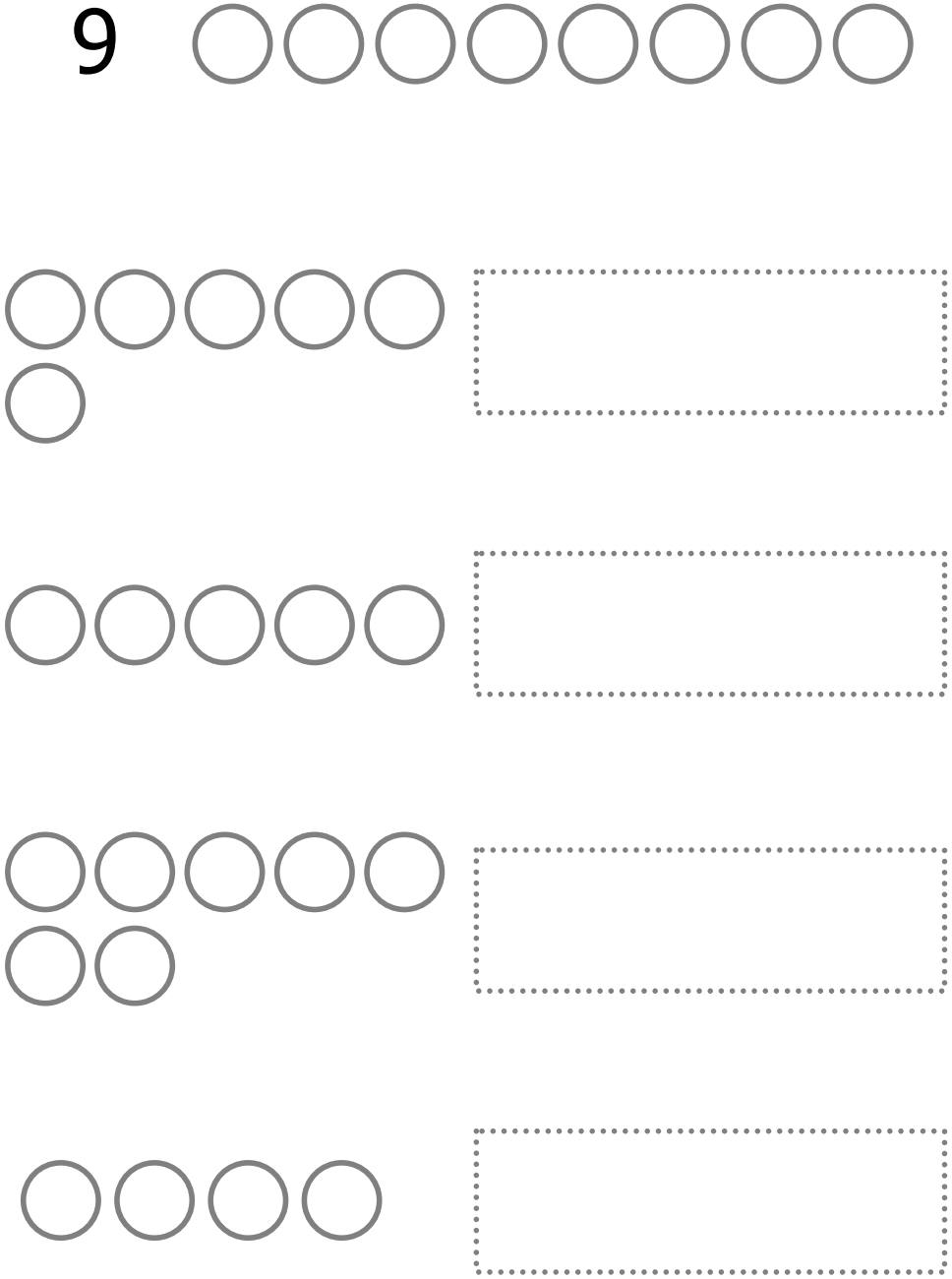

9

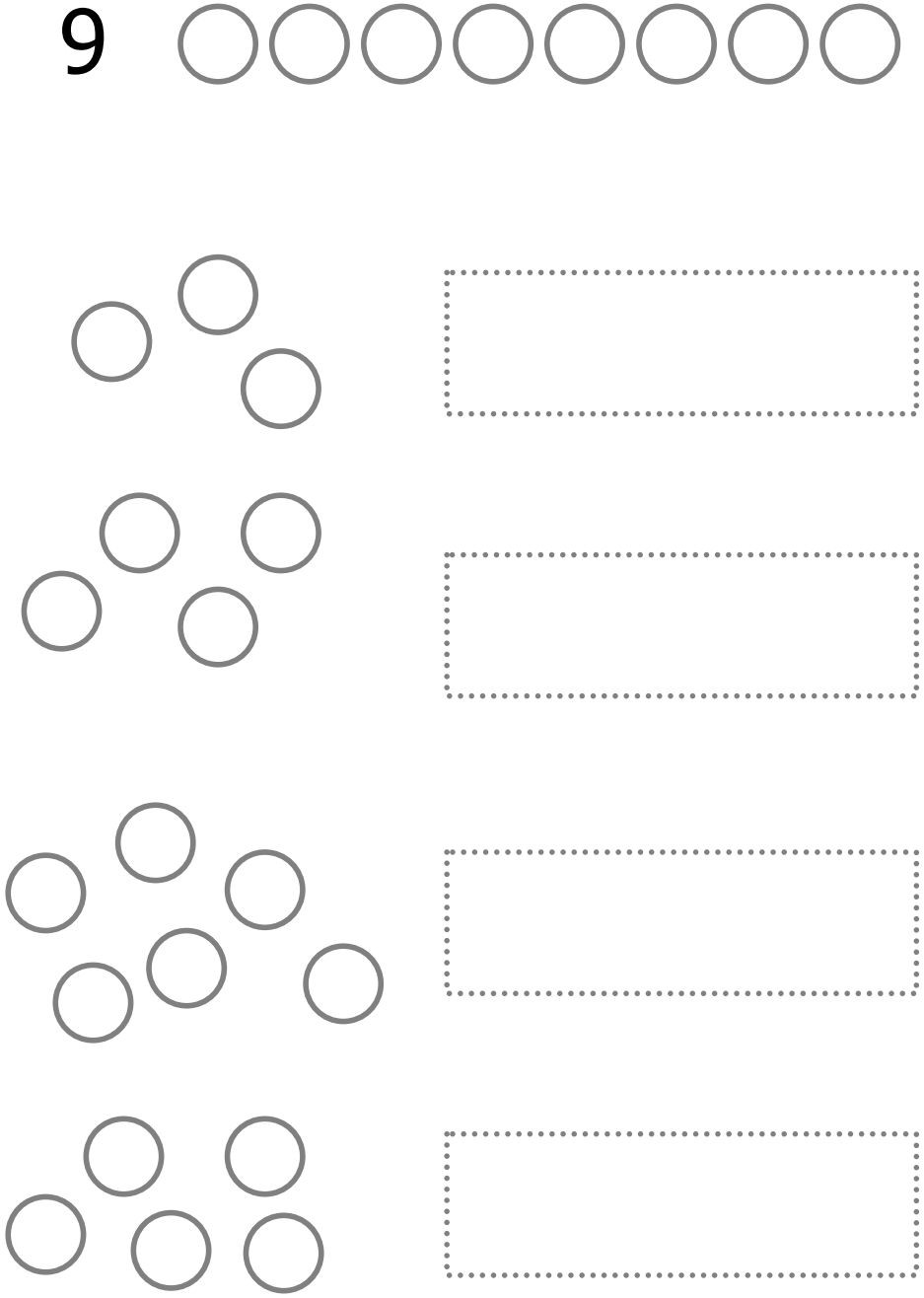

10

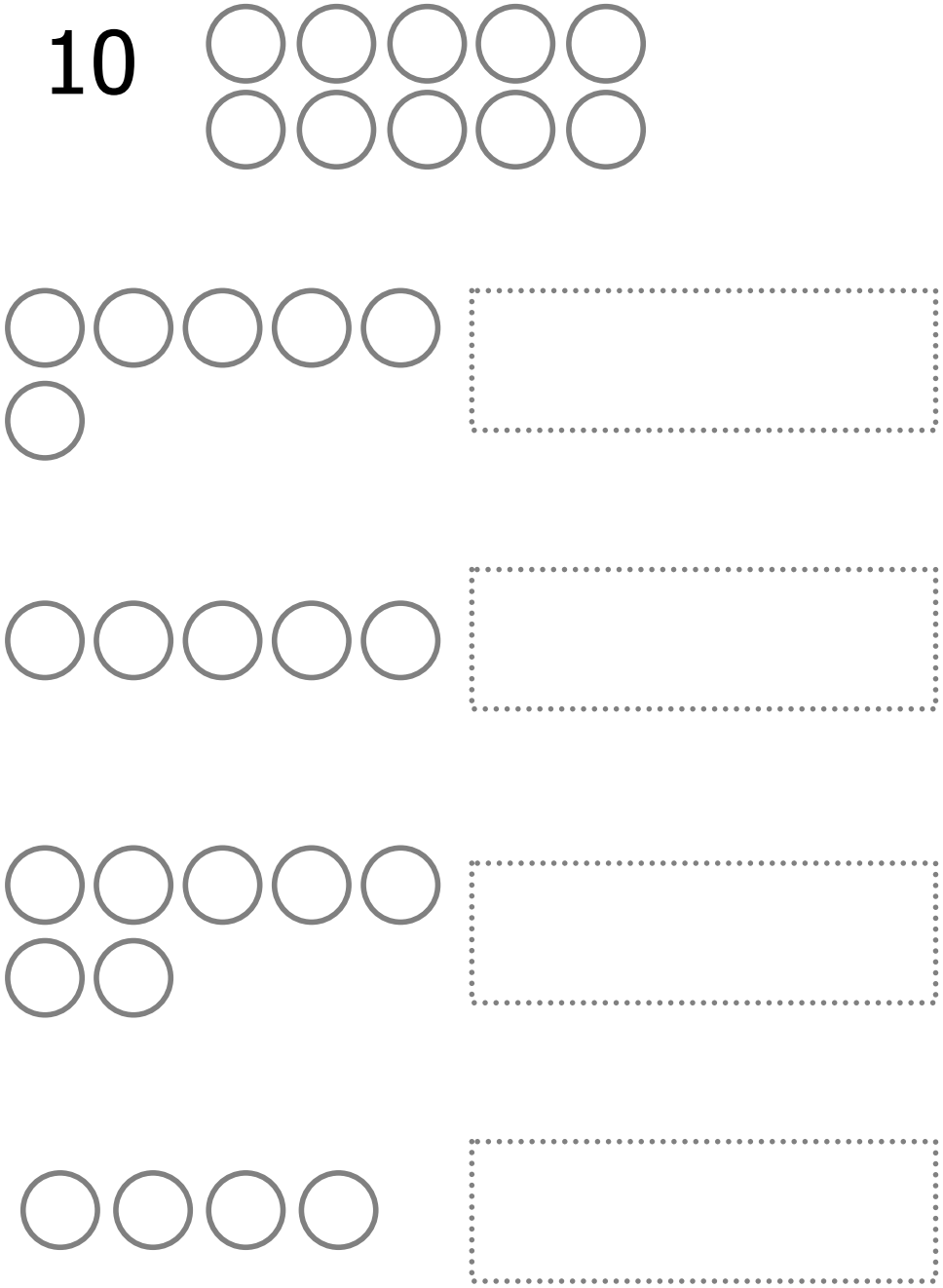

10

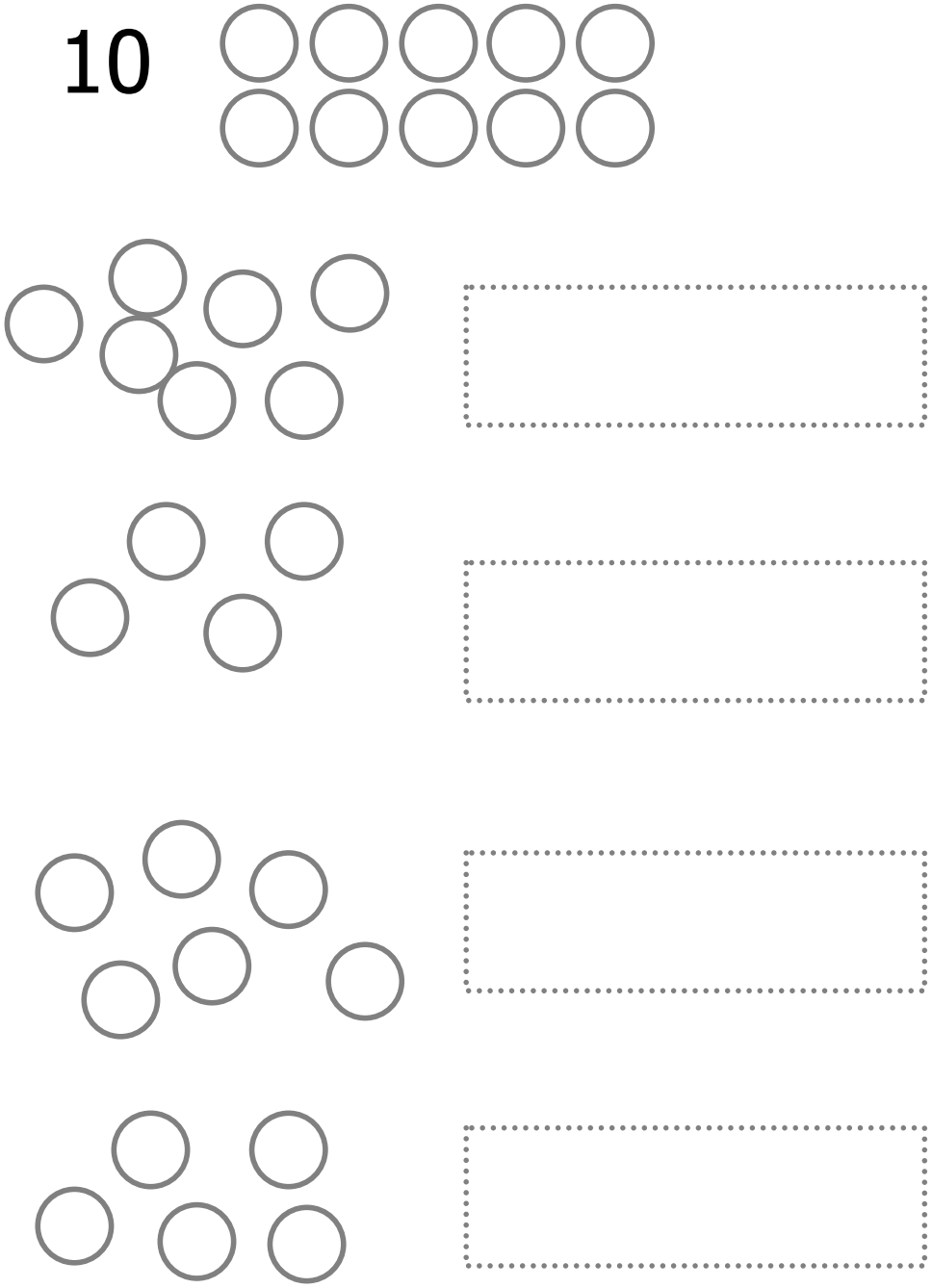

[あわせていくつ1]

使い方イメージ

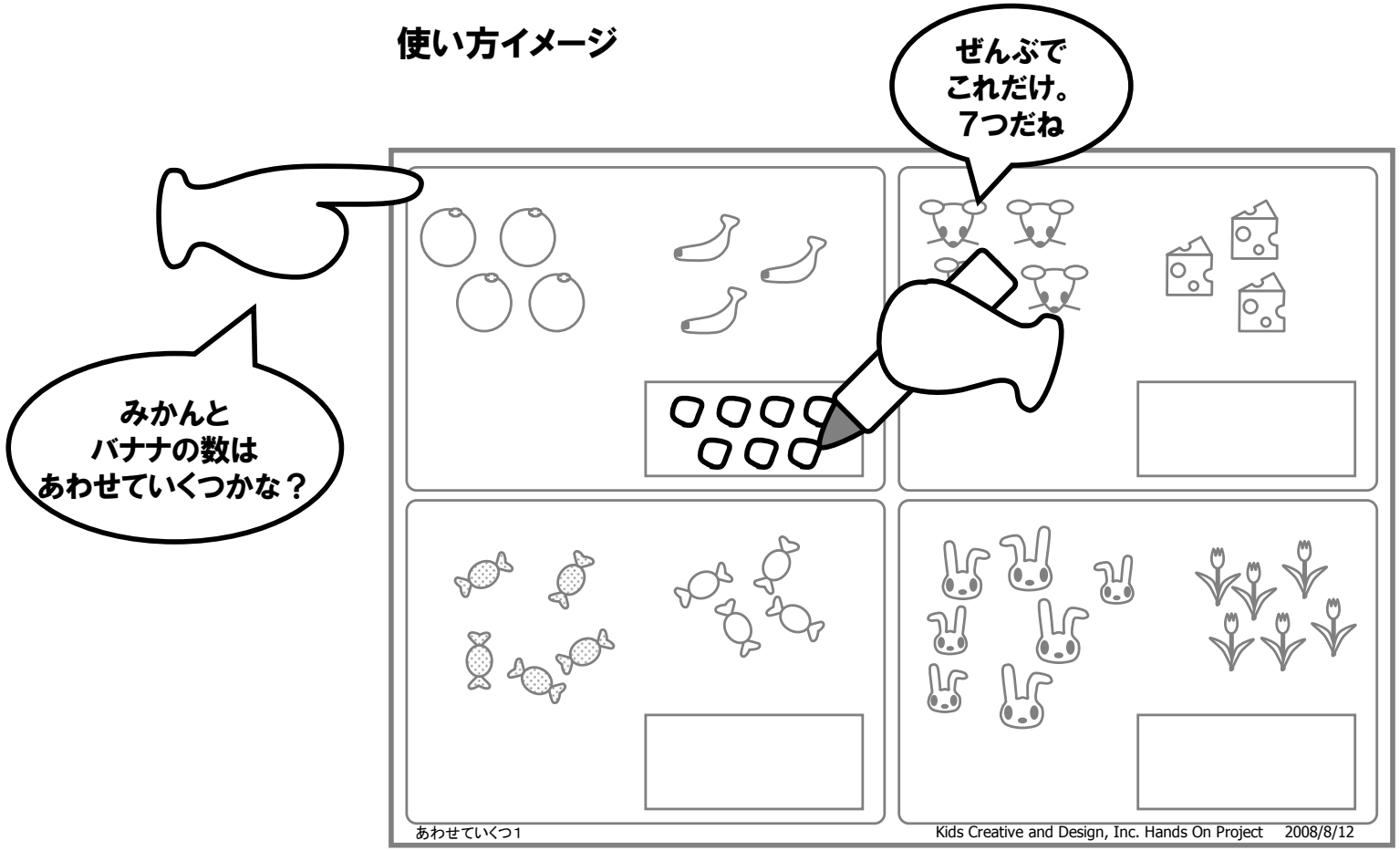

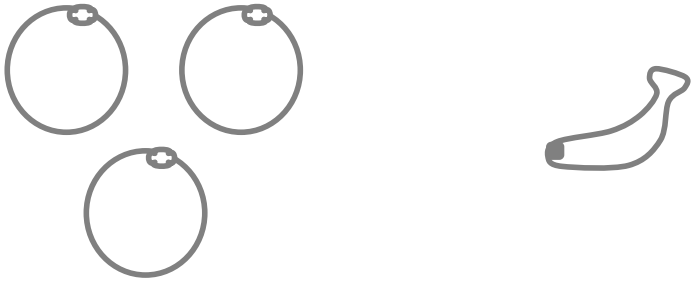

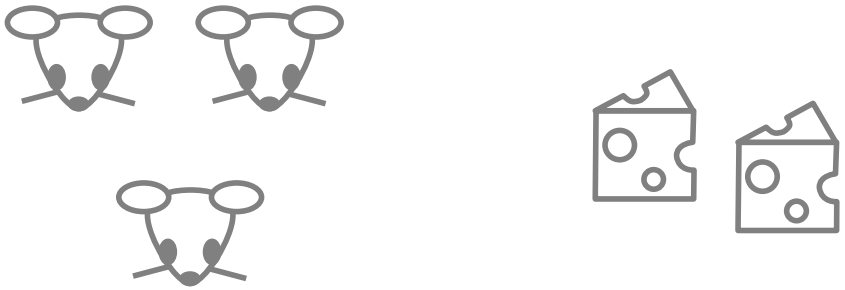

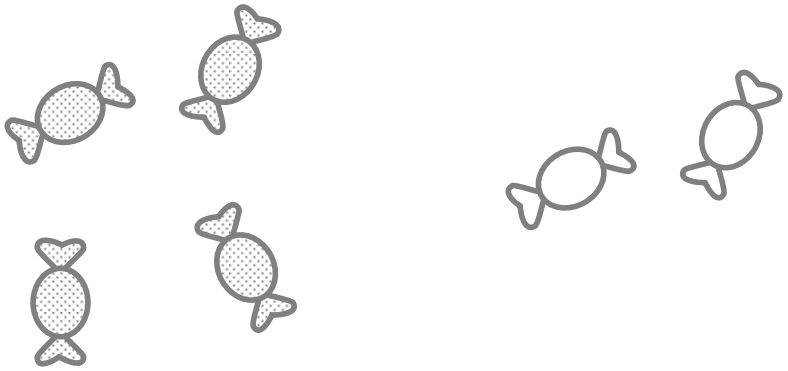

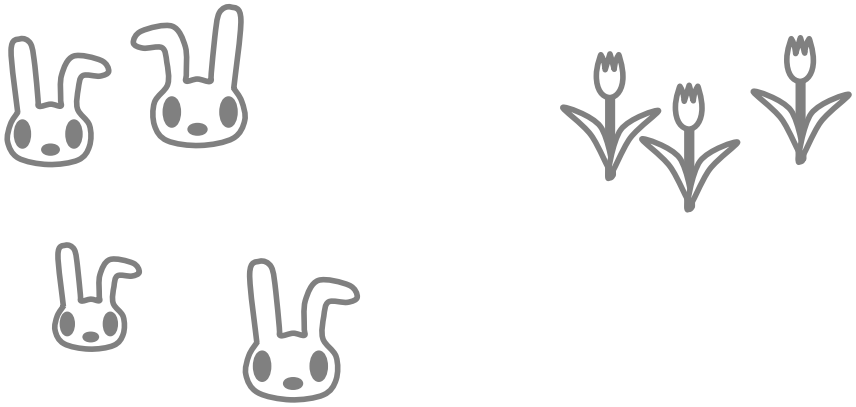

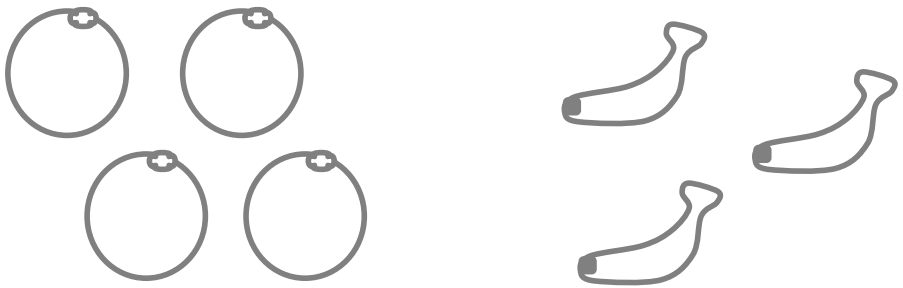

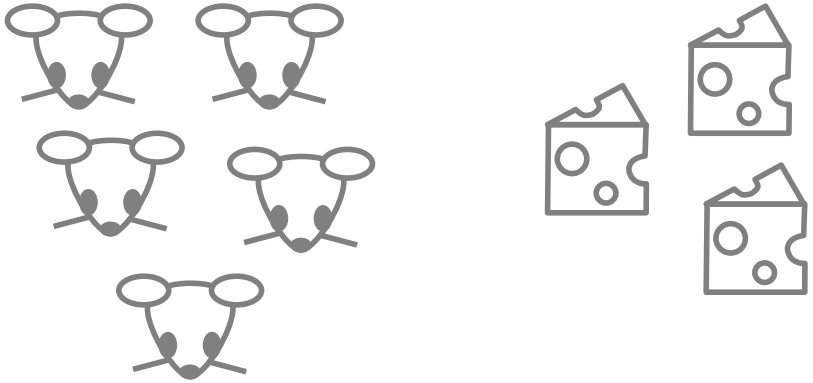

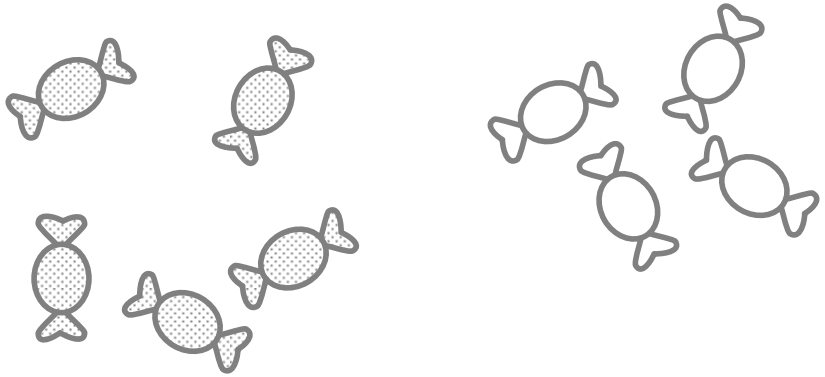

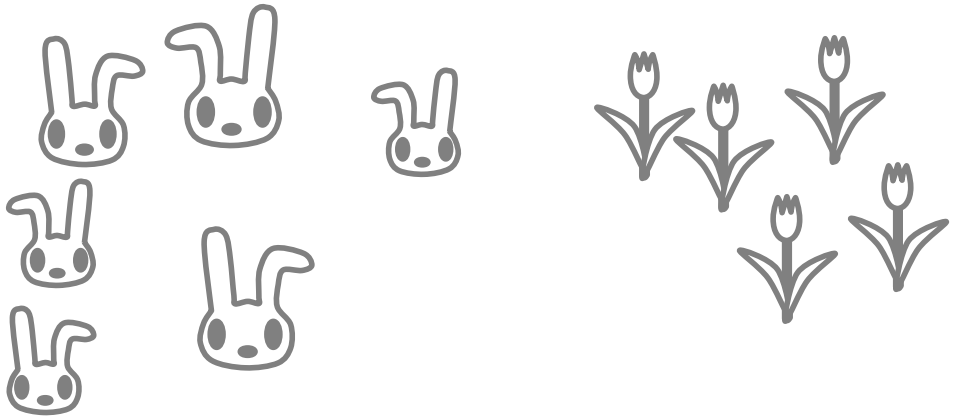

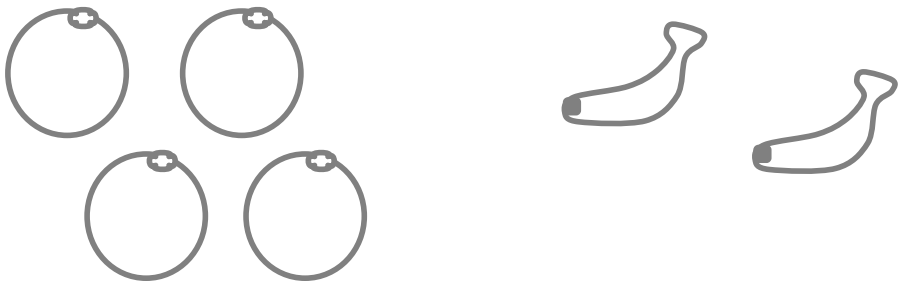

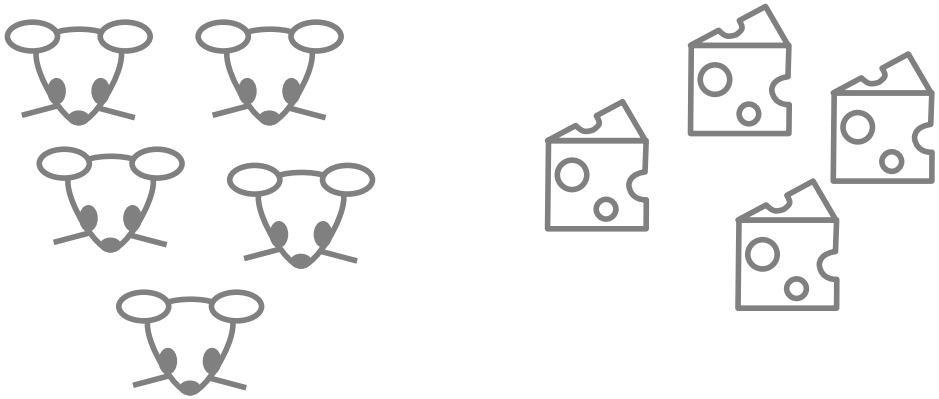

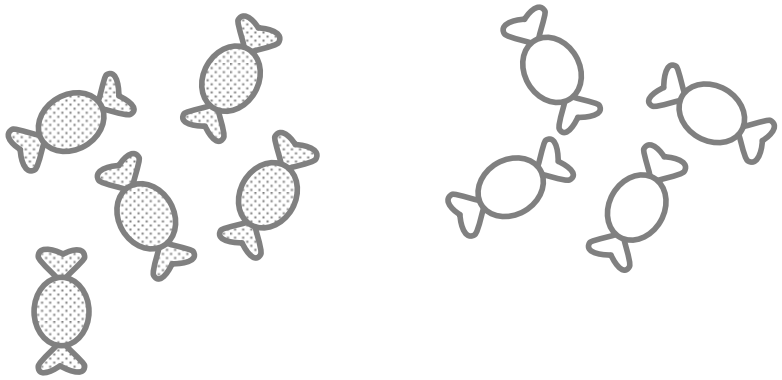

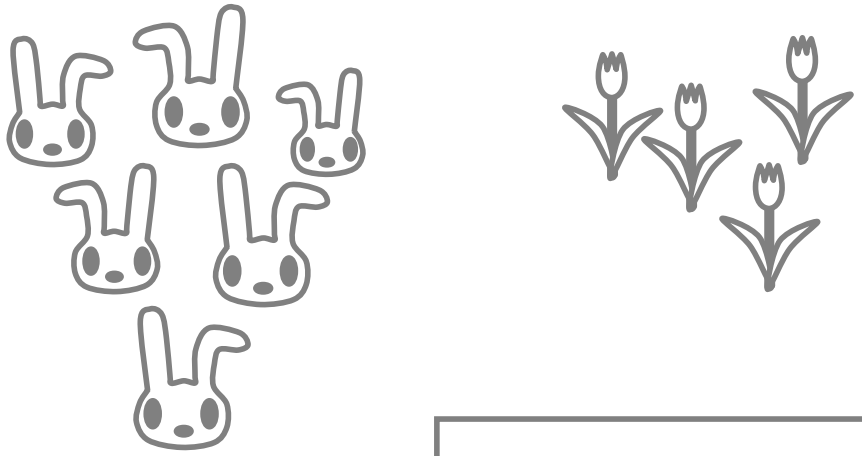

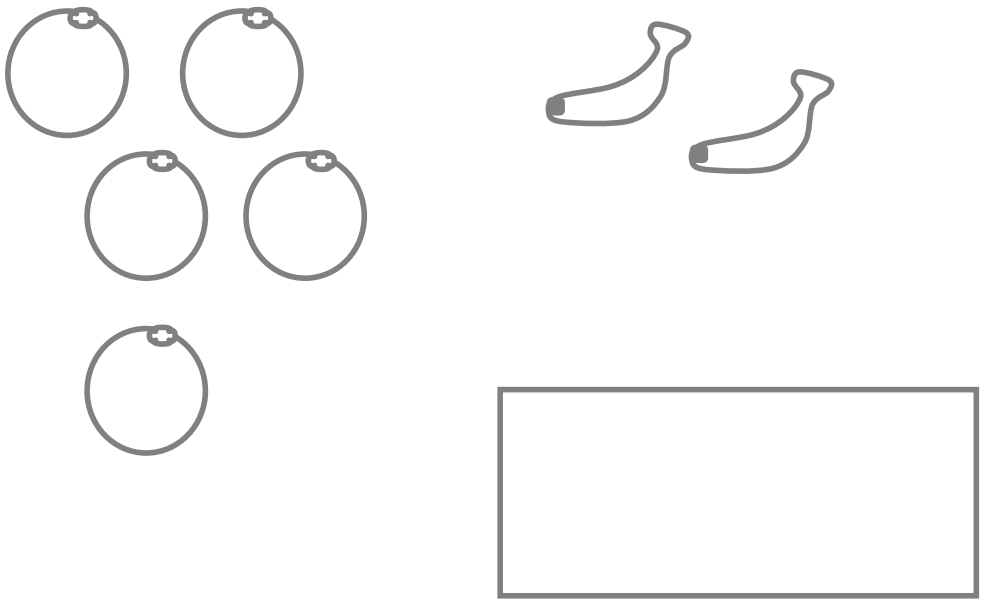

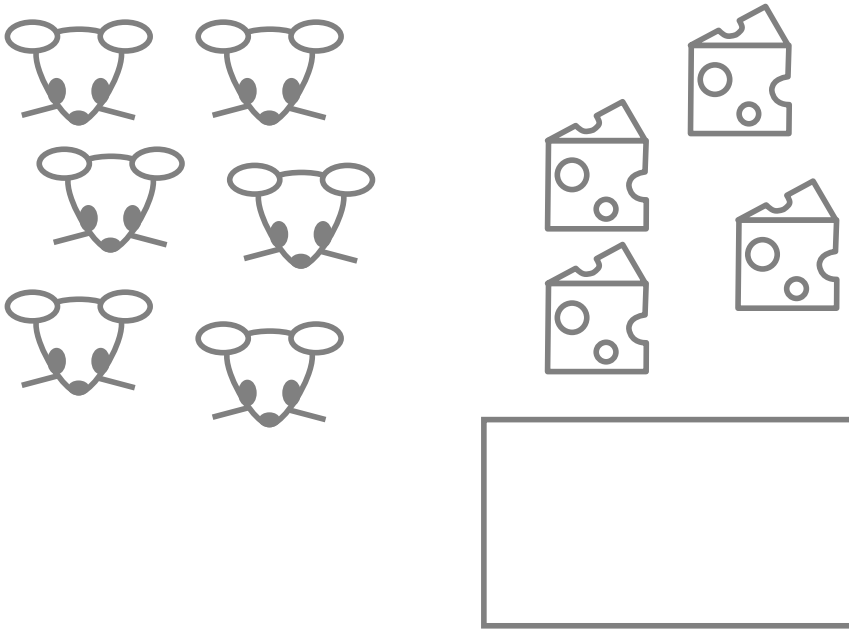

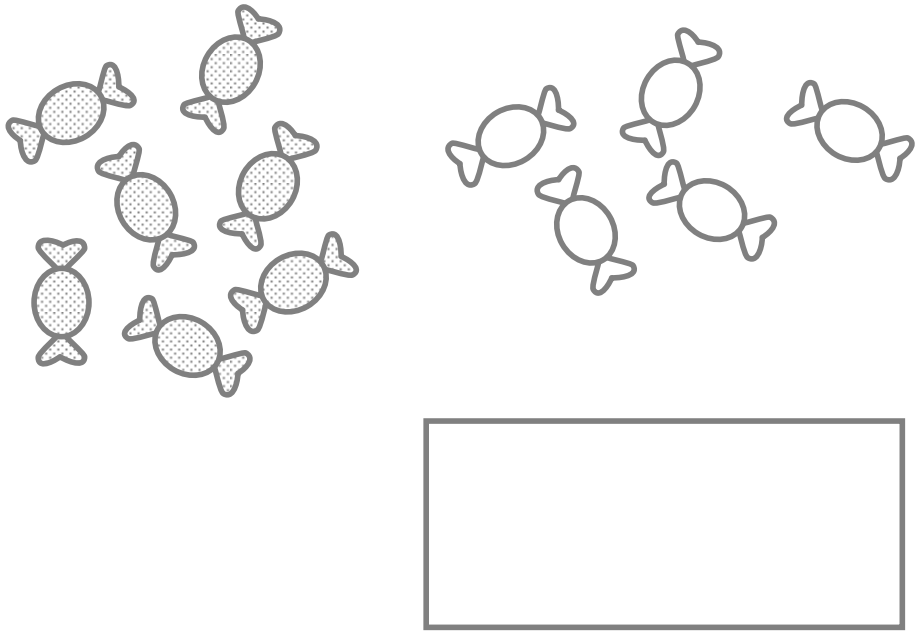

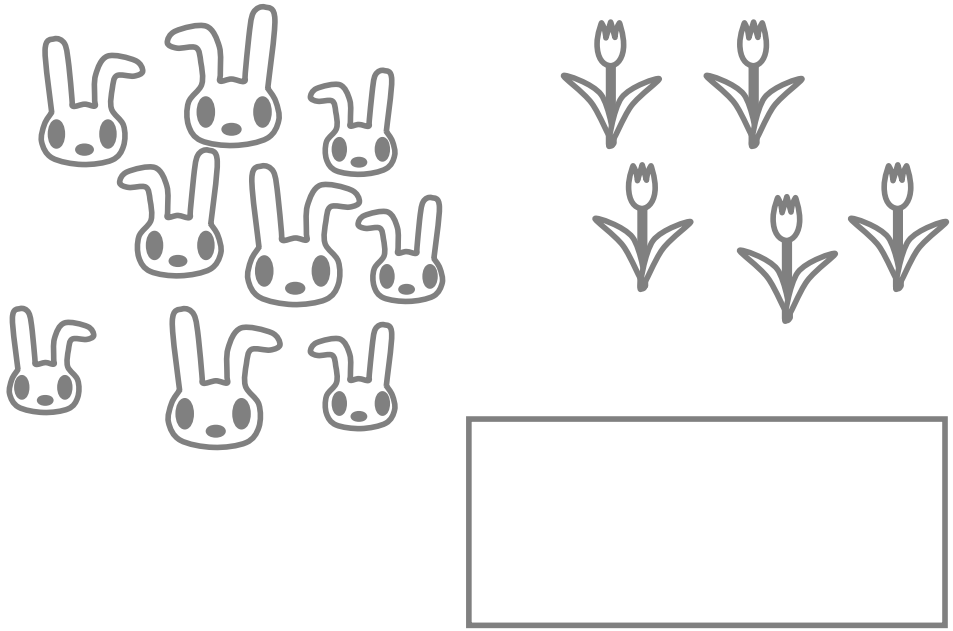

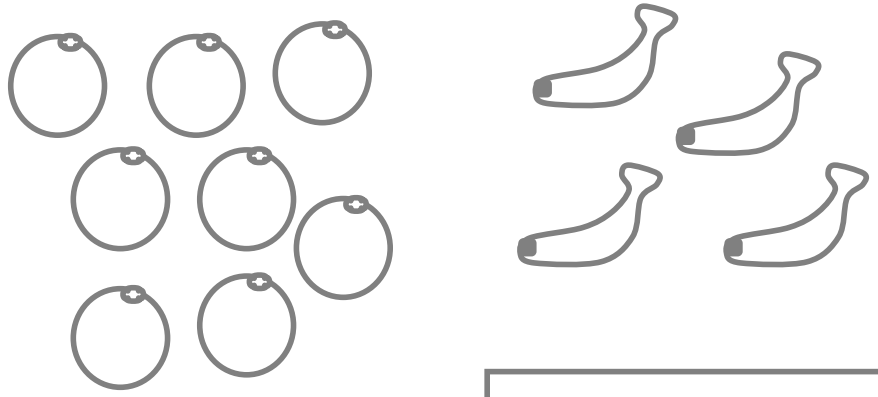

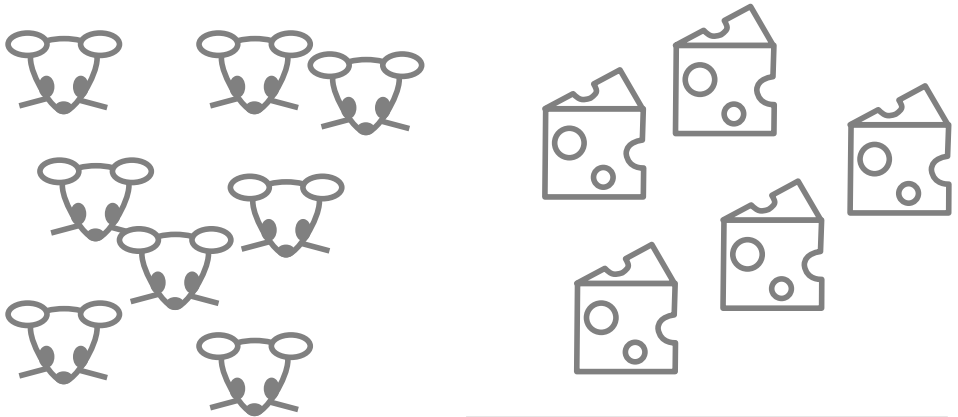

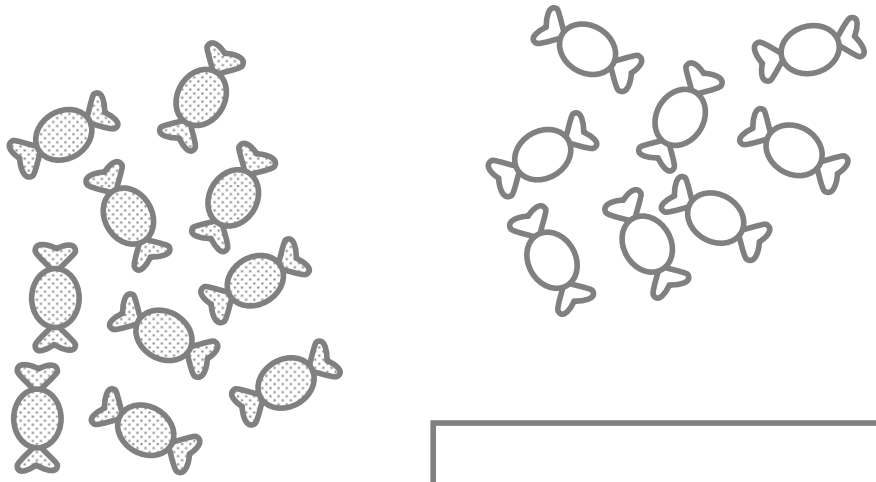

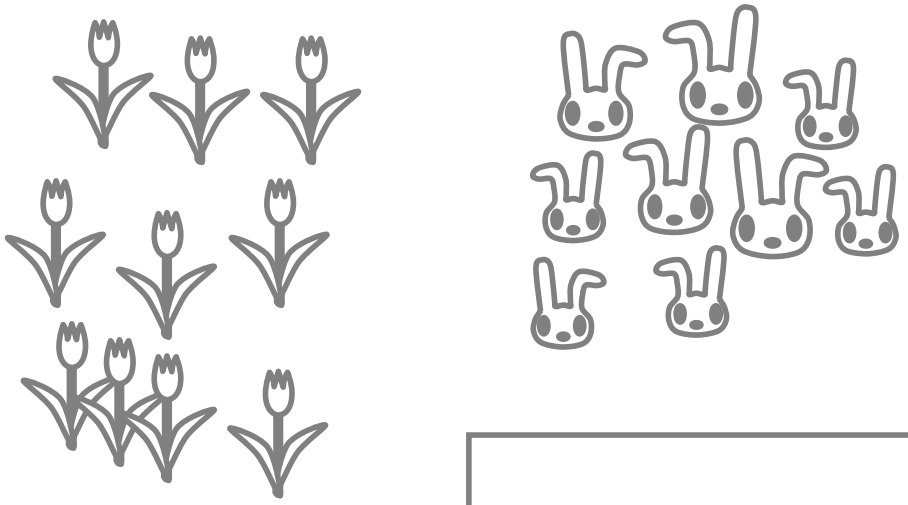

[たしたらいくつ1]

使い方イメージ

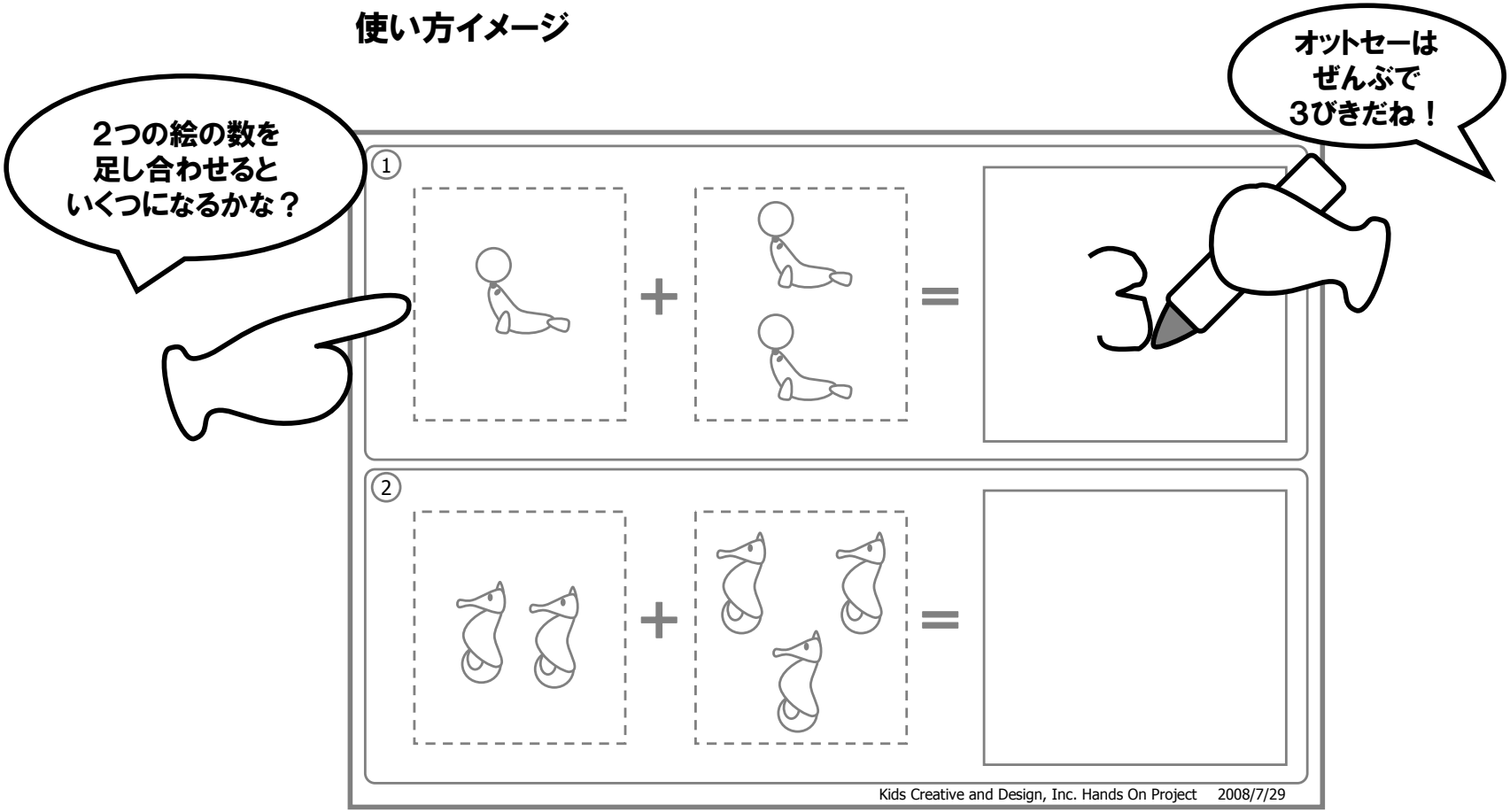

①

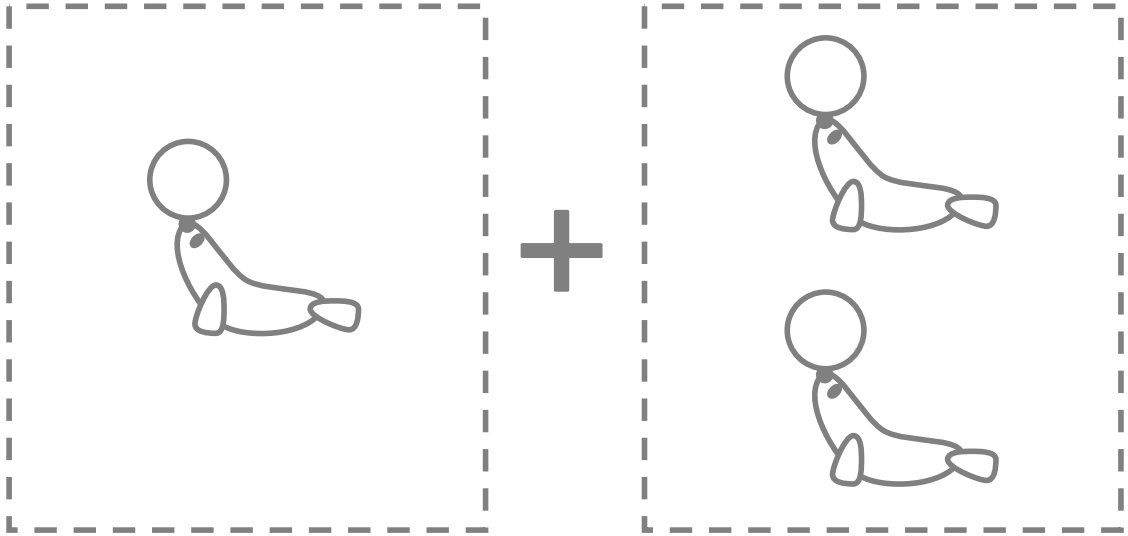

②

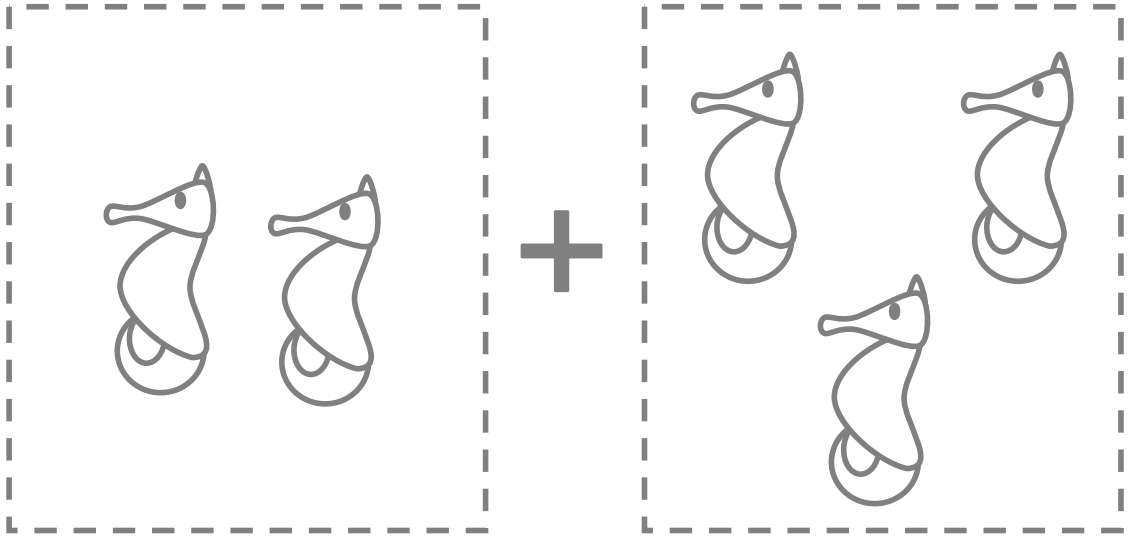

①

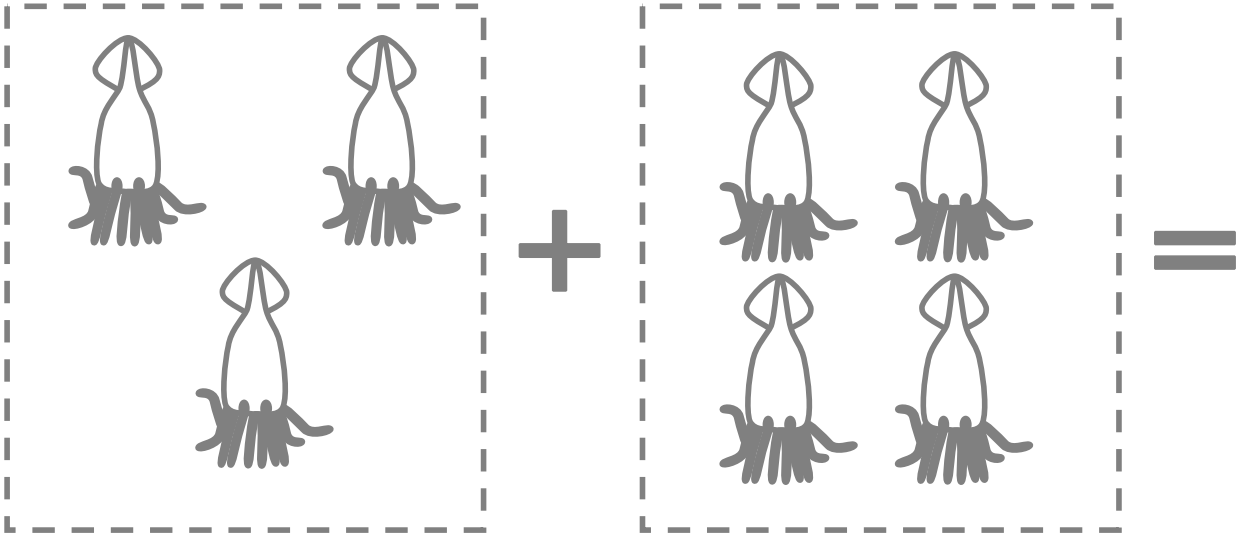

②

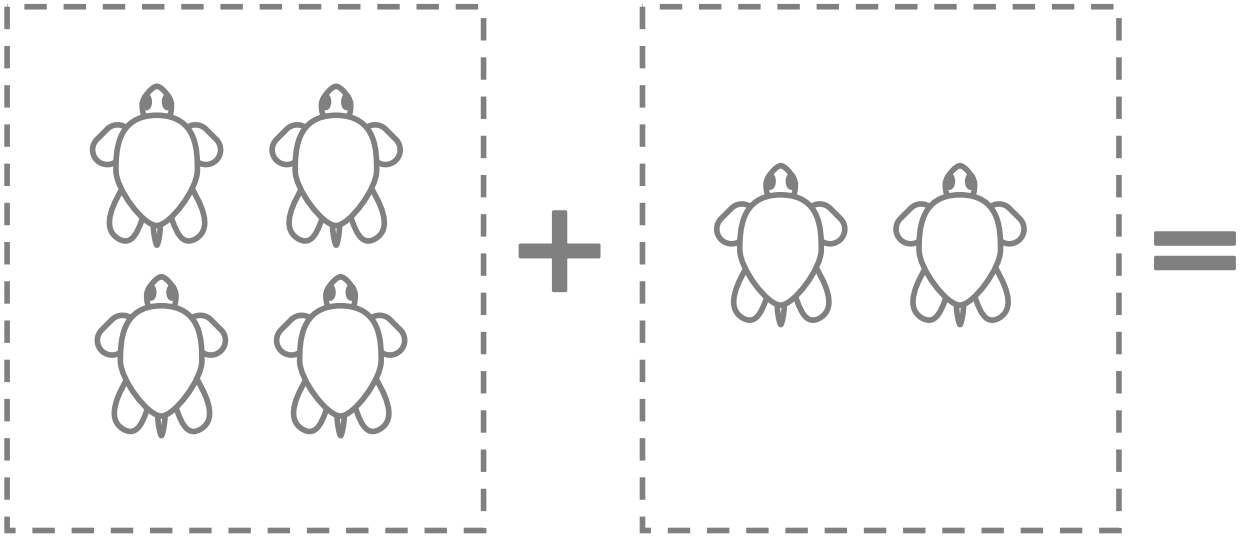

①

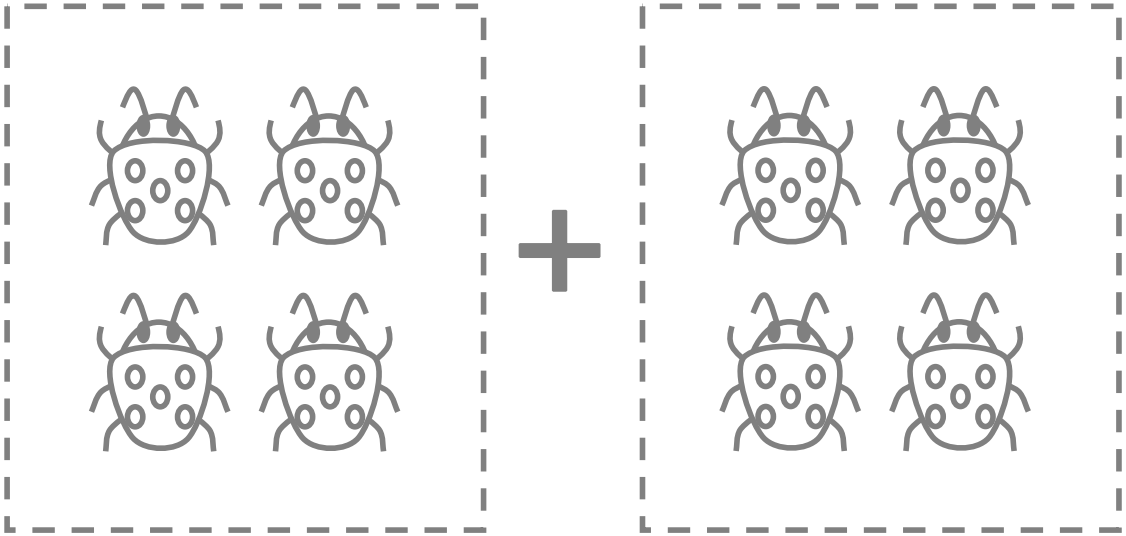

②

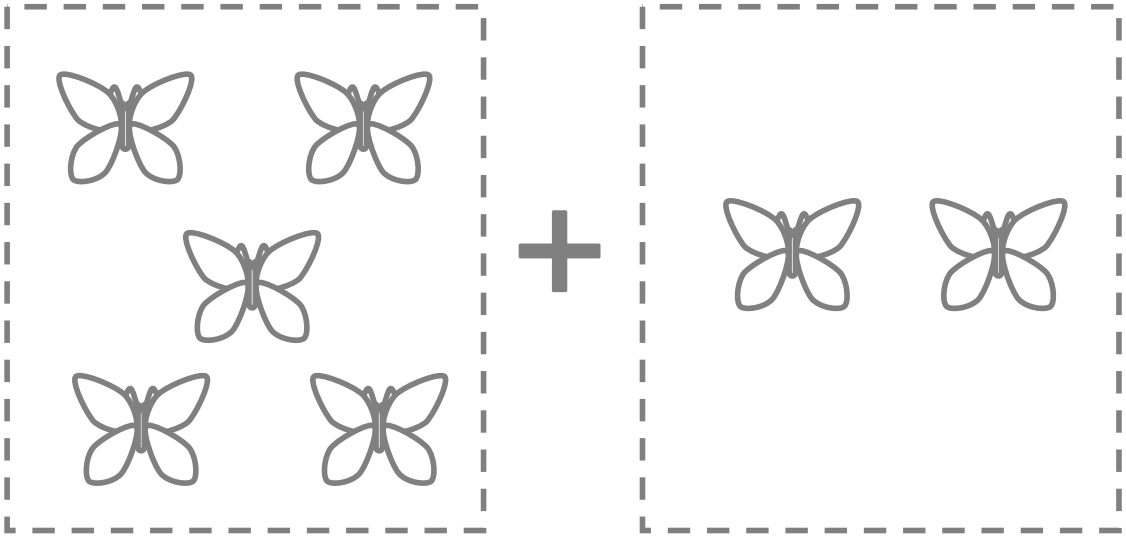

①

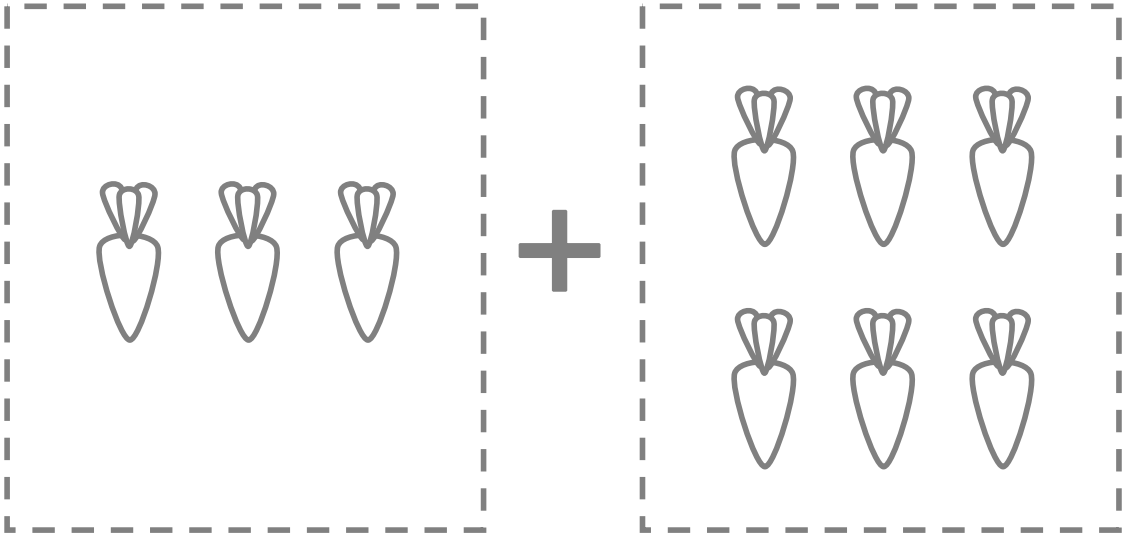

②

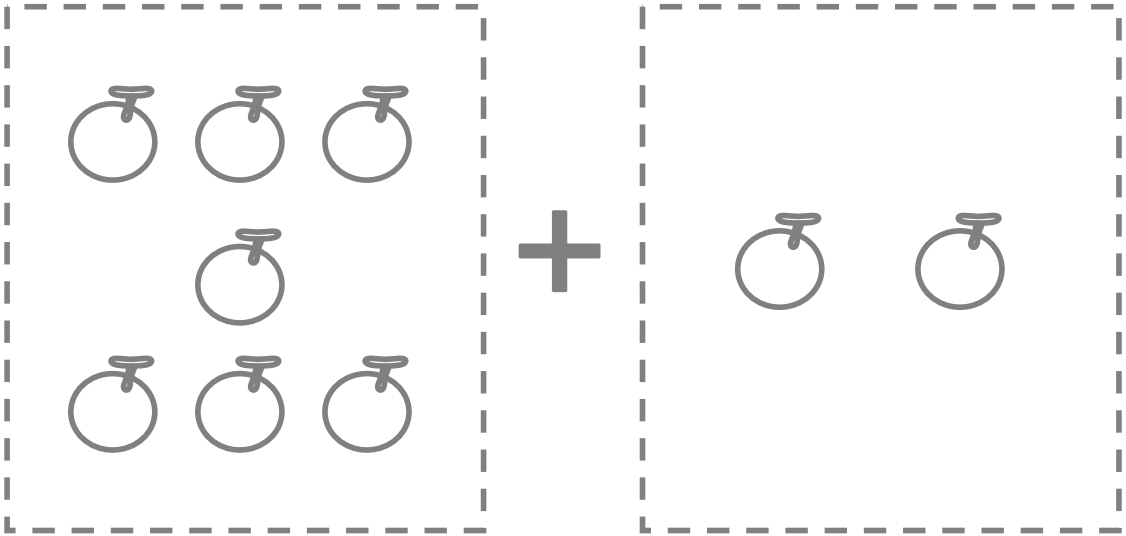

①

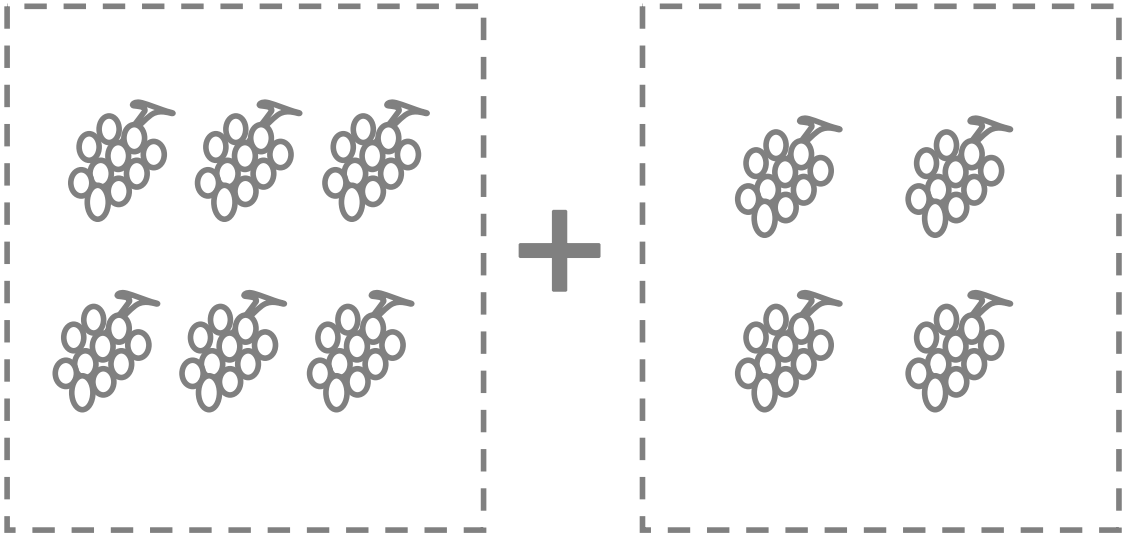

②

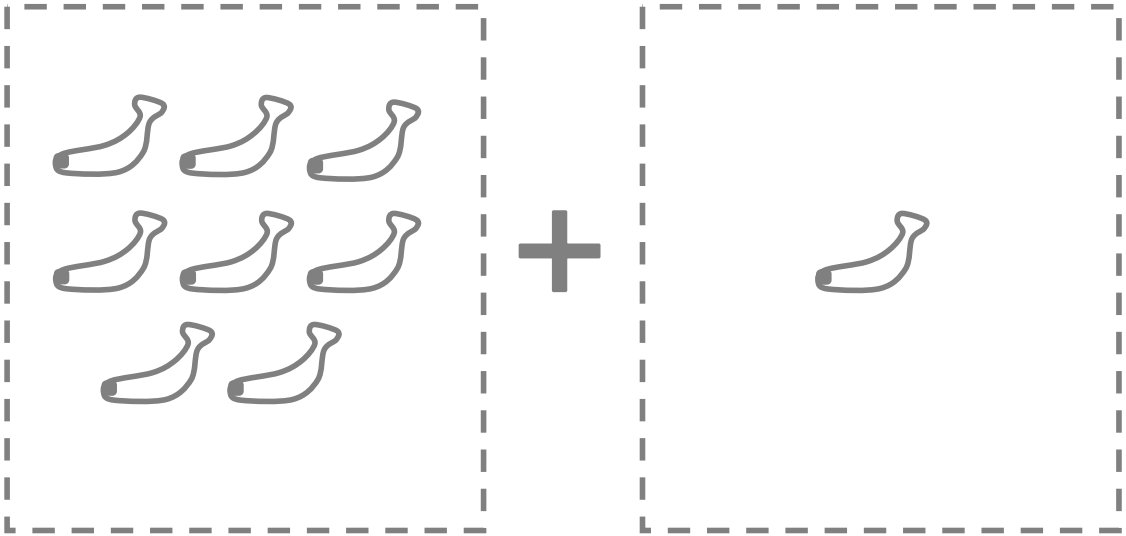

[あといくつ2]

使い方イメージ

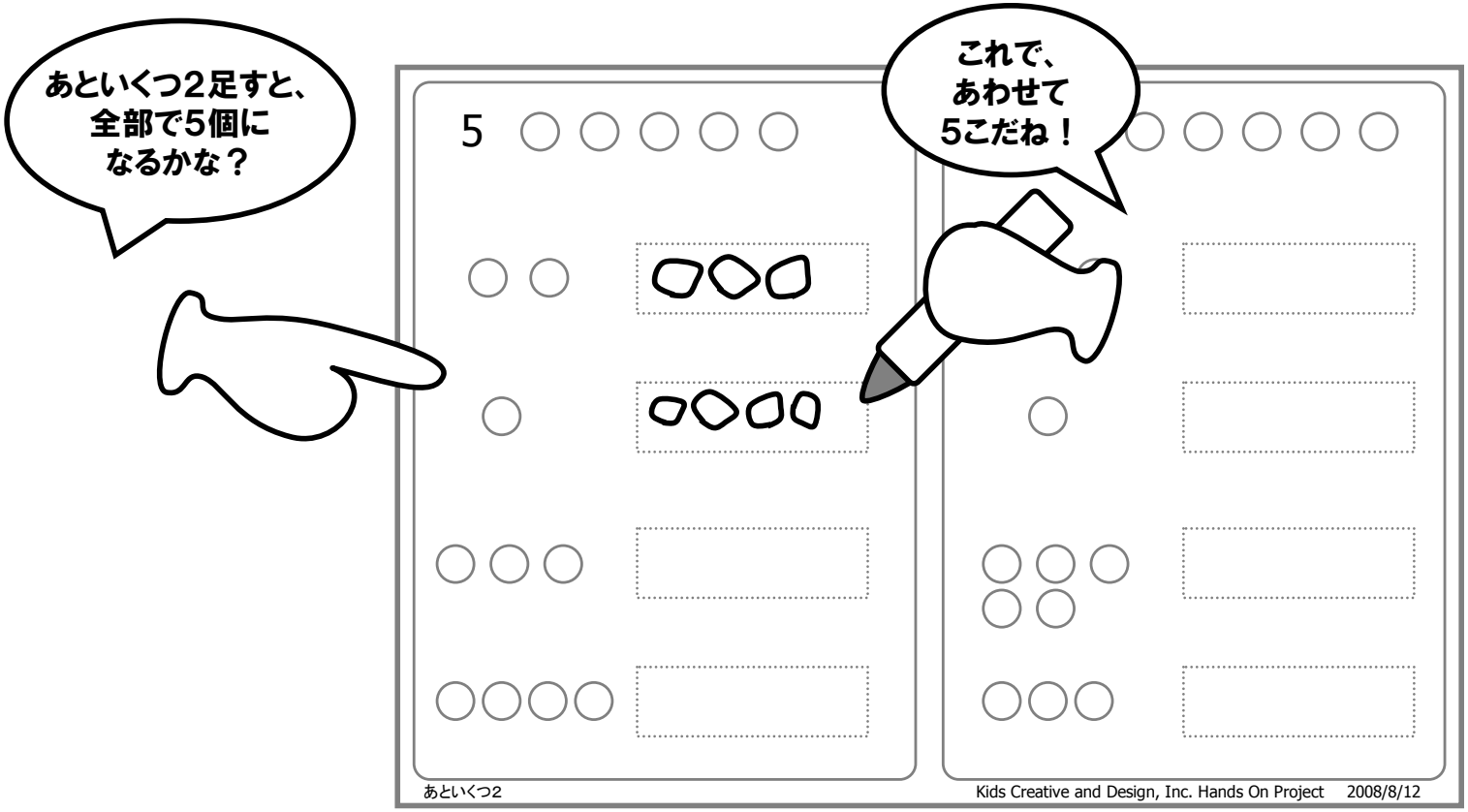

5

6

7 ○○○○○○○

○ ○

○○○○○

○ ○ ○

○○○○

8 ○○○○○○○○

○○○○○
○

○○○○○

○ ○ ○

○○○○

9 ○○○○○○○○○

○○○○○
○

○○○○○

○○○○○
○○

○○○○

10 ○○○○○
○○○○○

○○○○○

○○○○

○○○○○
○○

○○○○○
○

11

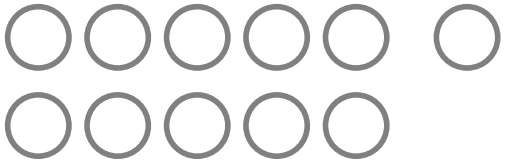

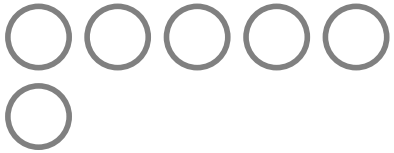

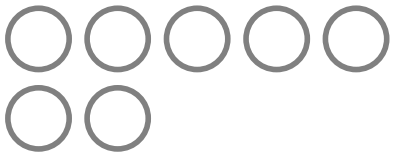

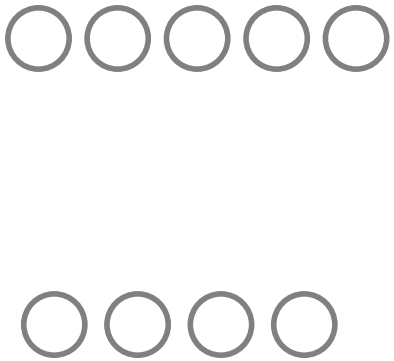

12

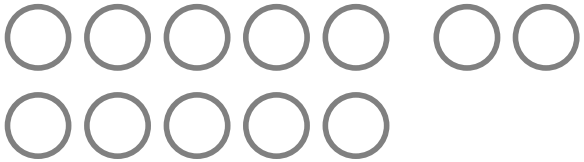

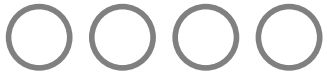

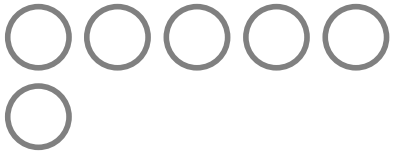

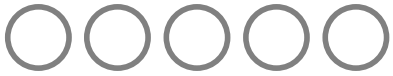

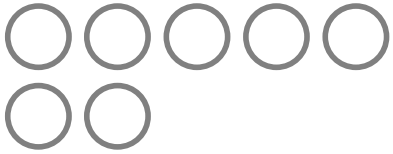

13

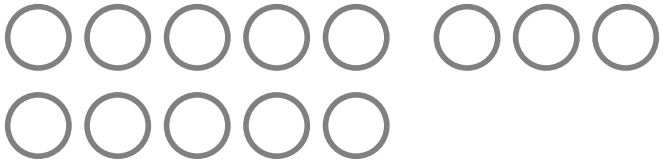

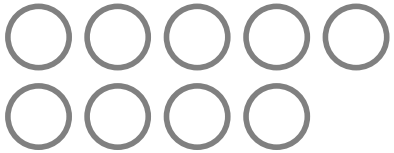

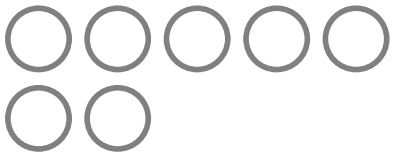

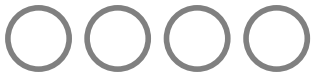

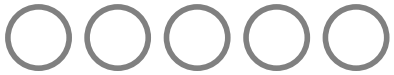

14

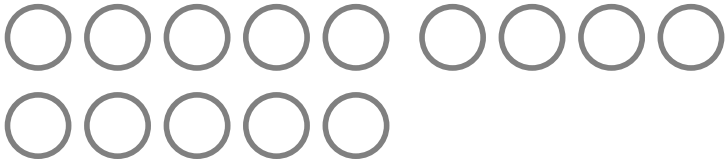

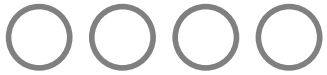

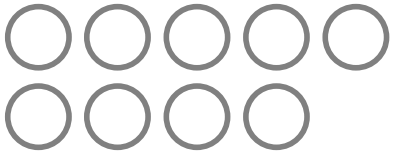

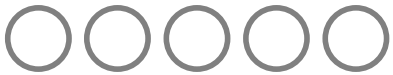

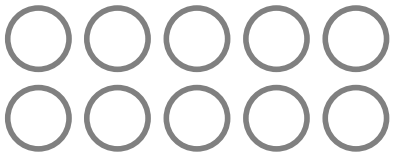

15

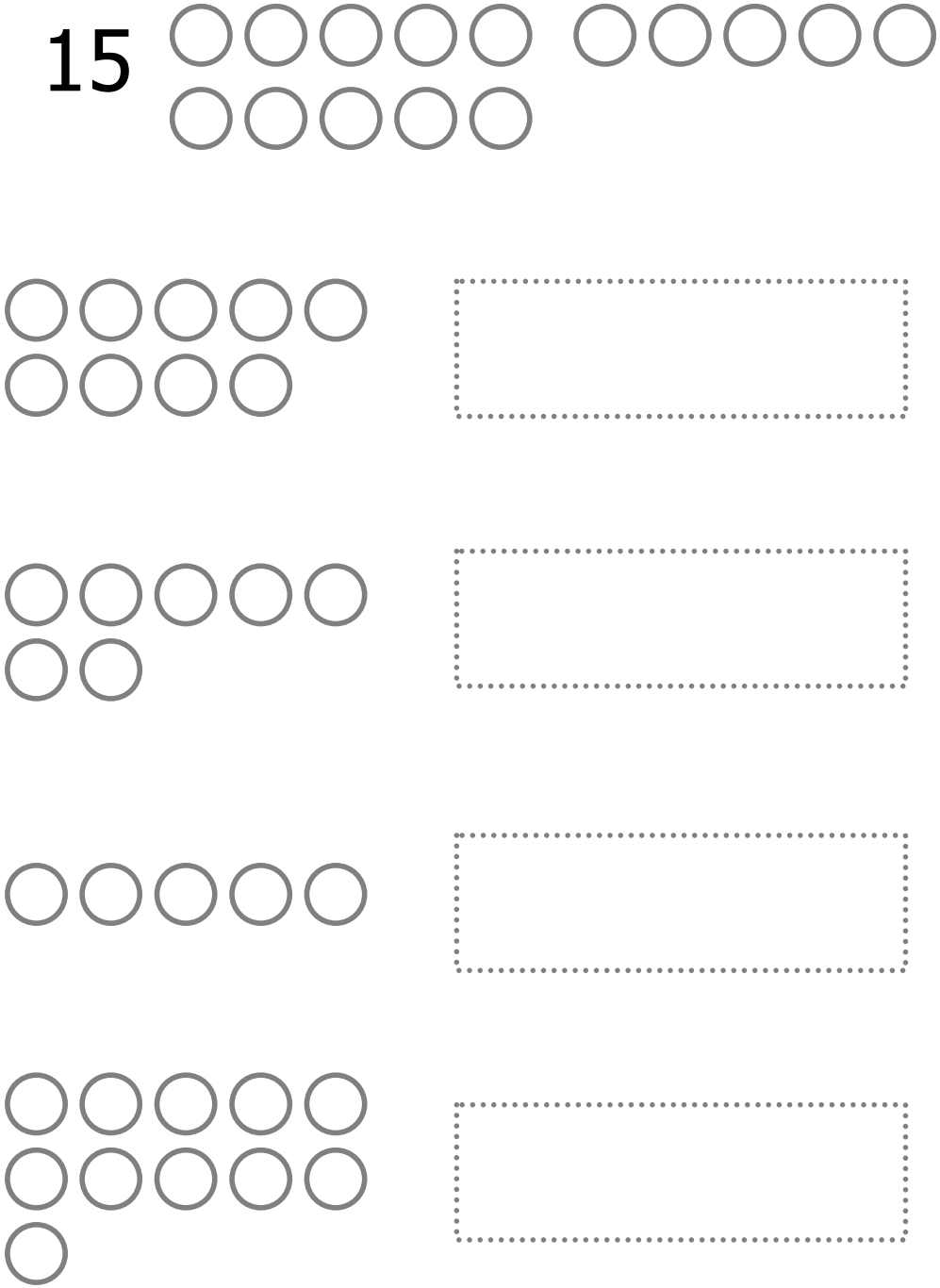

16

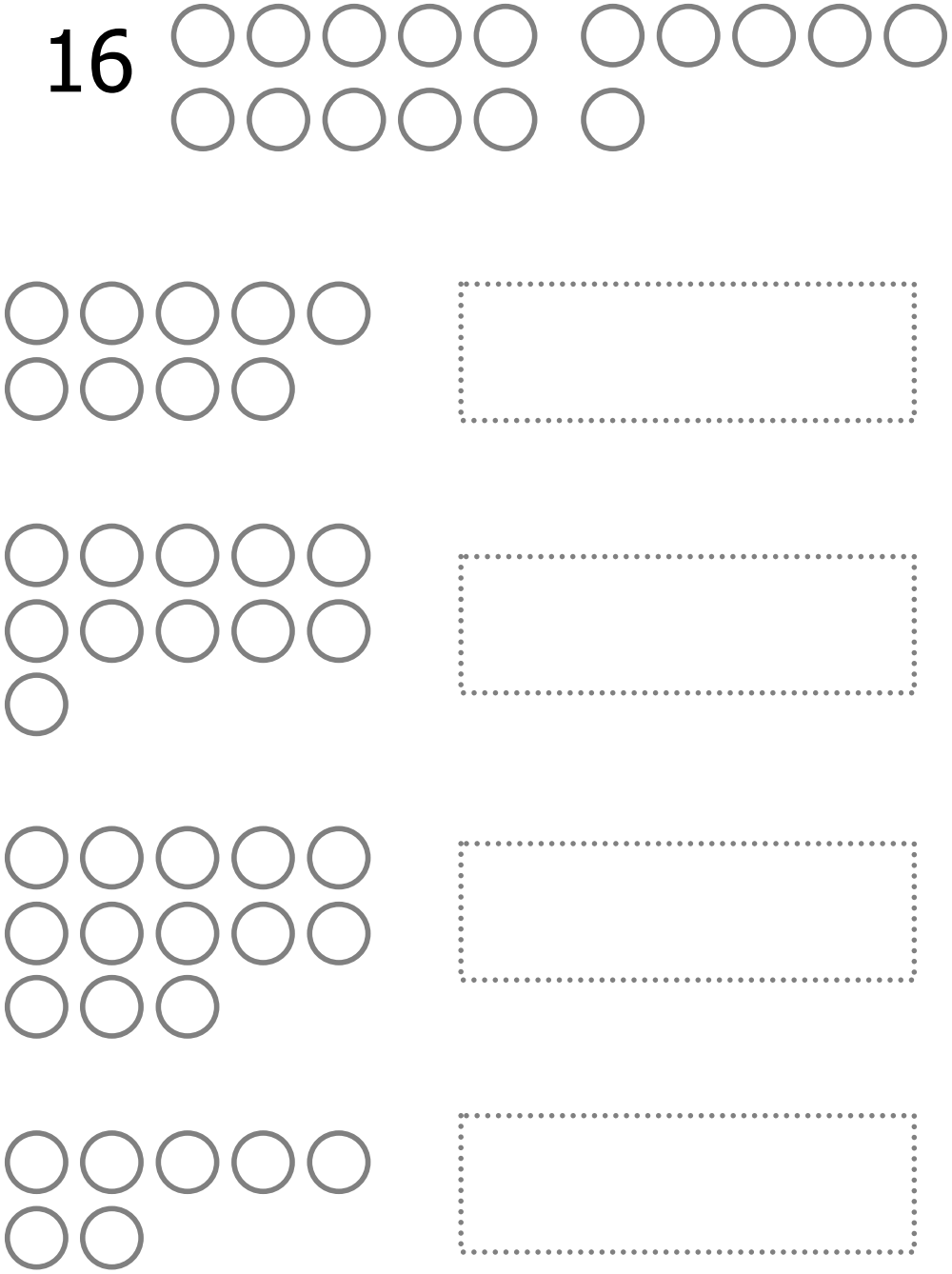

17

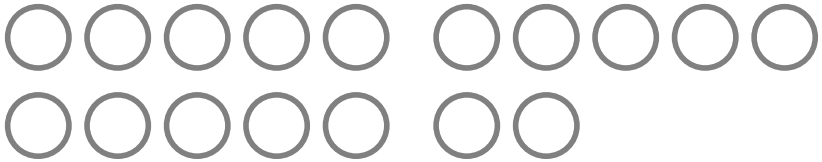

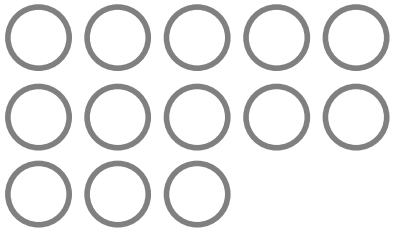

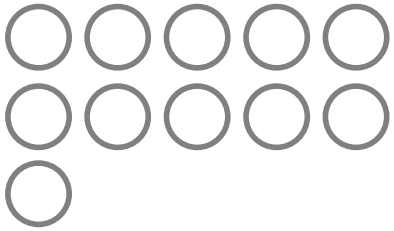

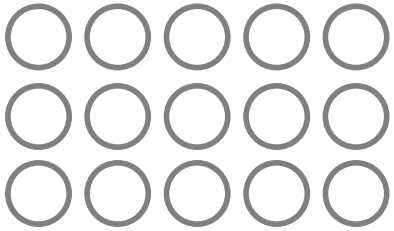

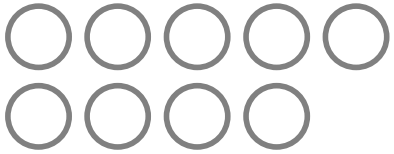

18

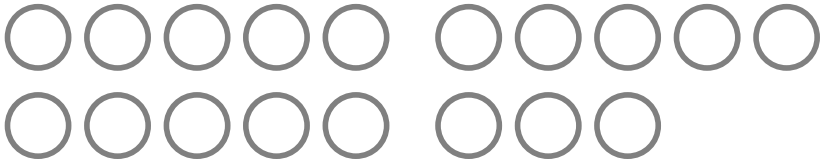

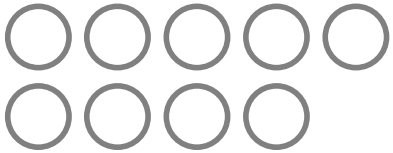

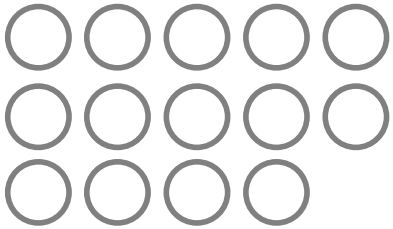

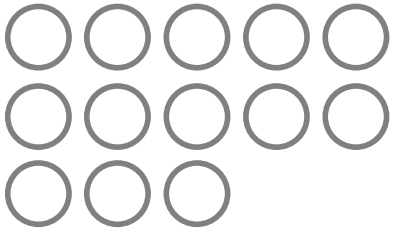

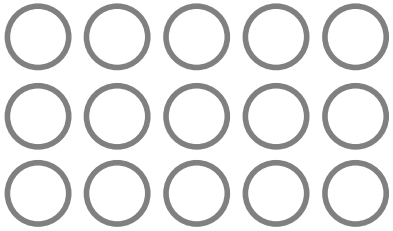

19

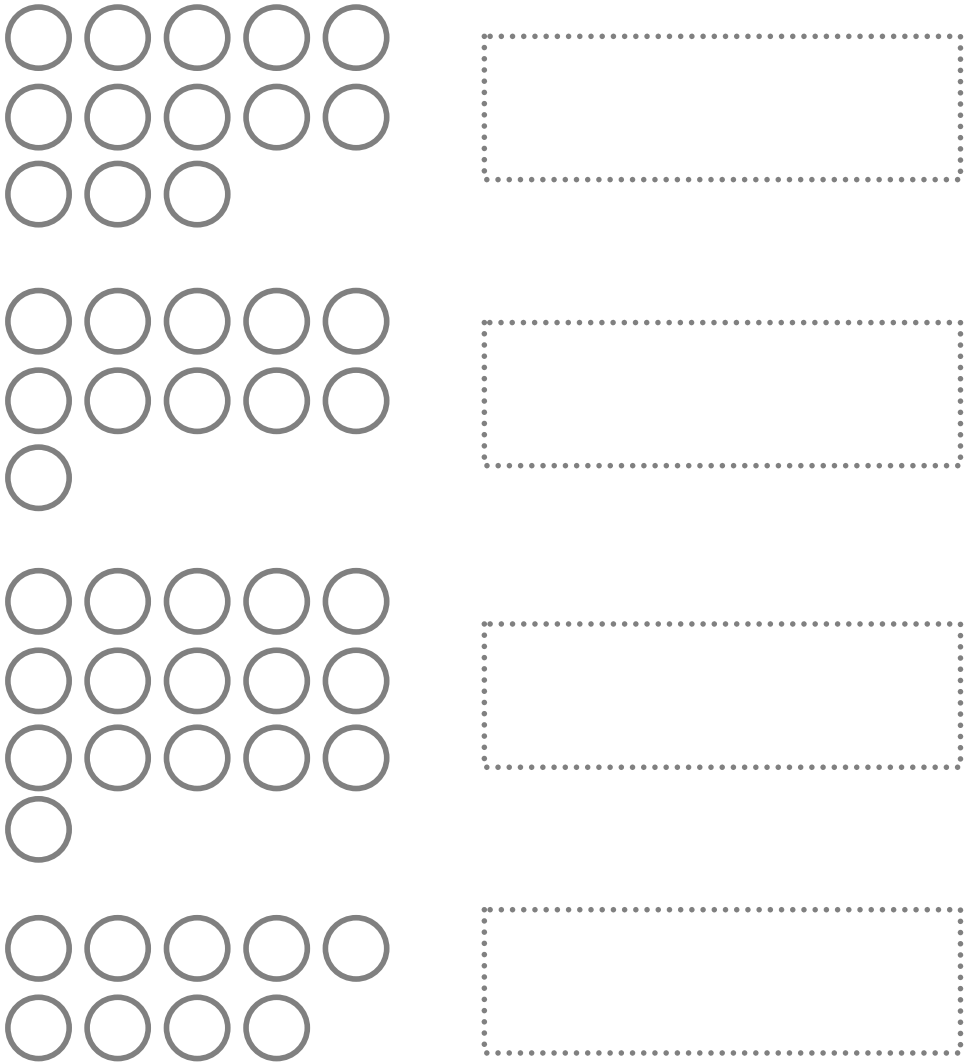

20

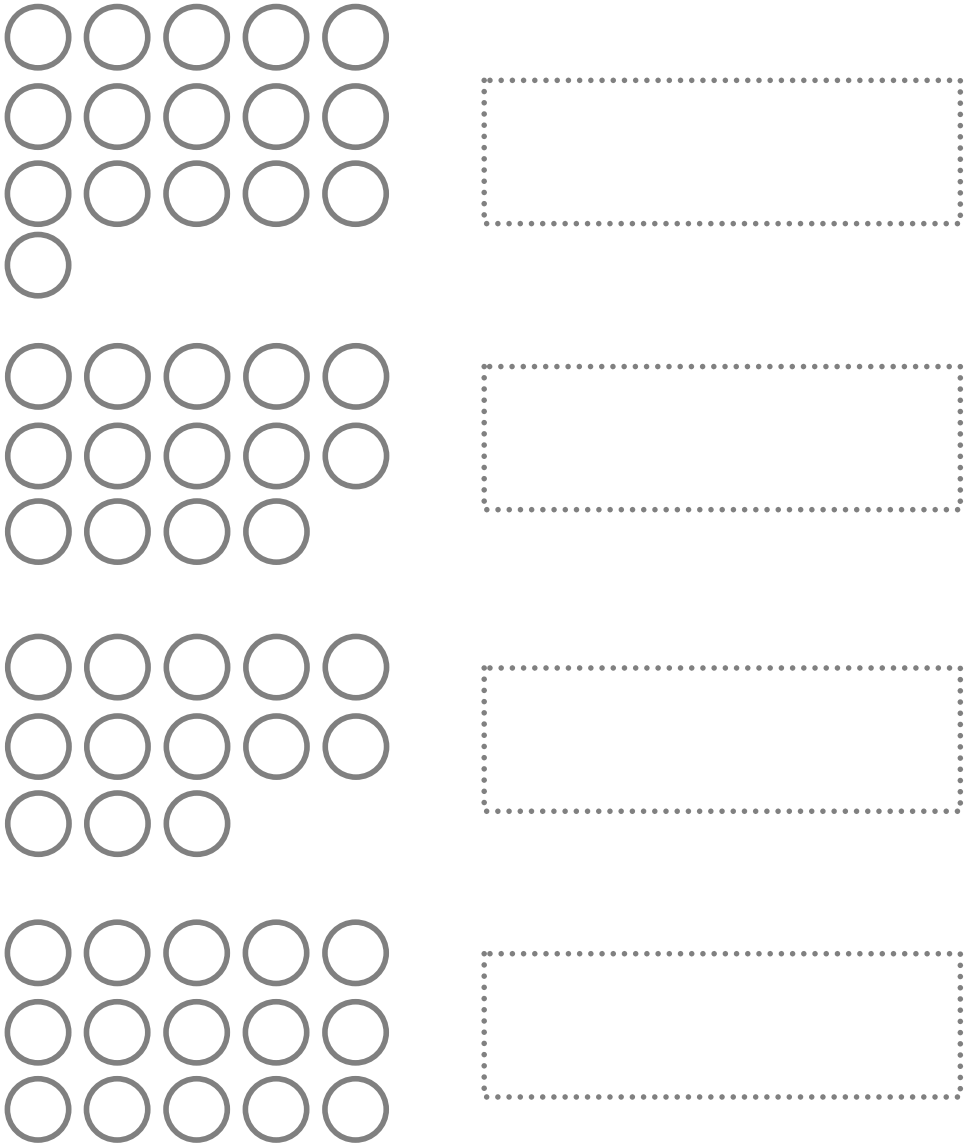

[たしたらいくつ2]

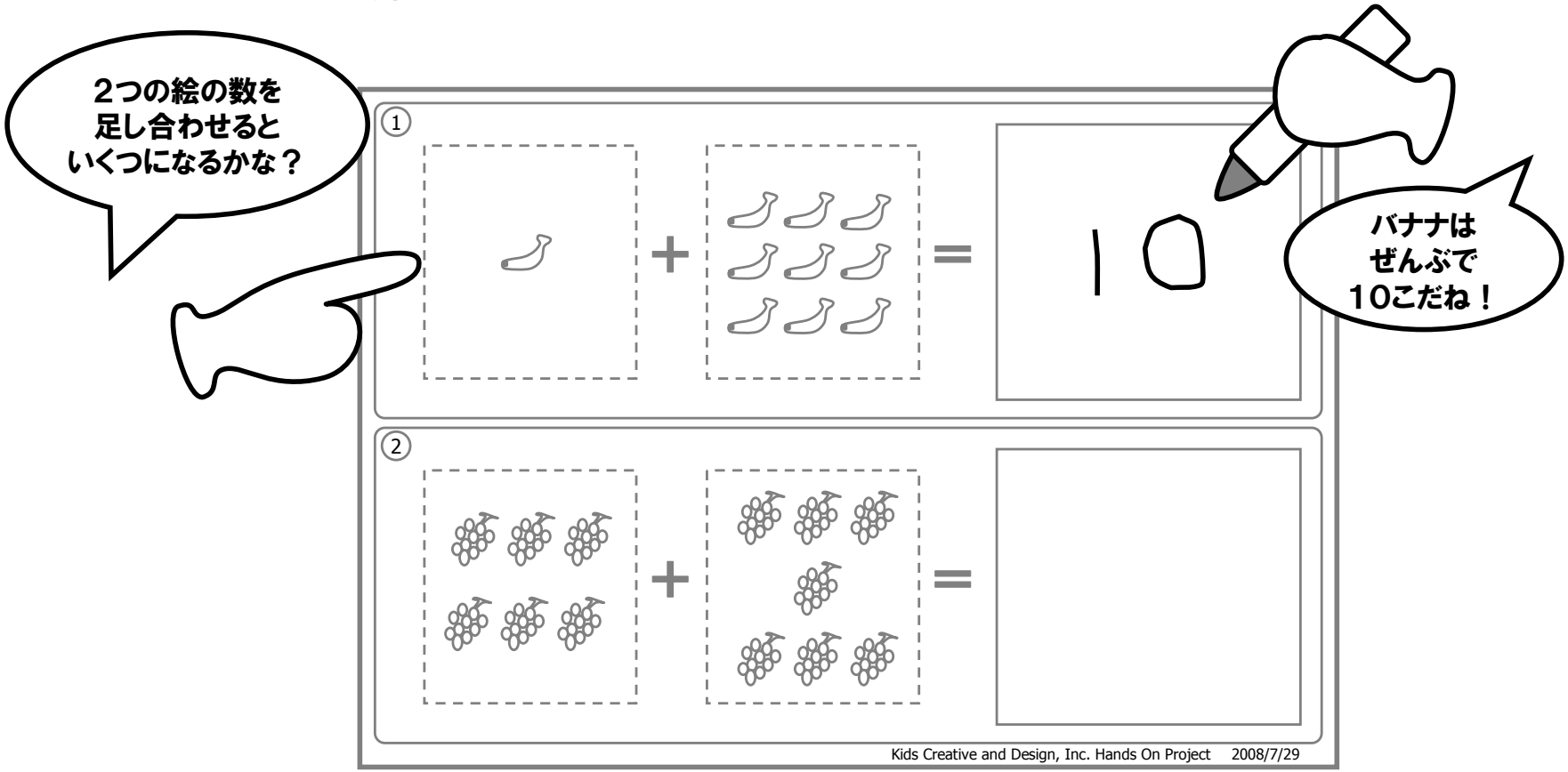

使い方イメージ

①

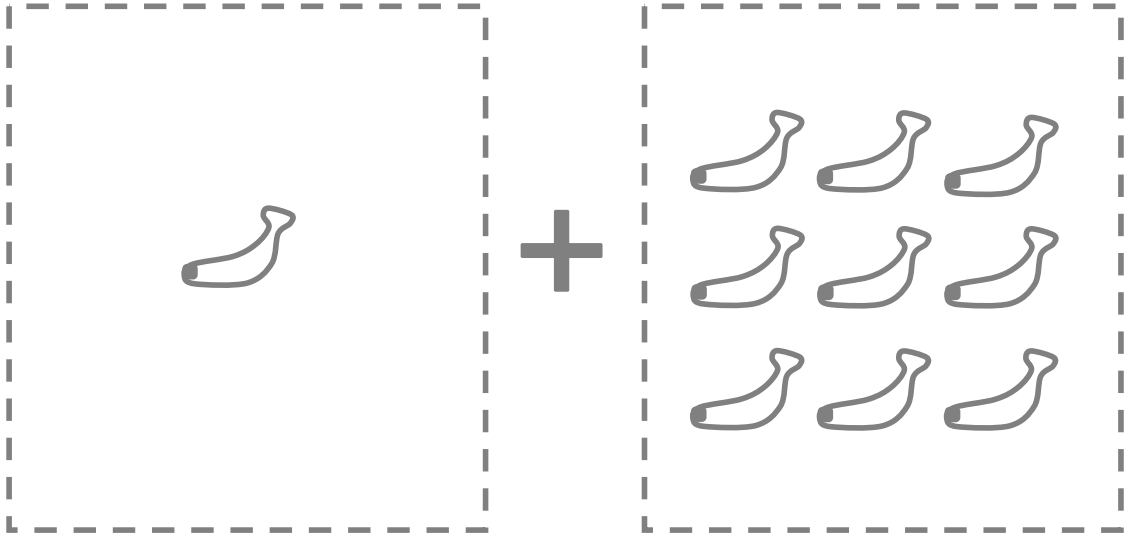

②

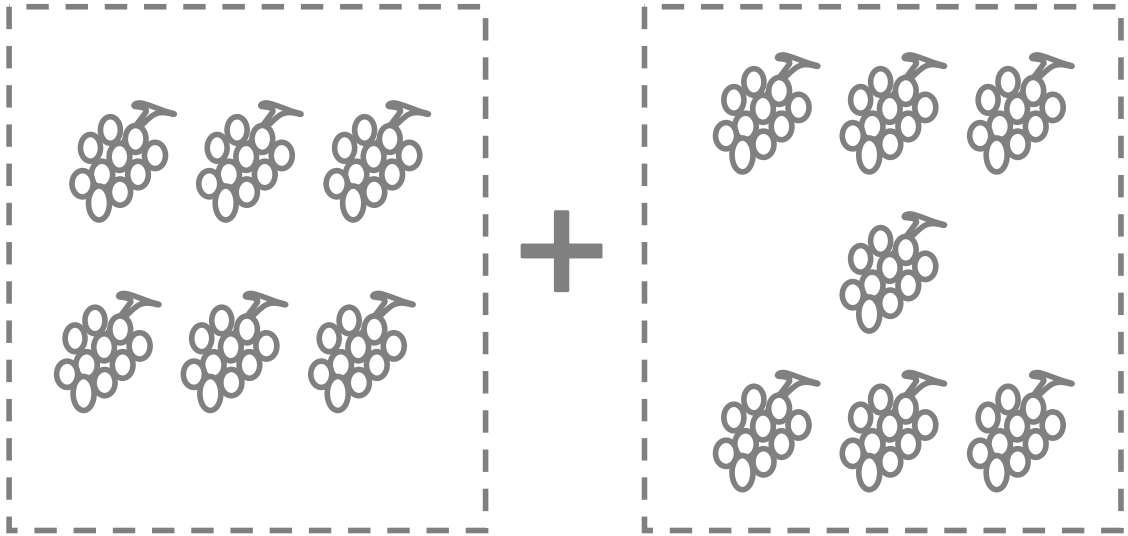

①

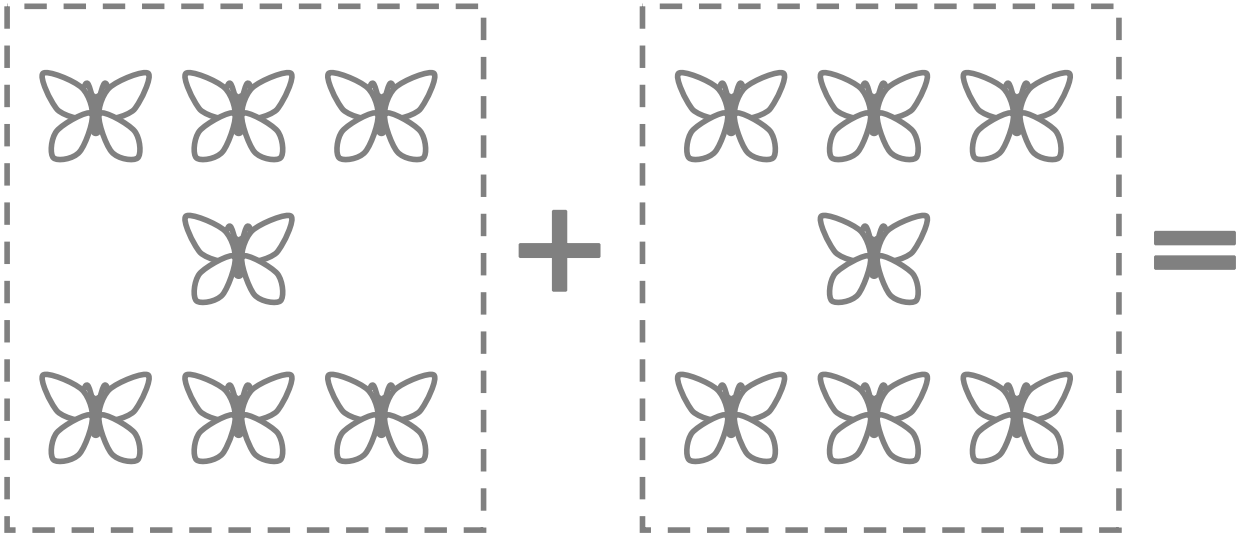

②

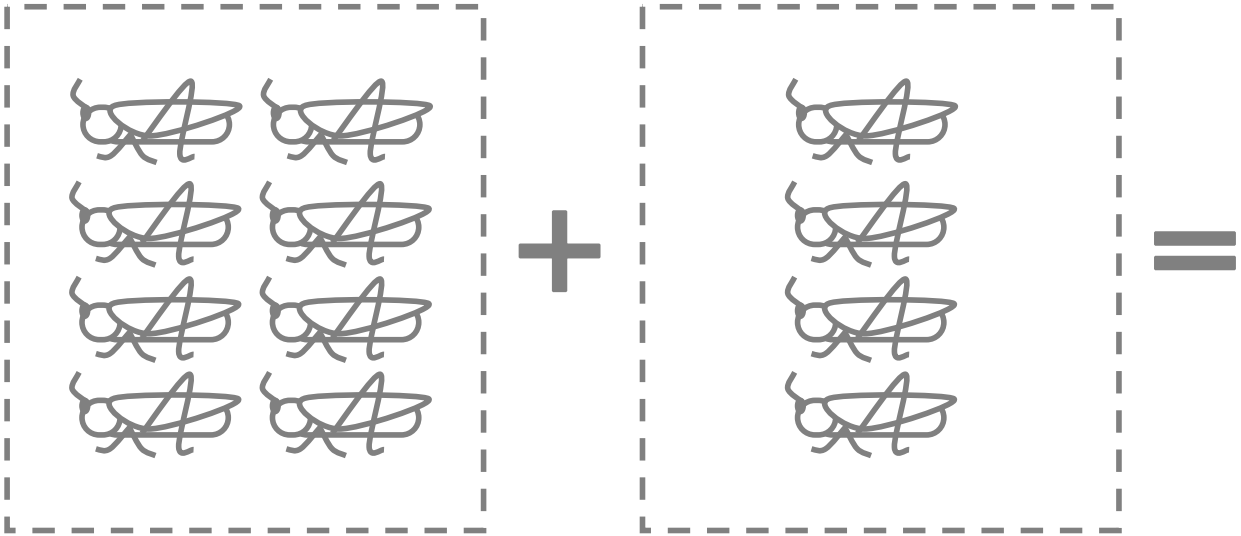

①

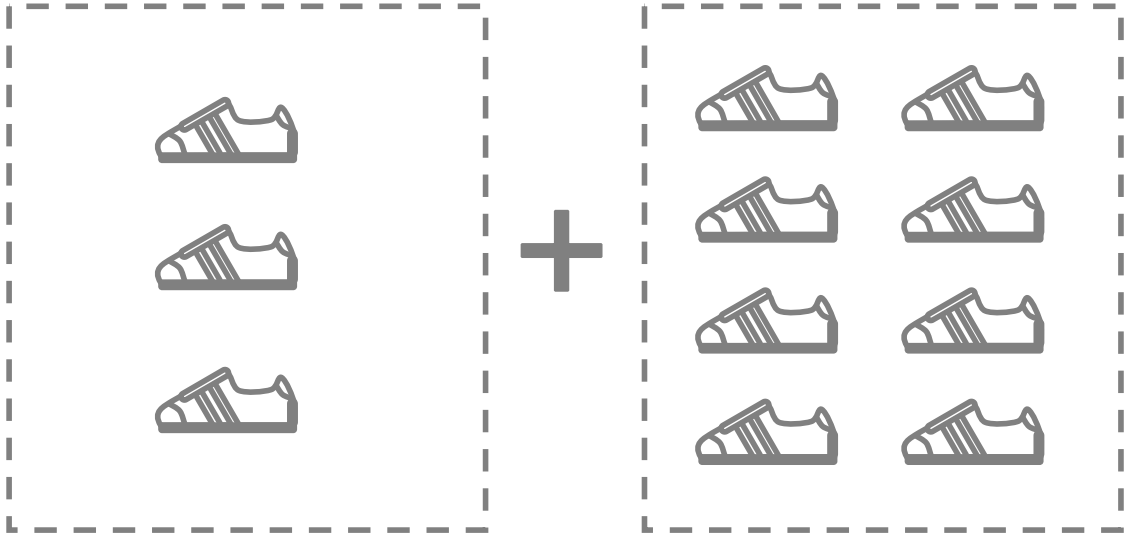

②

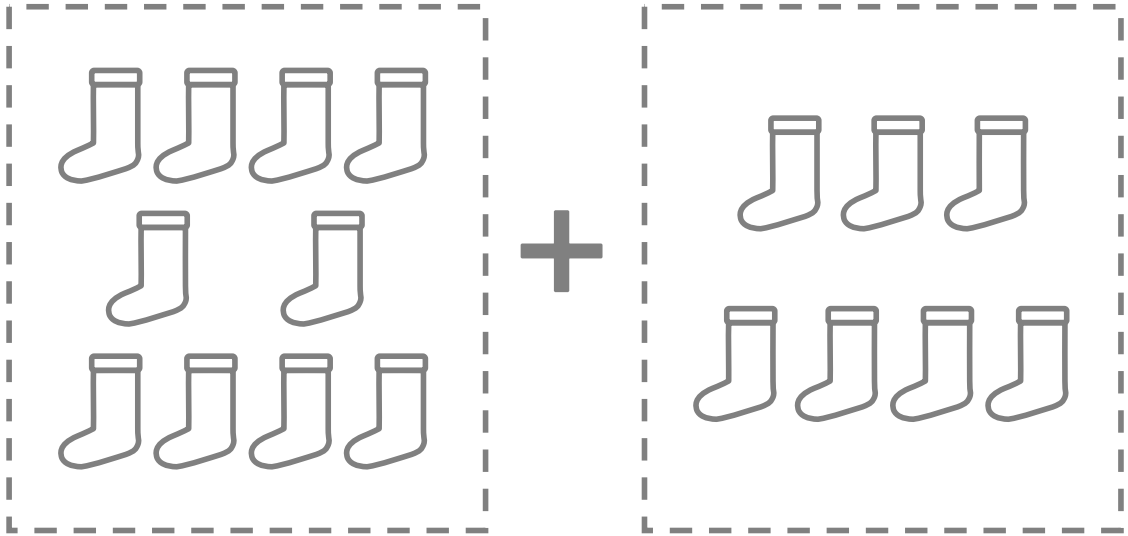

①

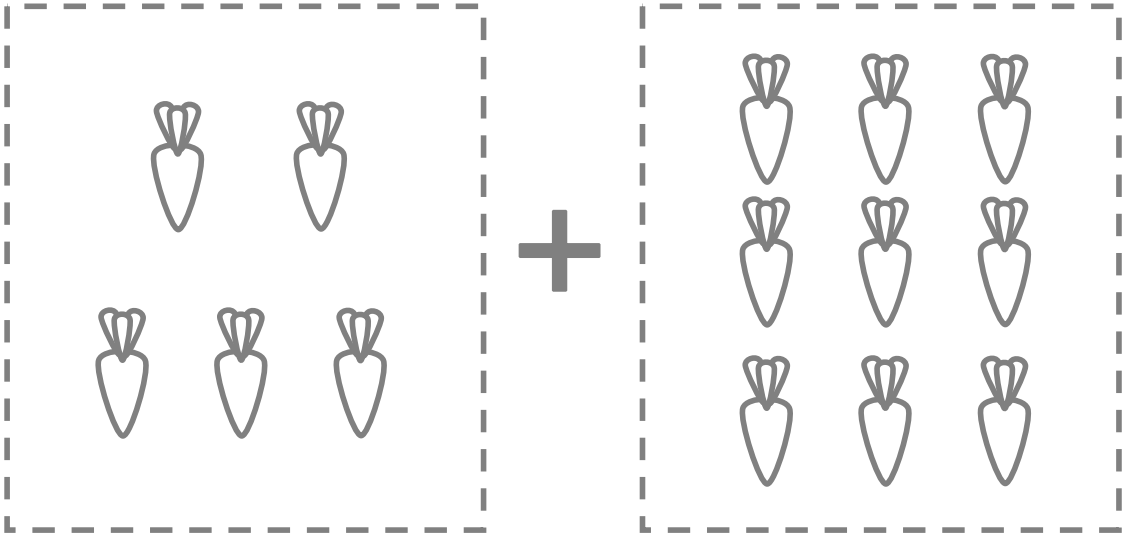

②

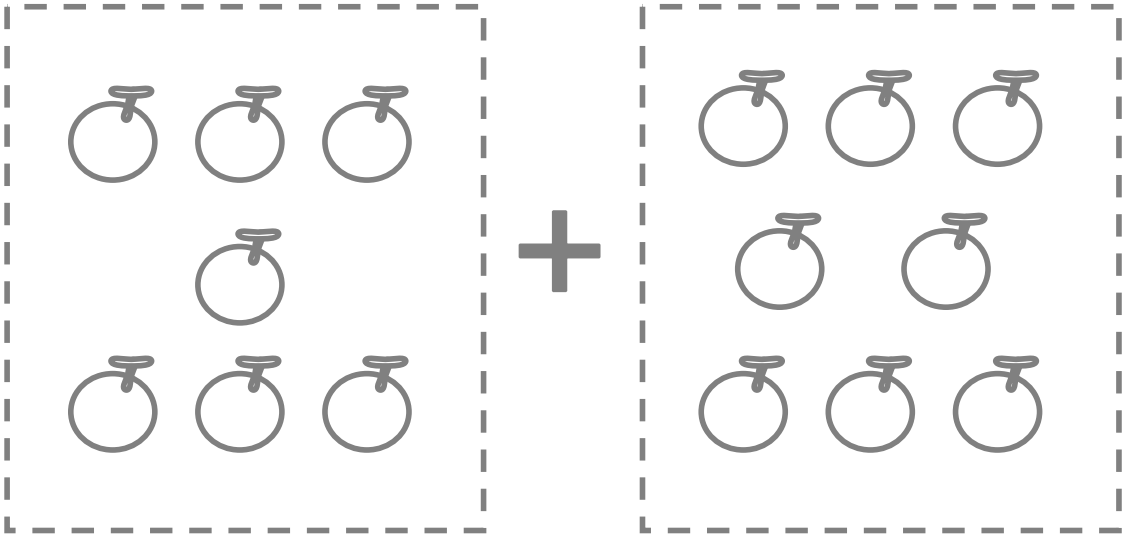

①

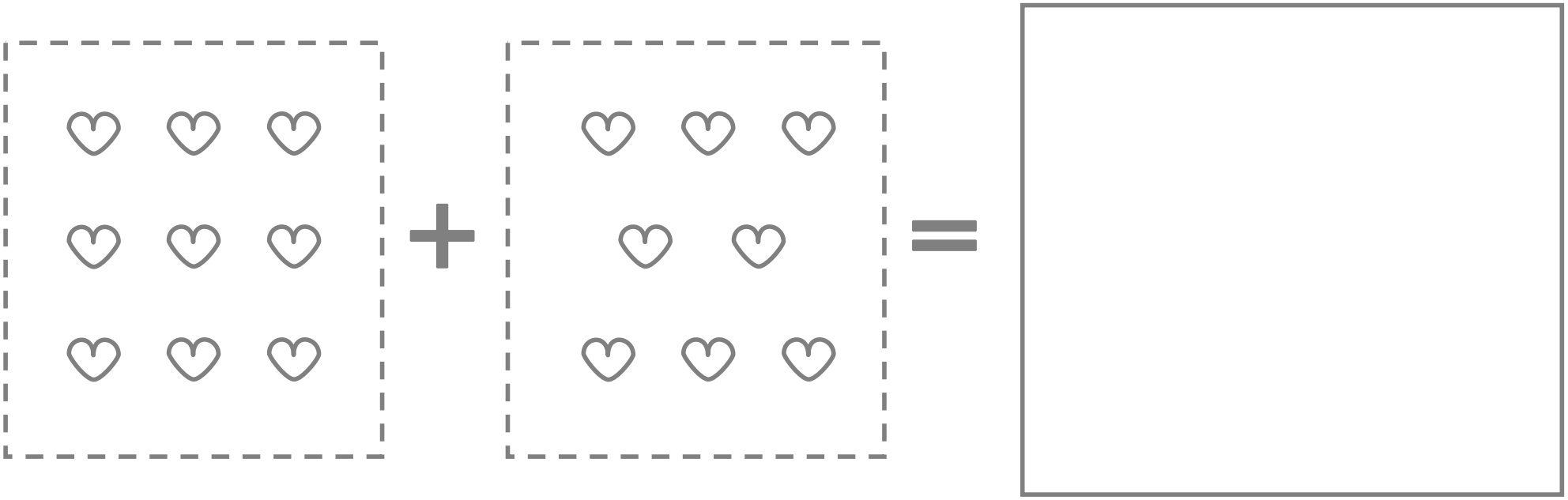

②

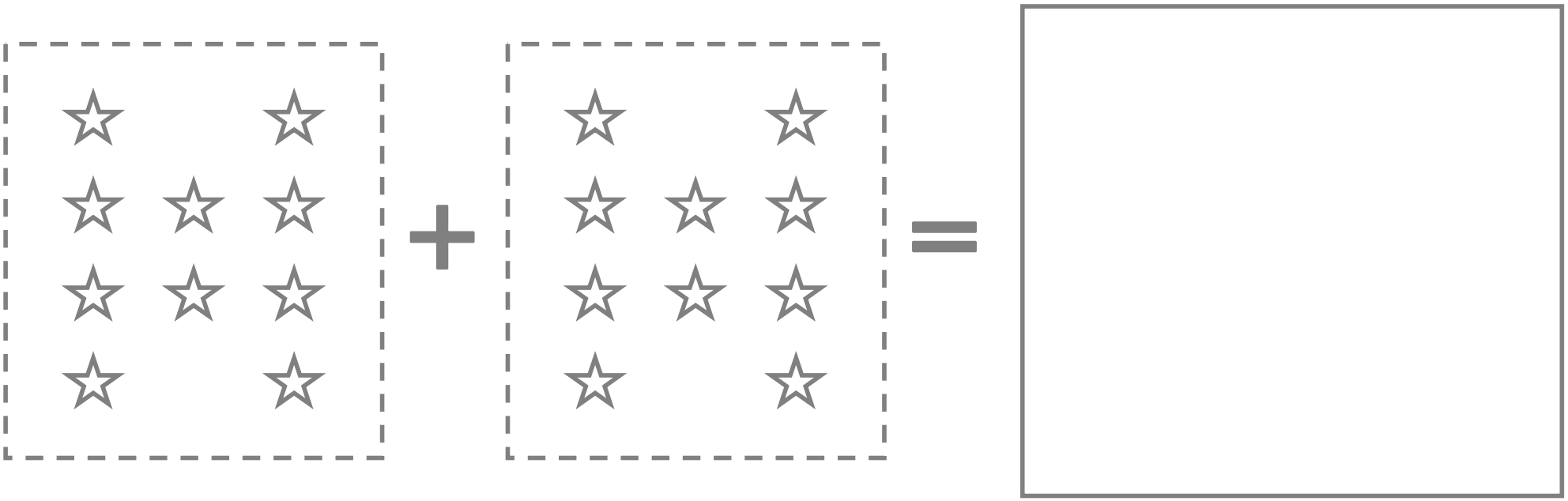

[はこのなかみはいくつ1]

使い方イメージ

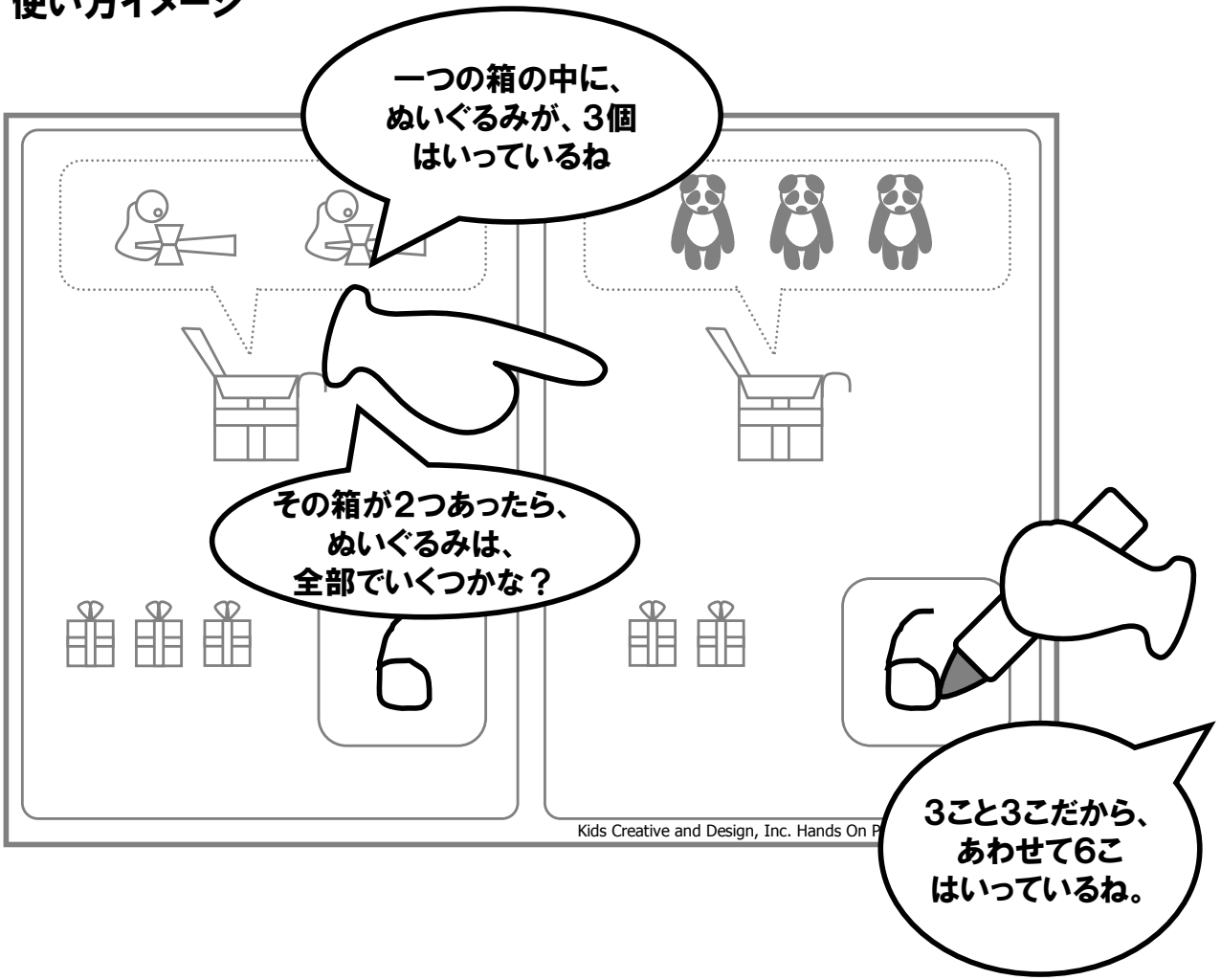

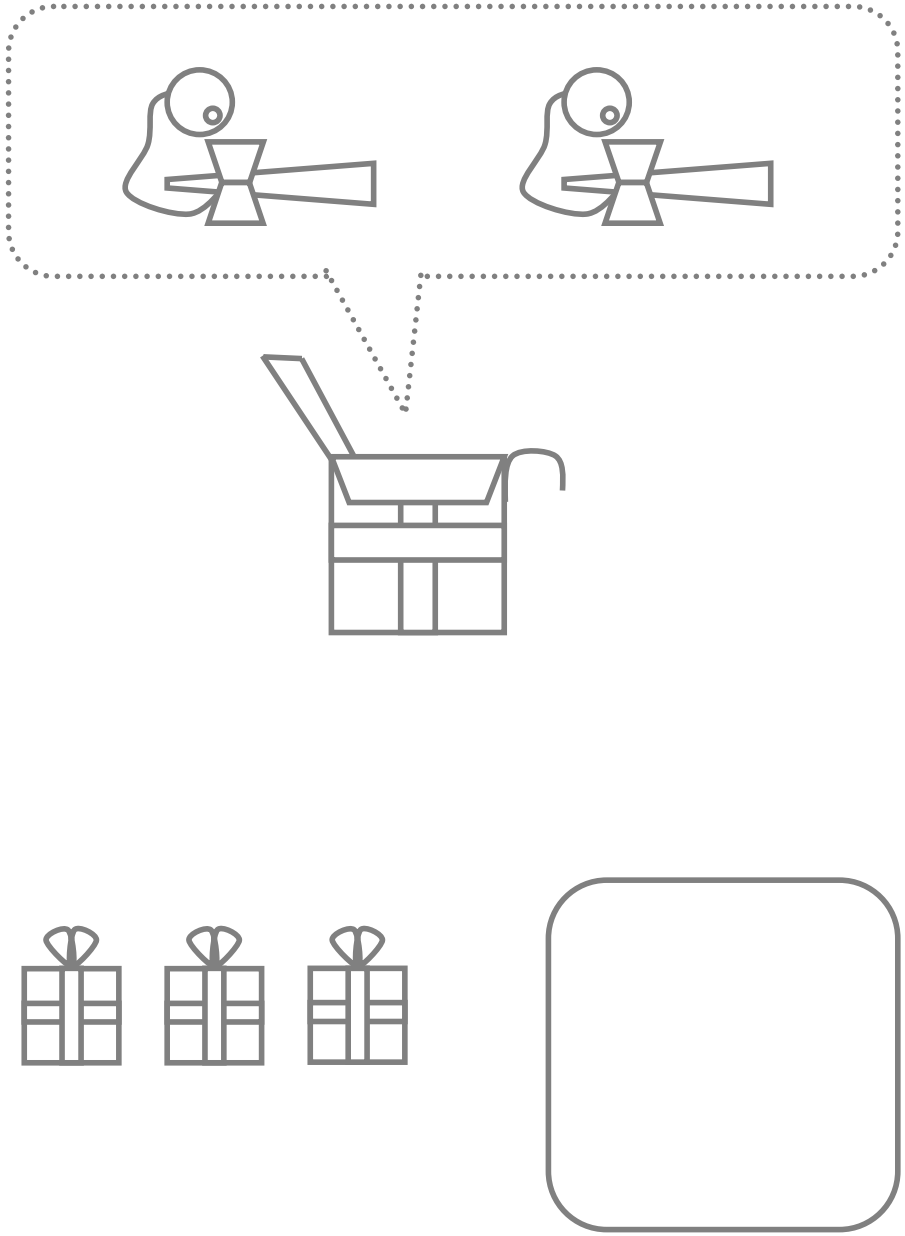

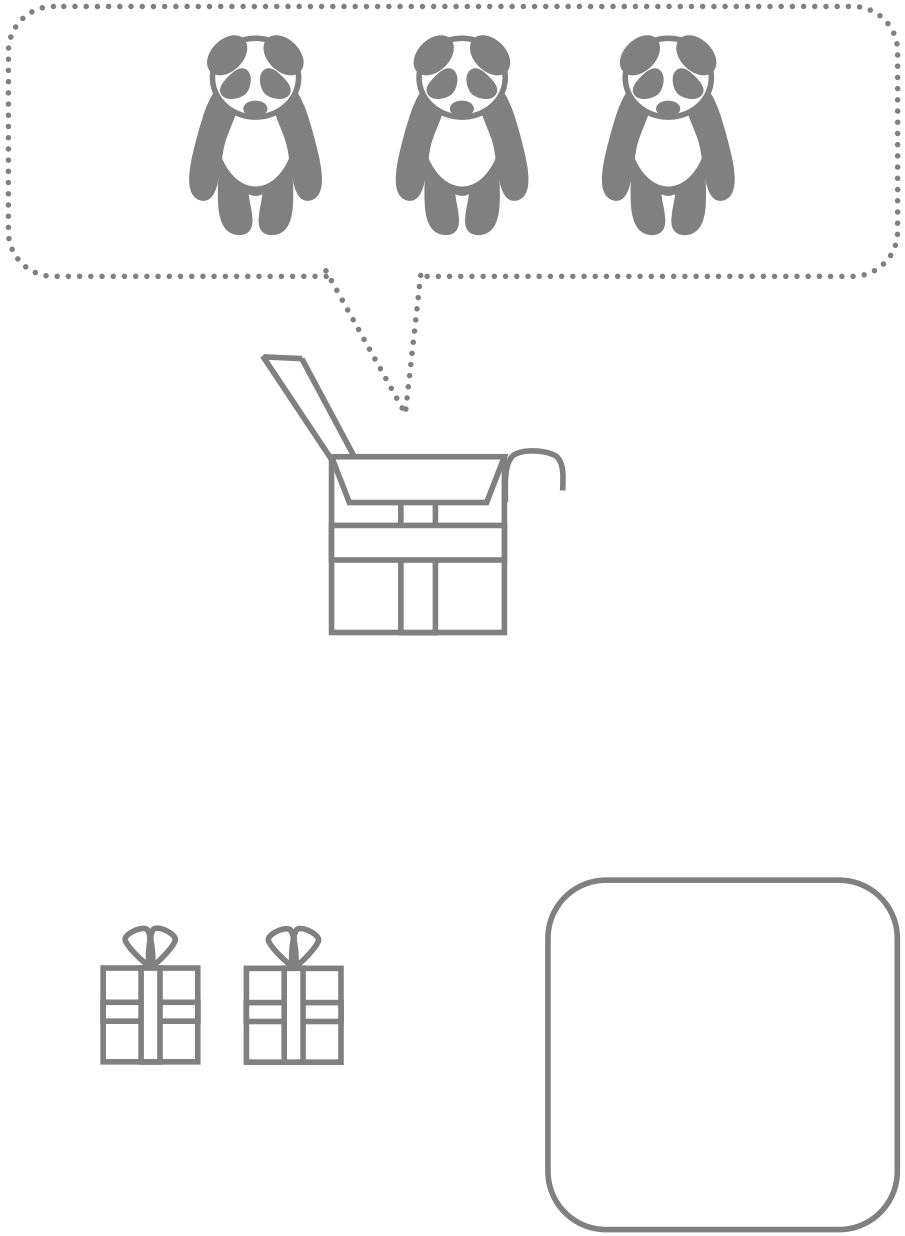

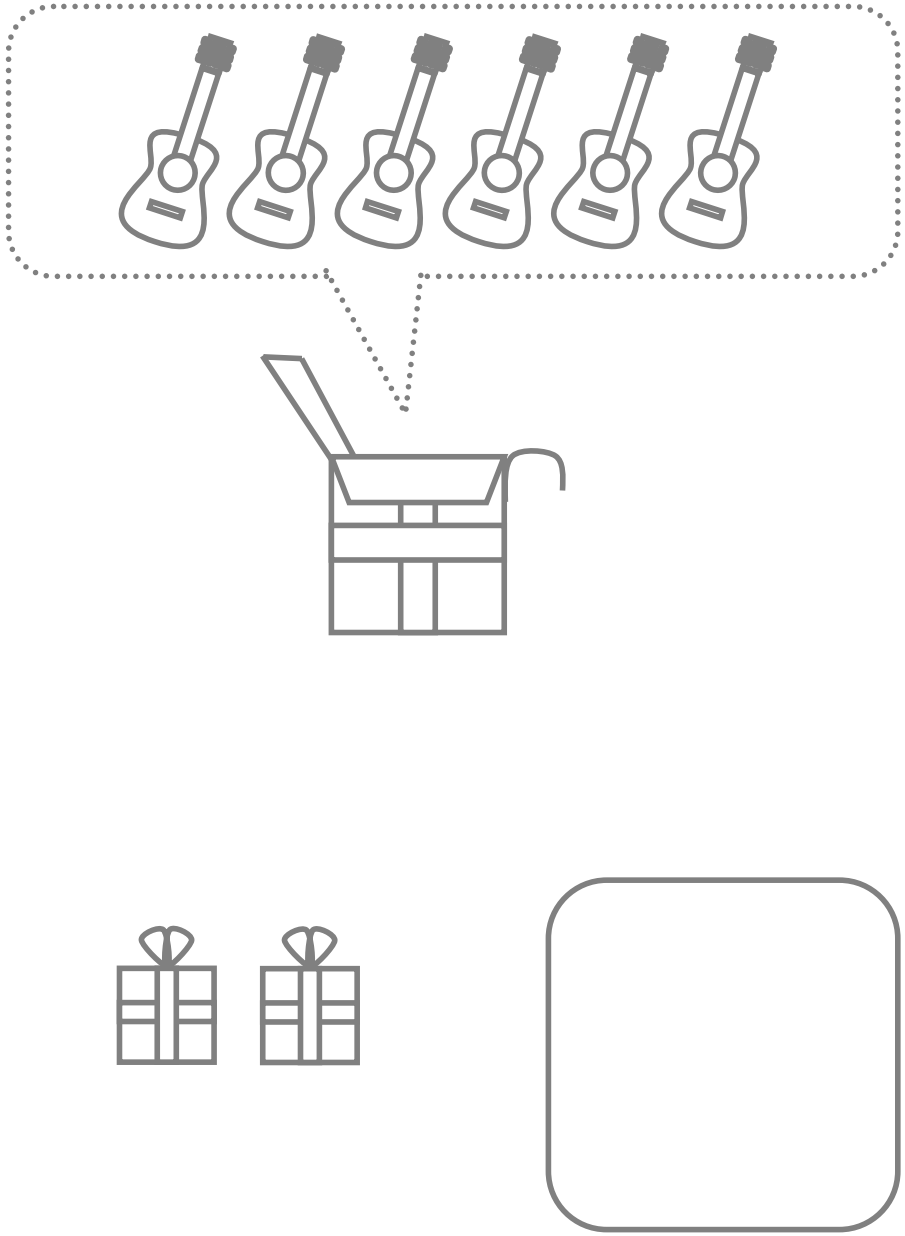

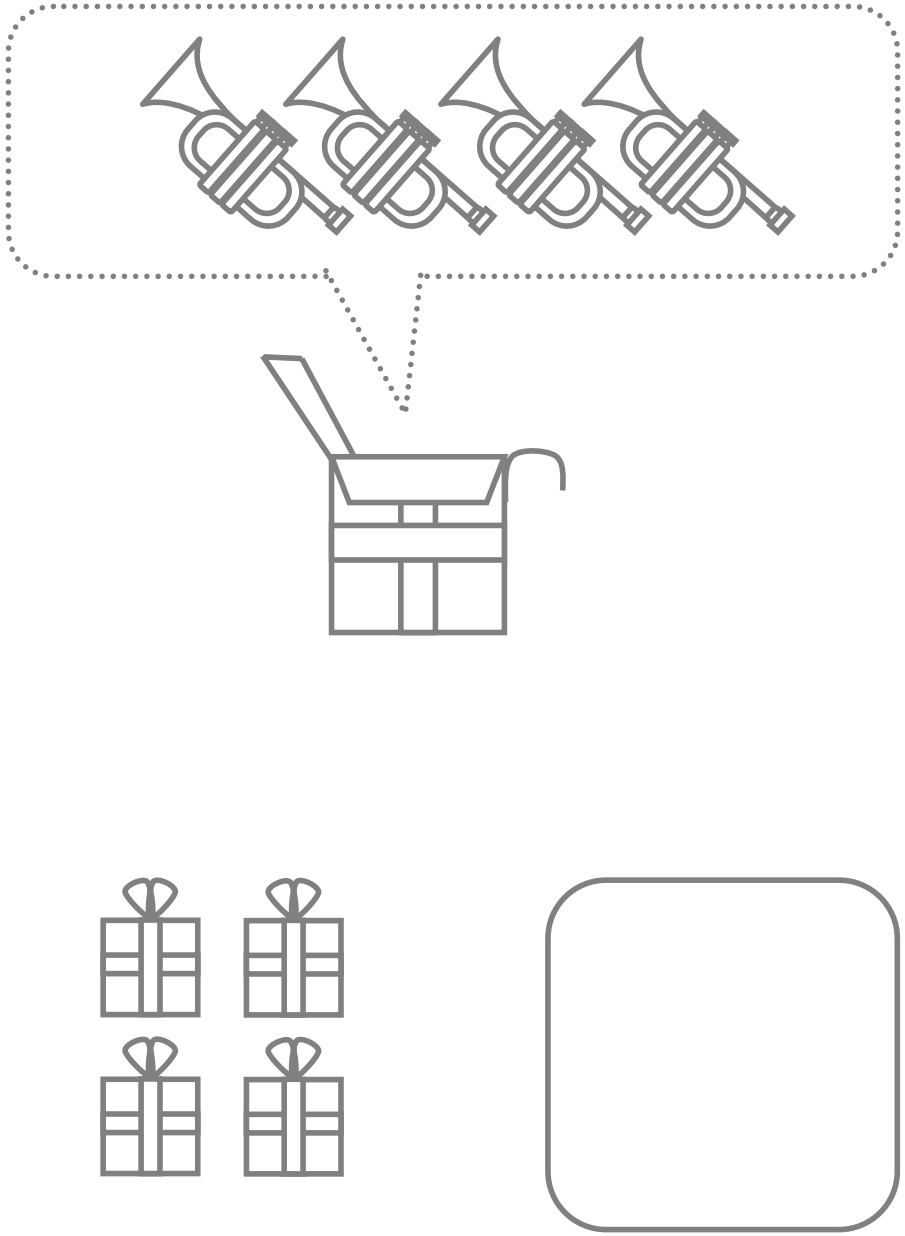

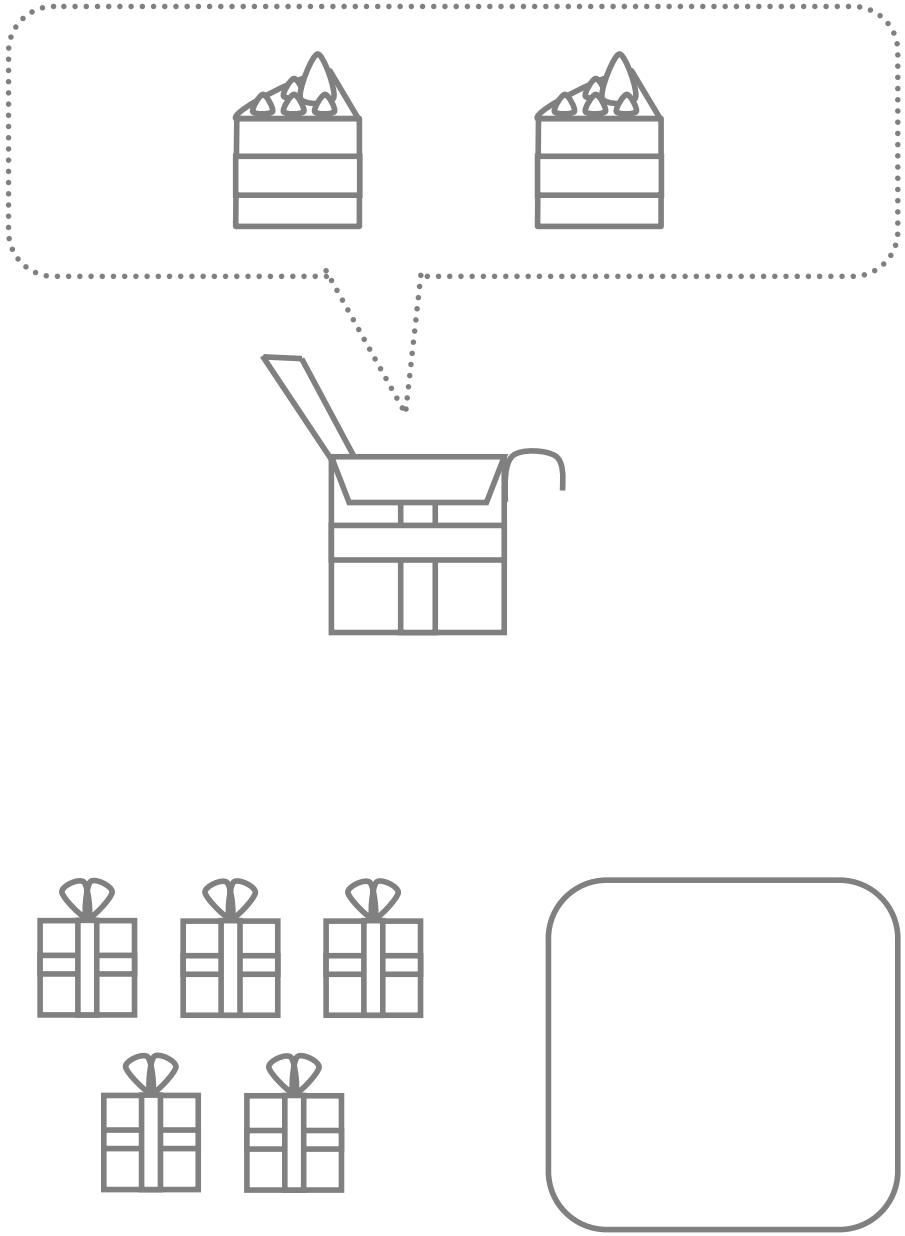

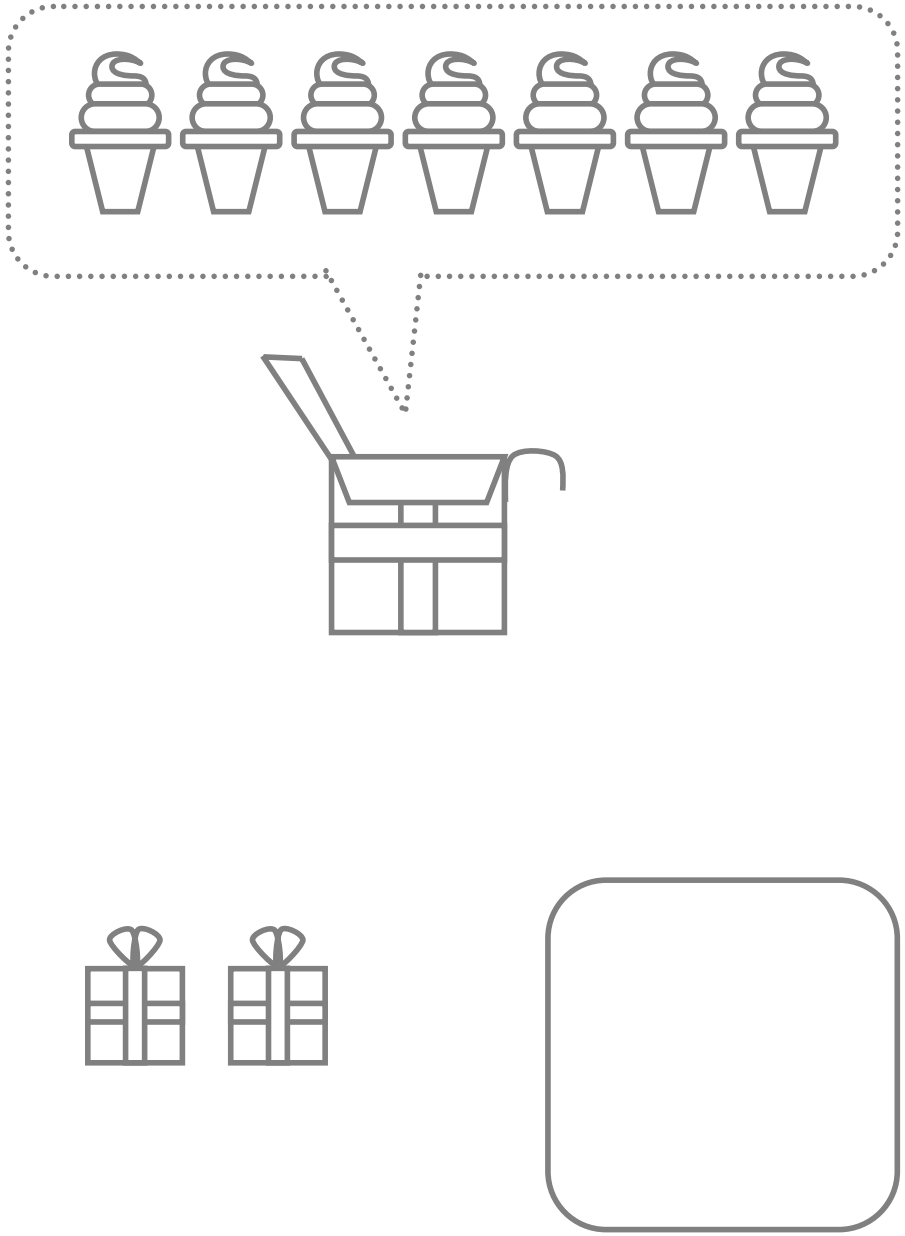

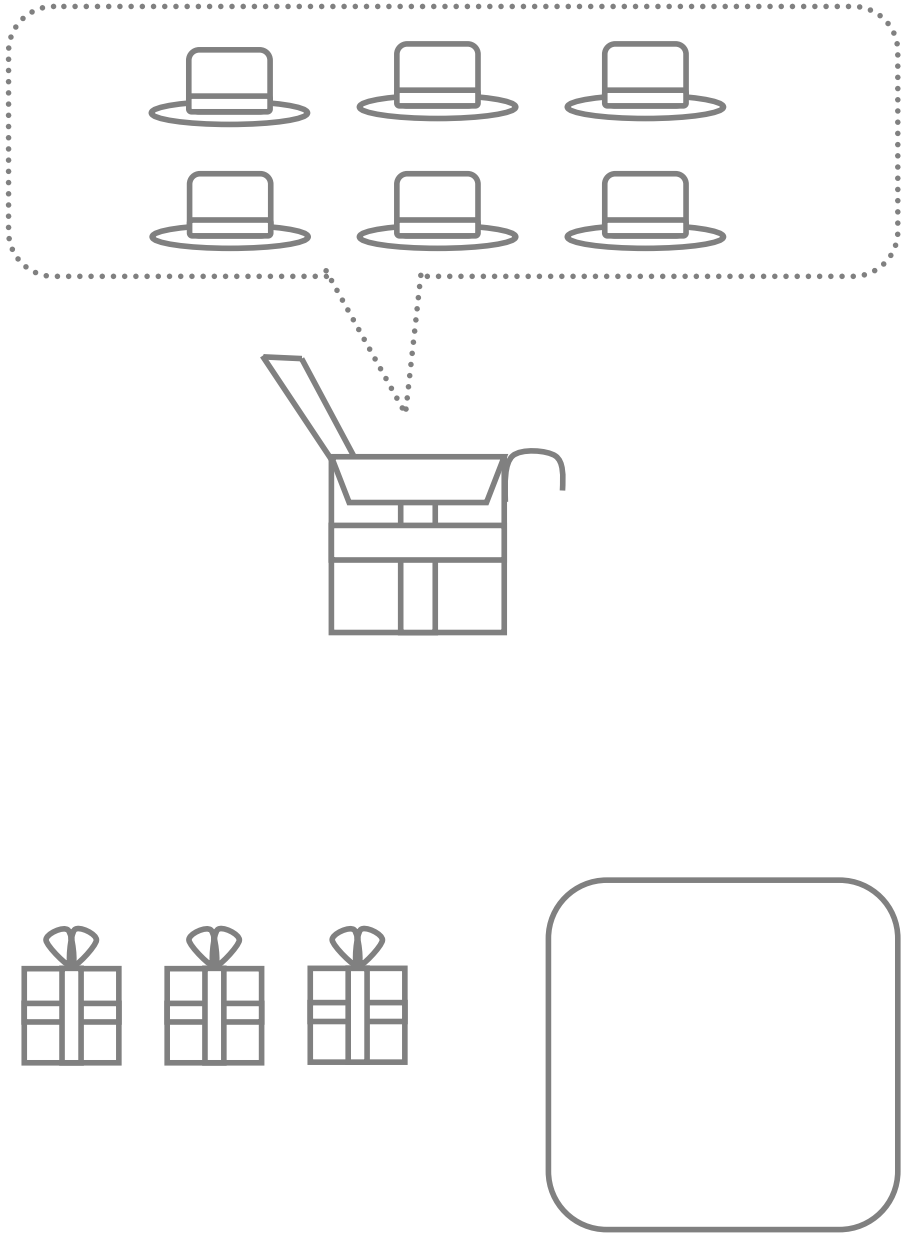

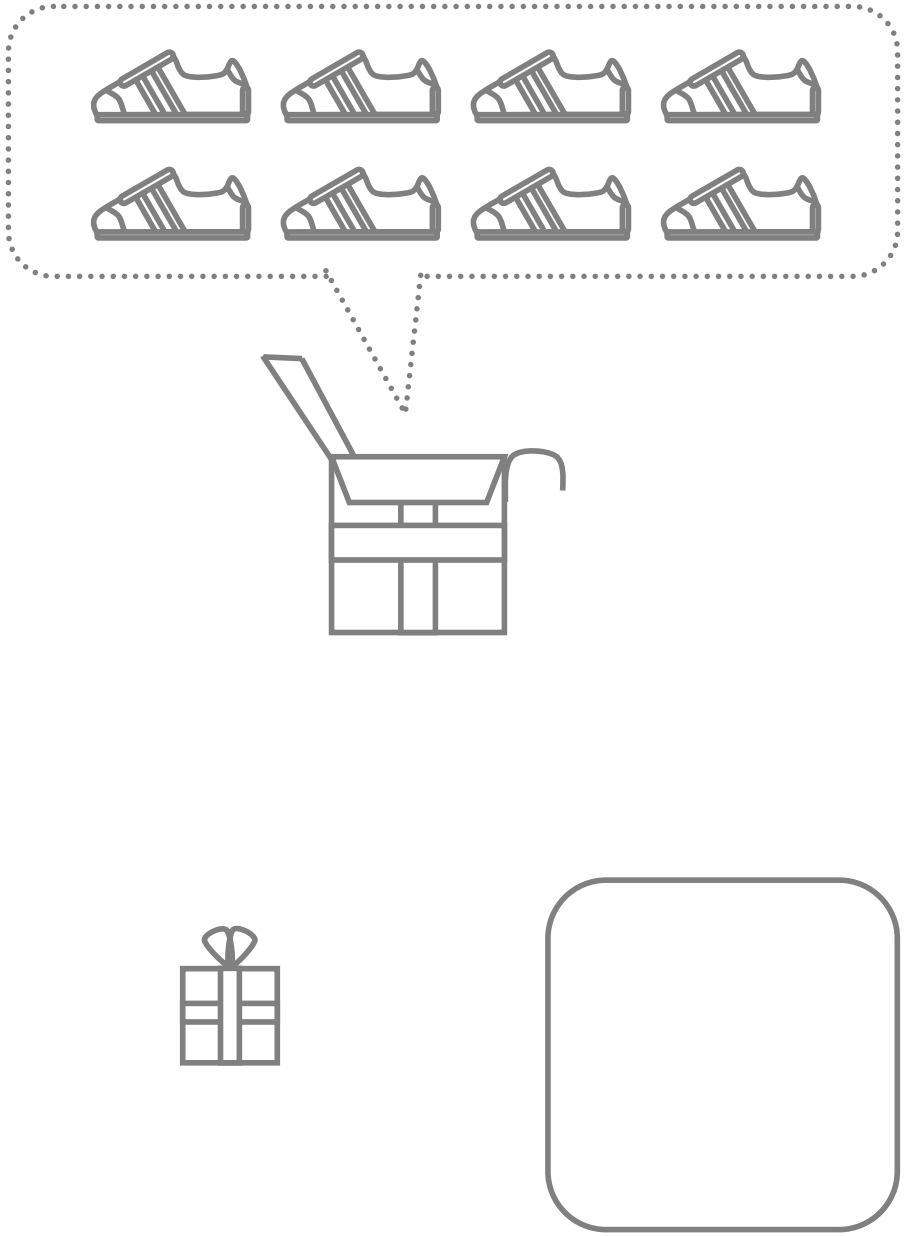

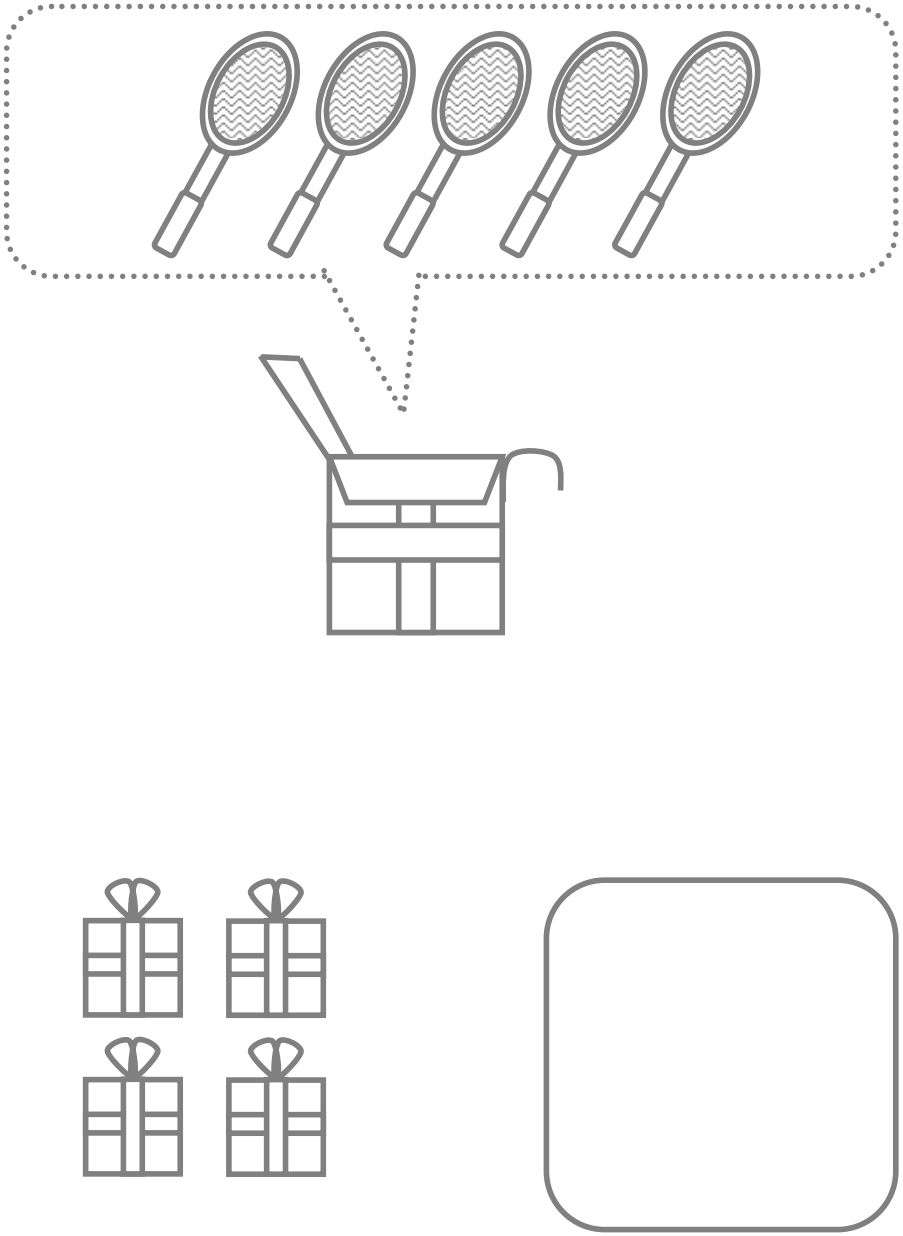

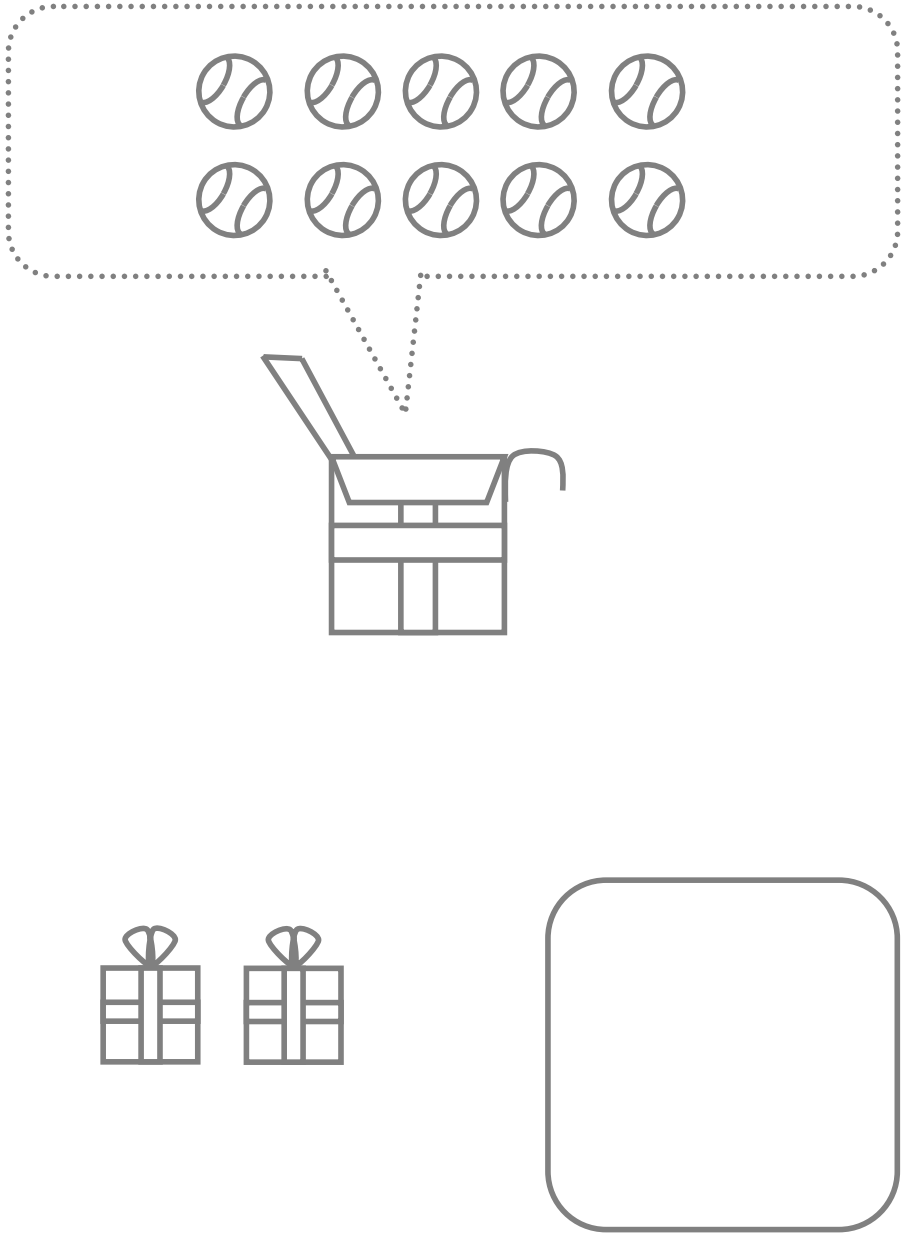

[ふえたりへったり1]

使い方イメージ

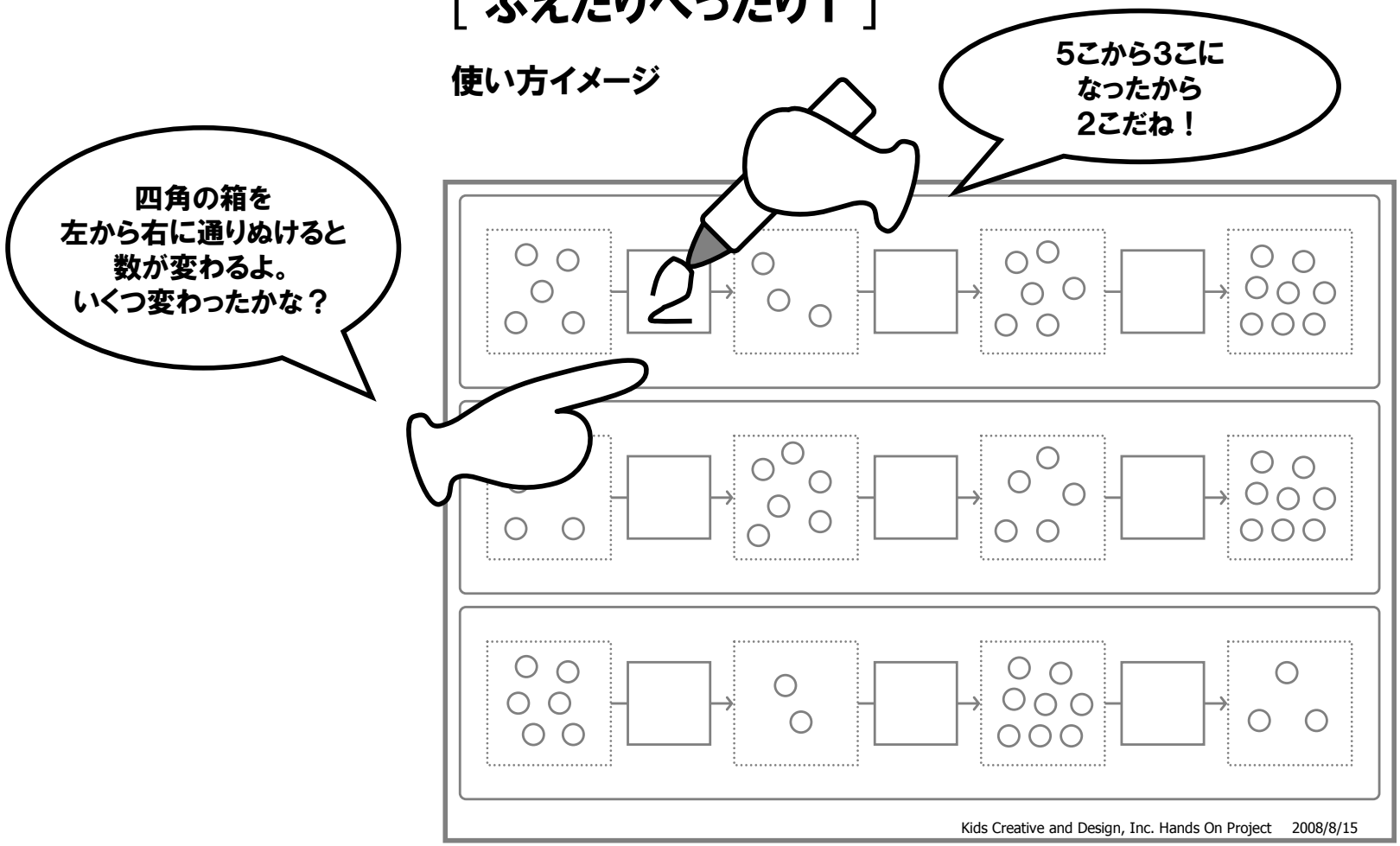

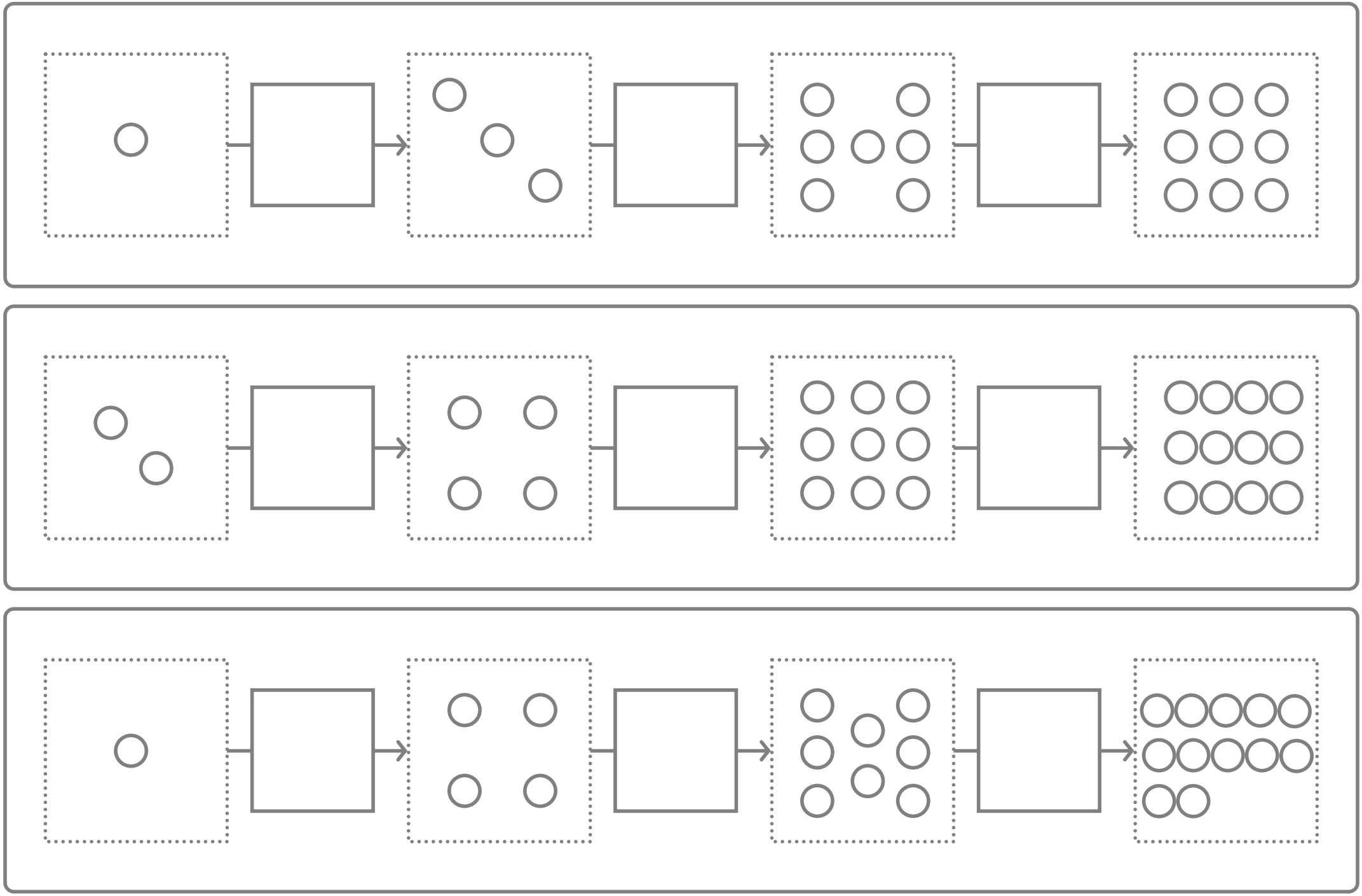

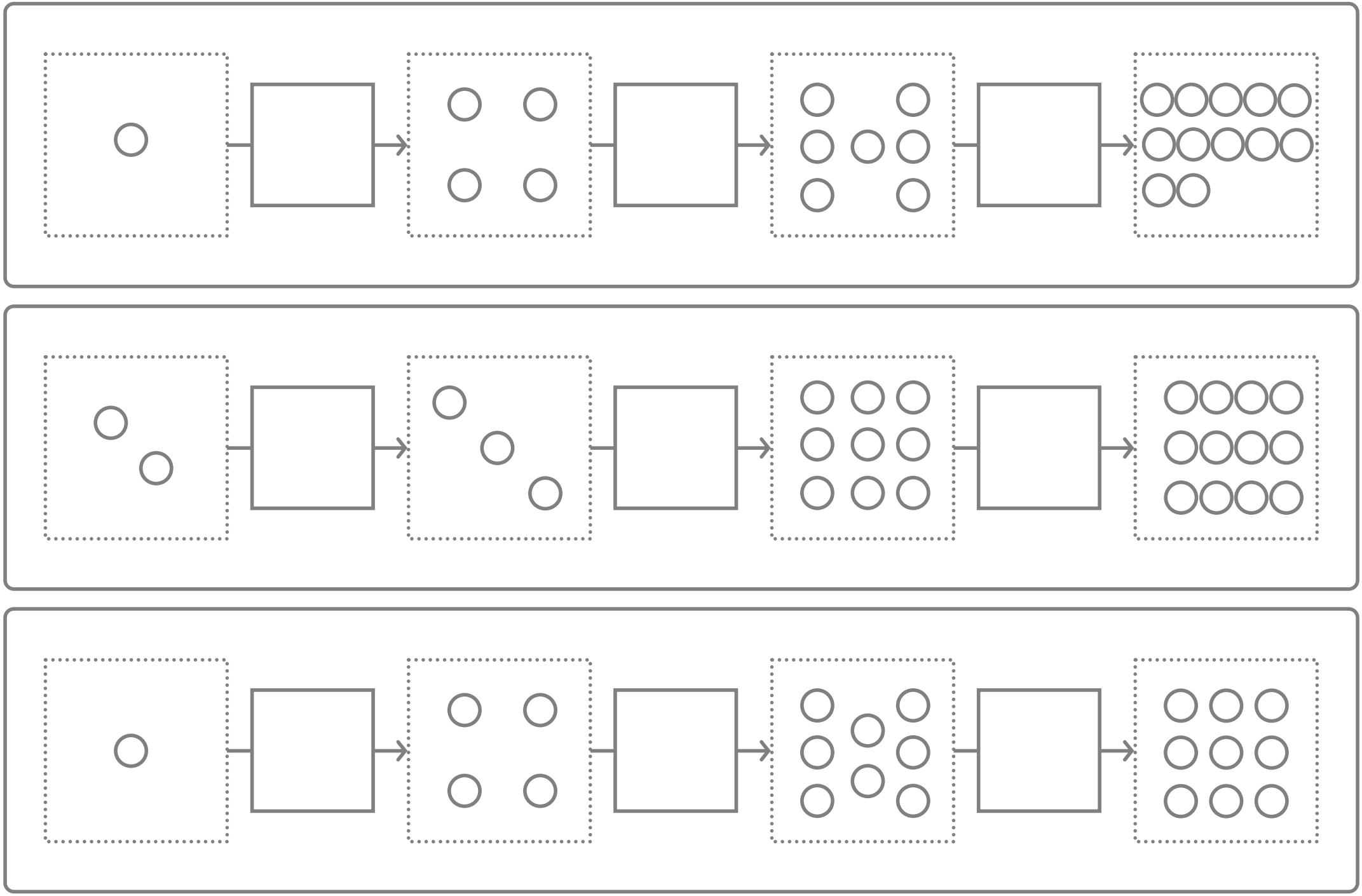

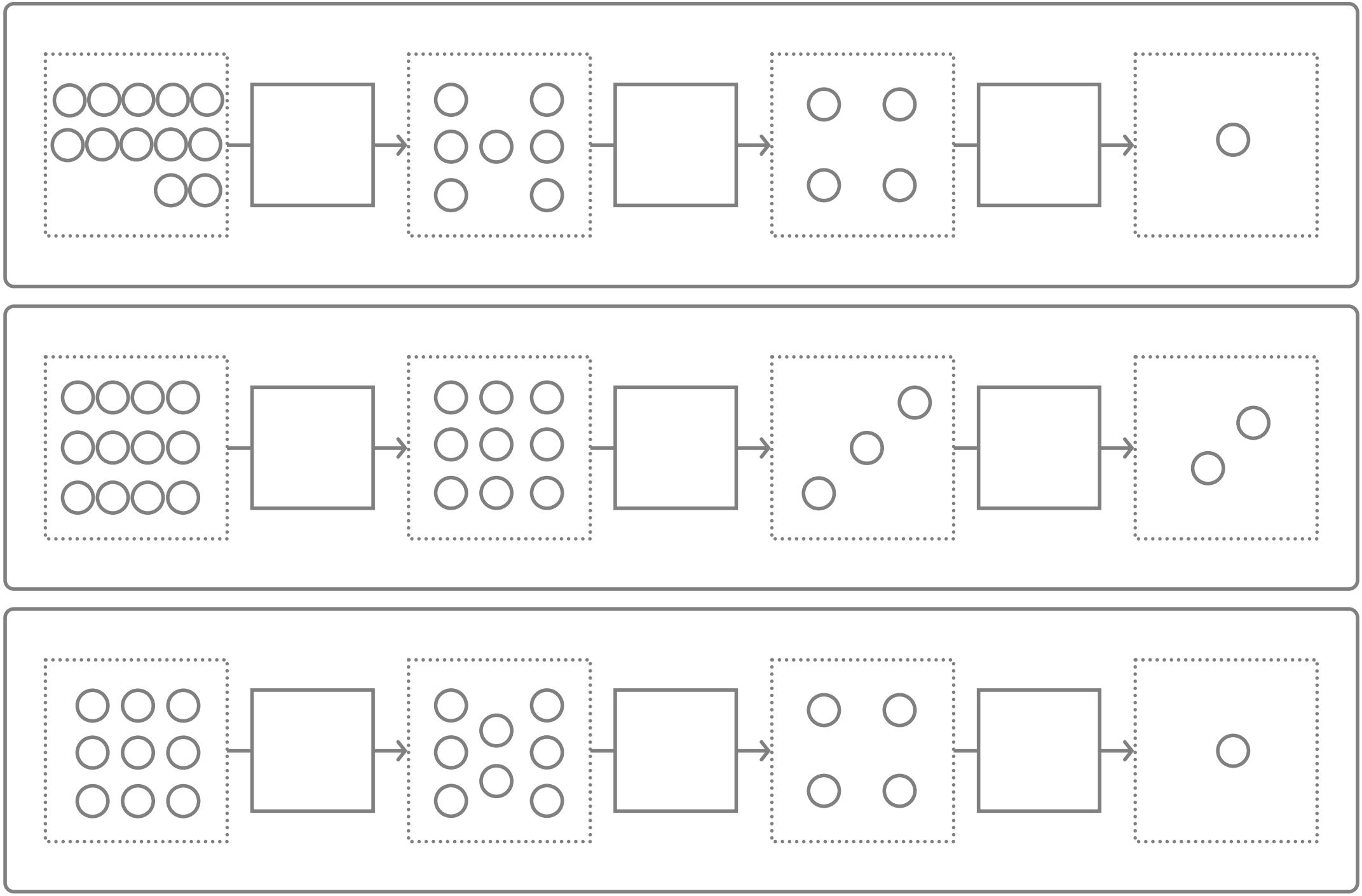

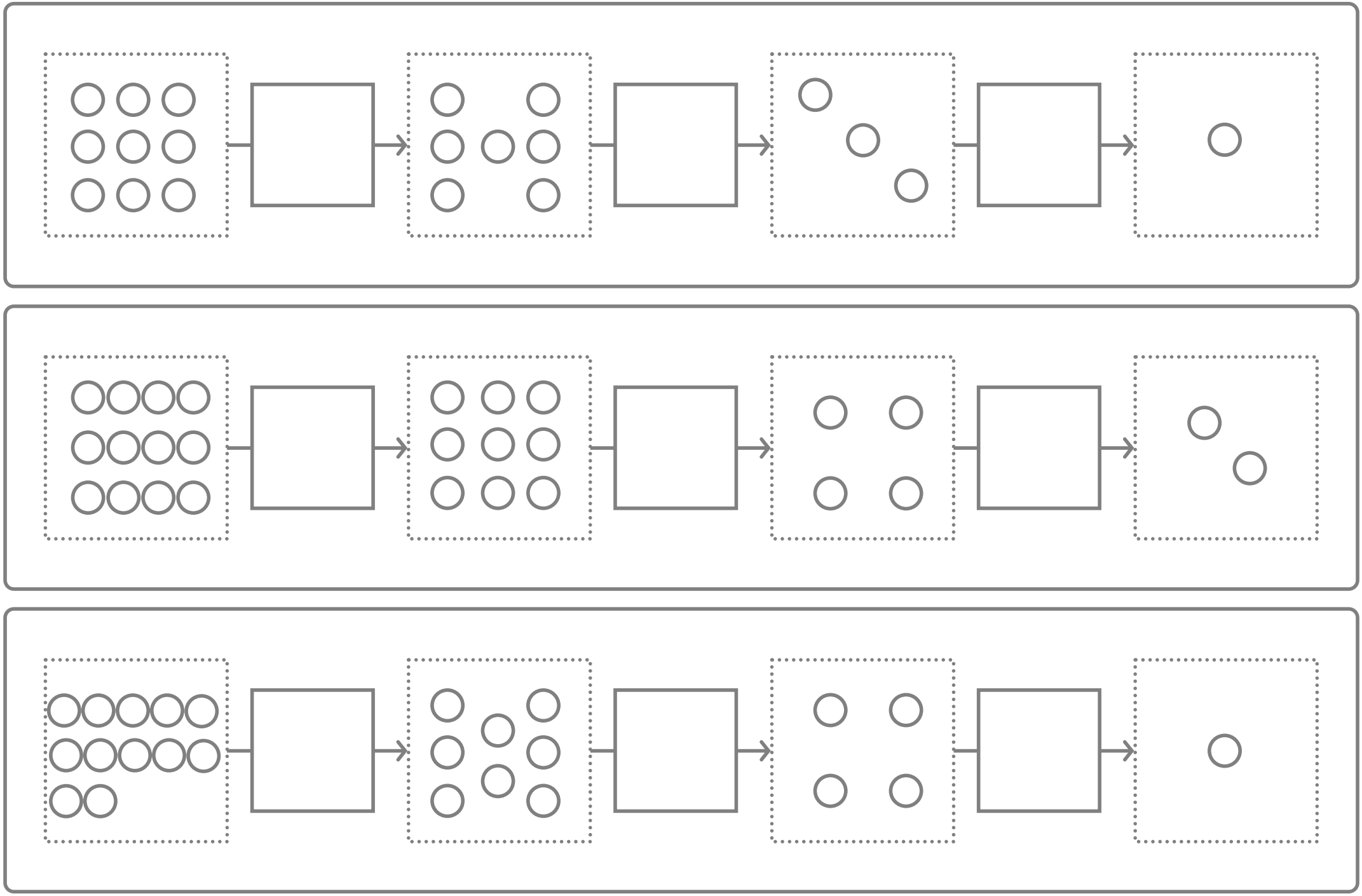

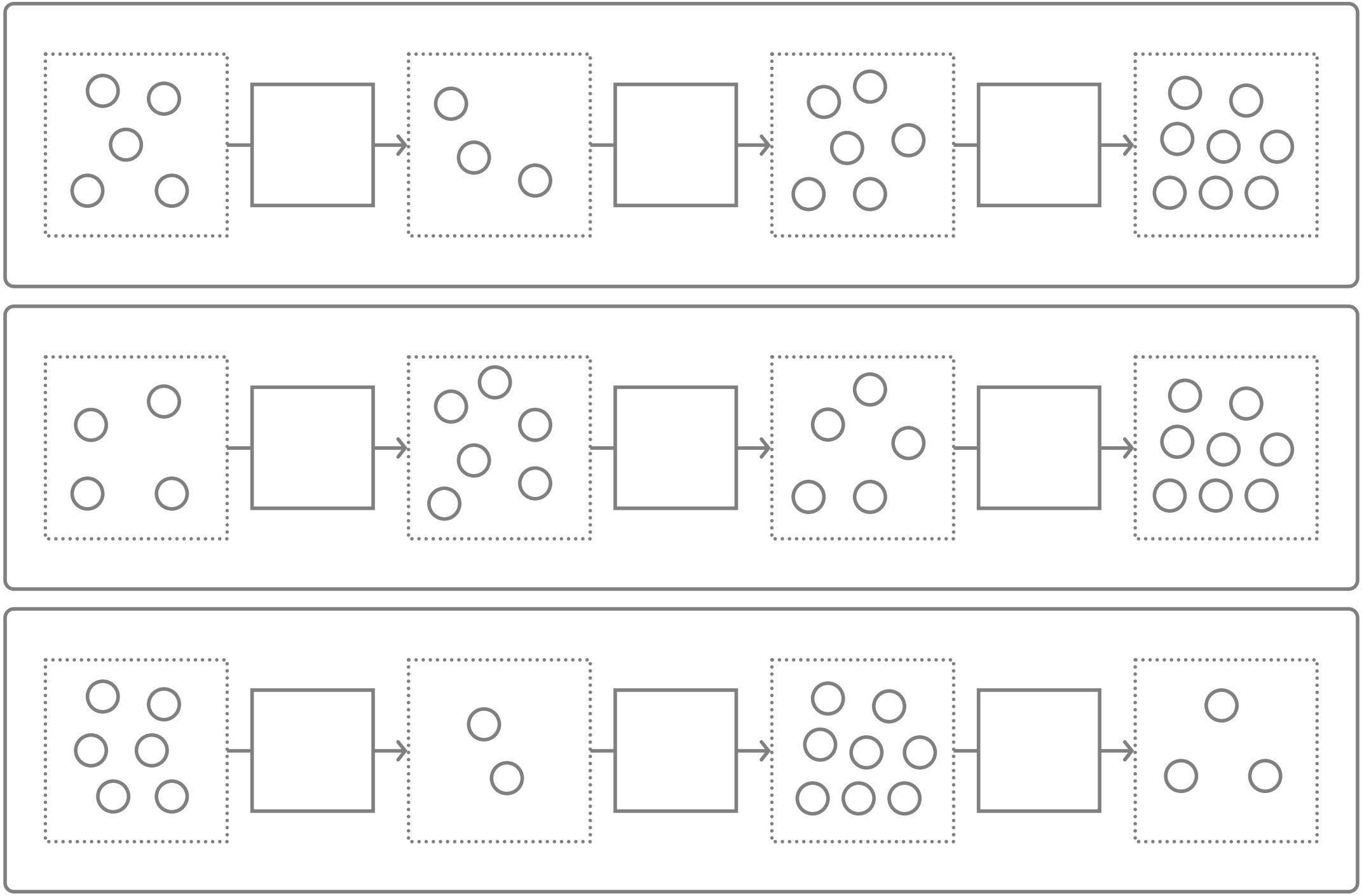

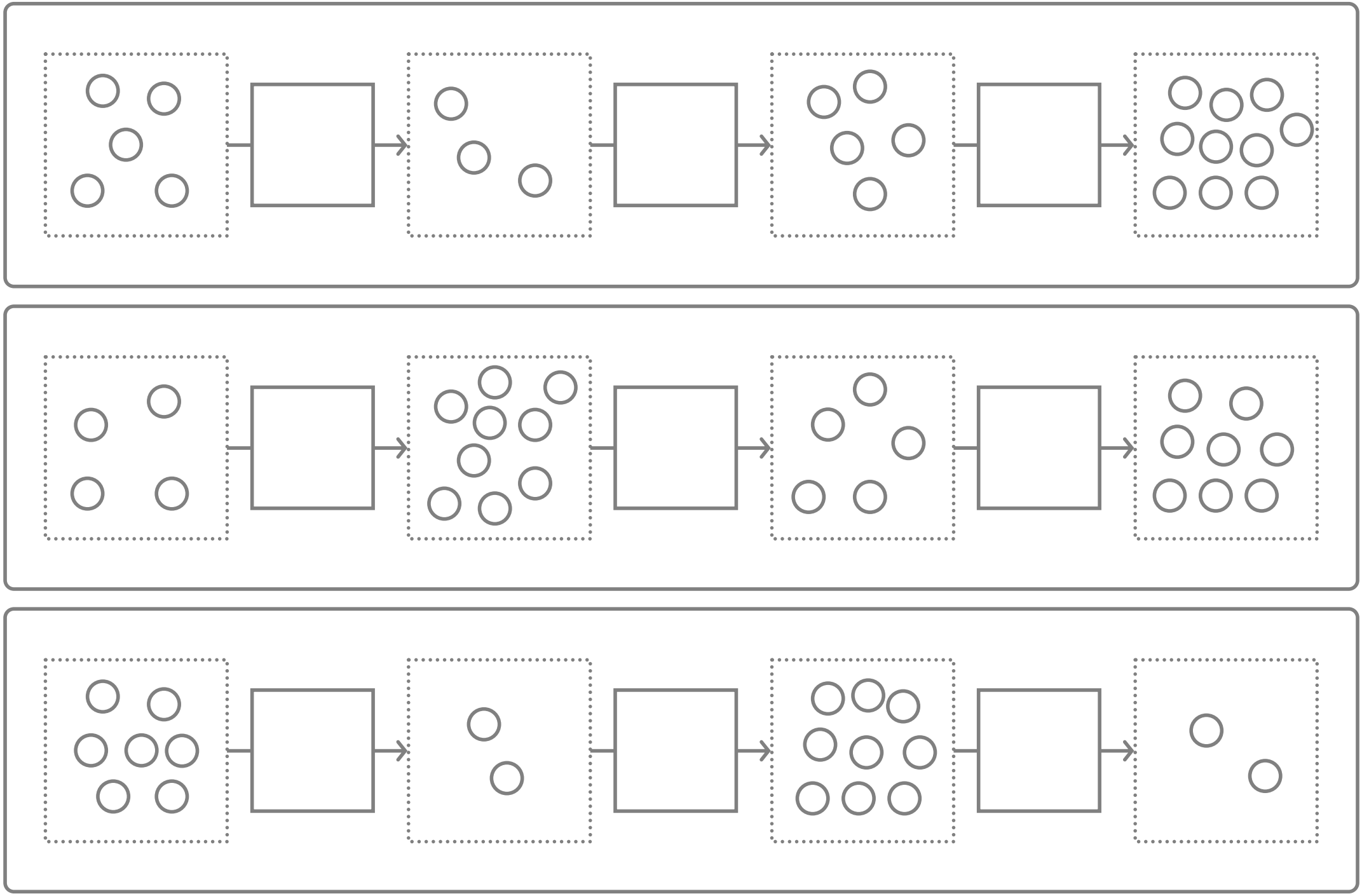

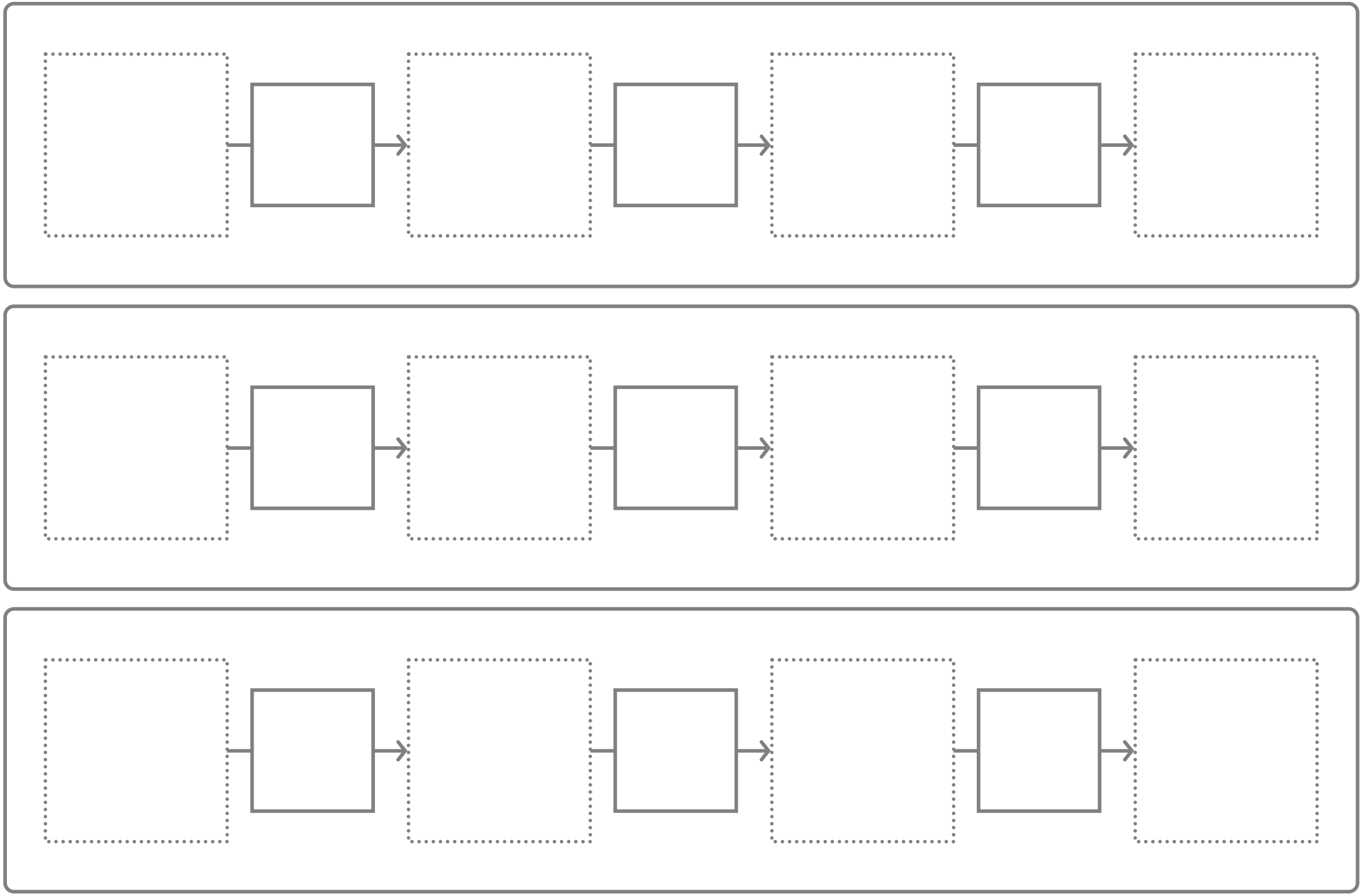